Støddfrøði

Skygni 0

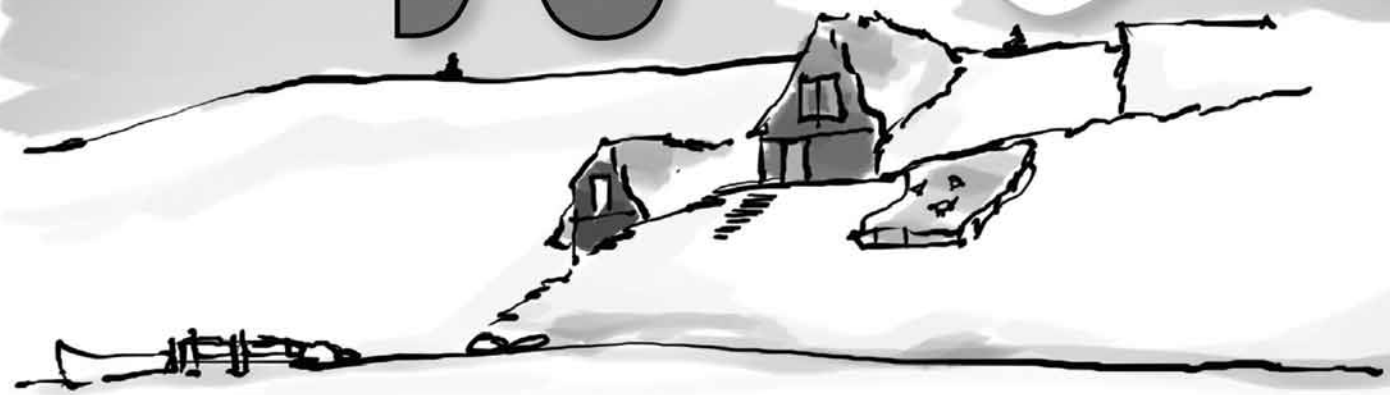

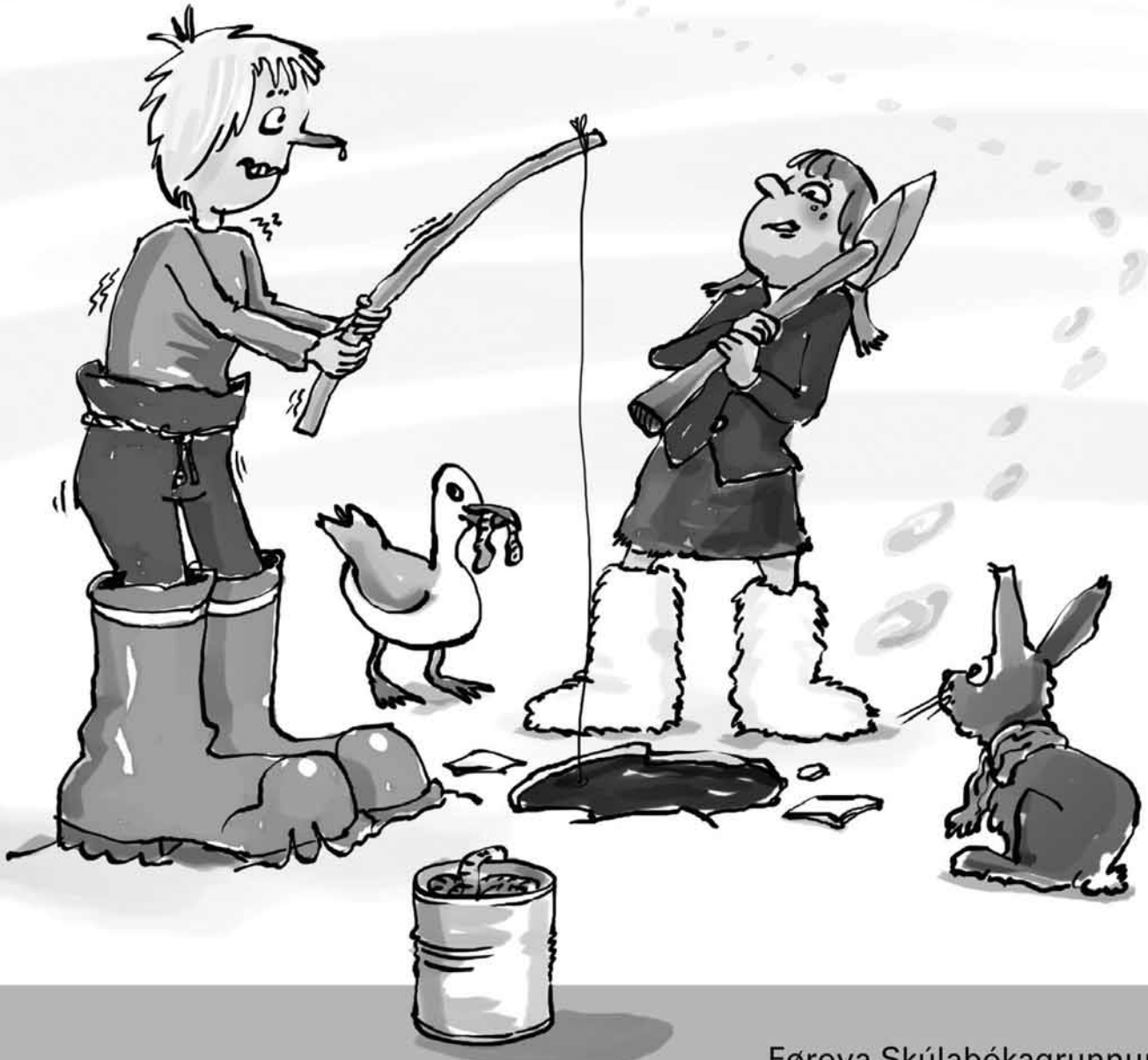

Føroya Skúlabókagrunnur

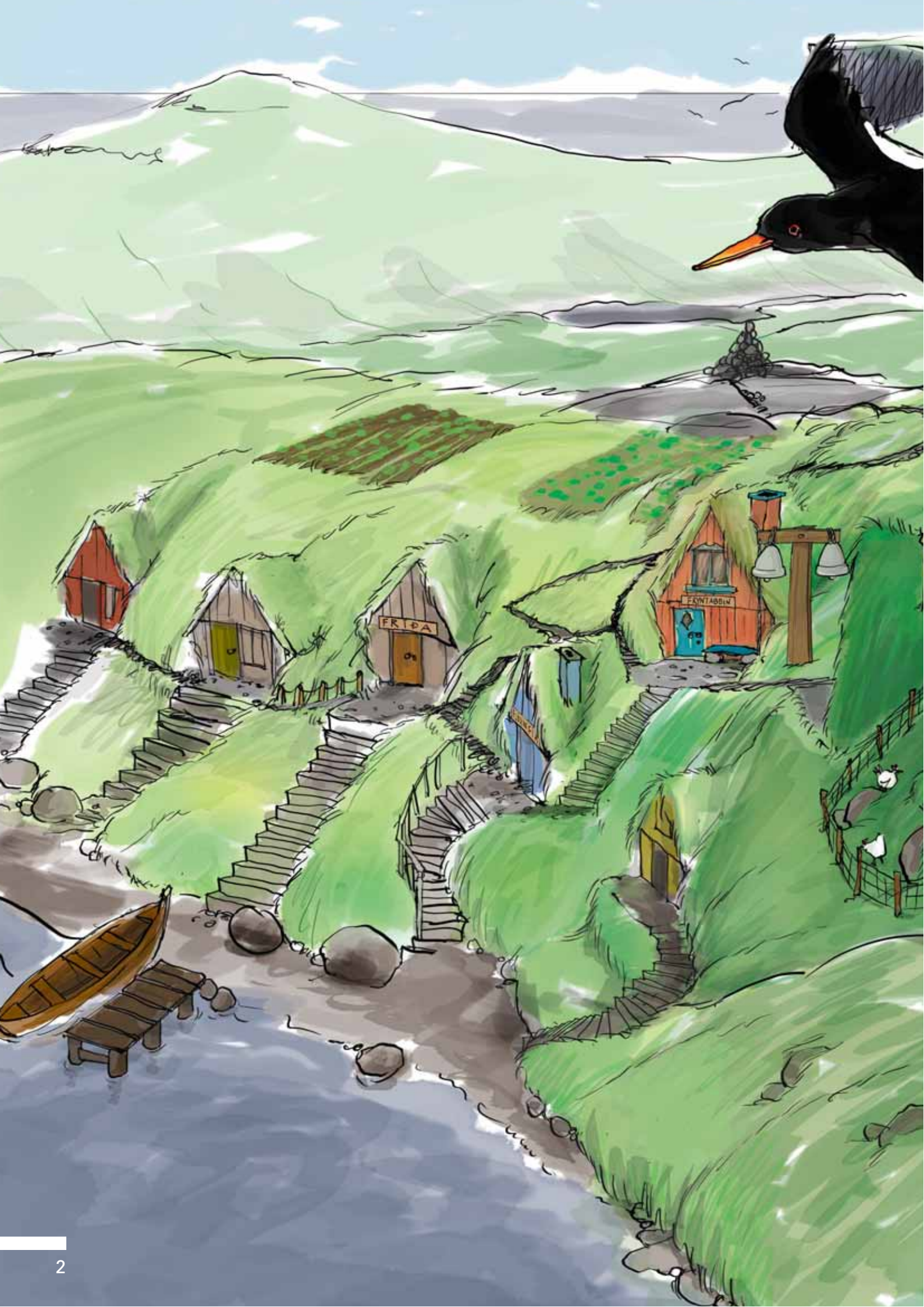
FRÍÐA
FRYNTABIN

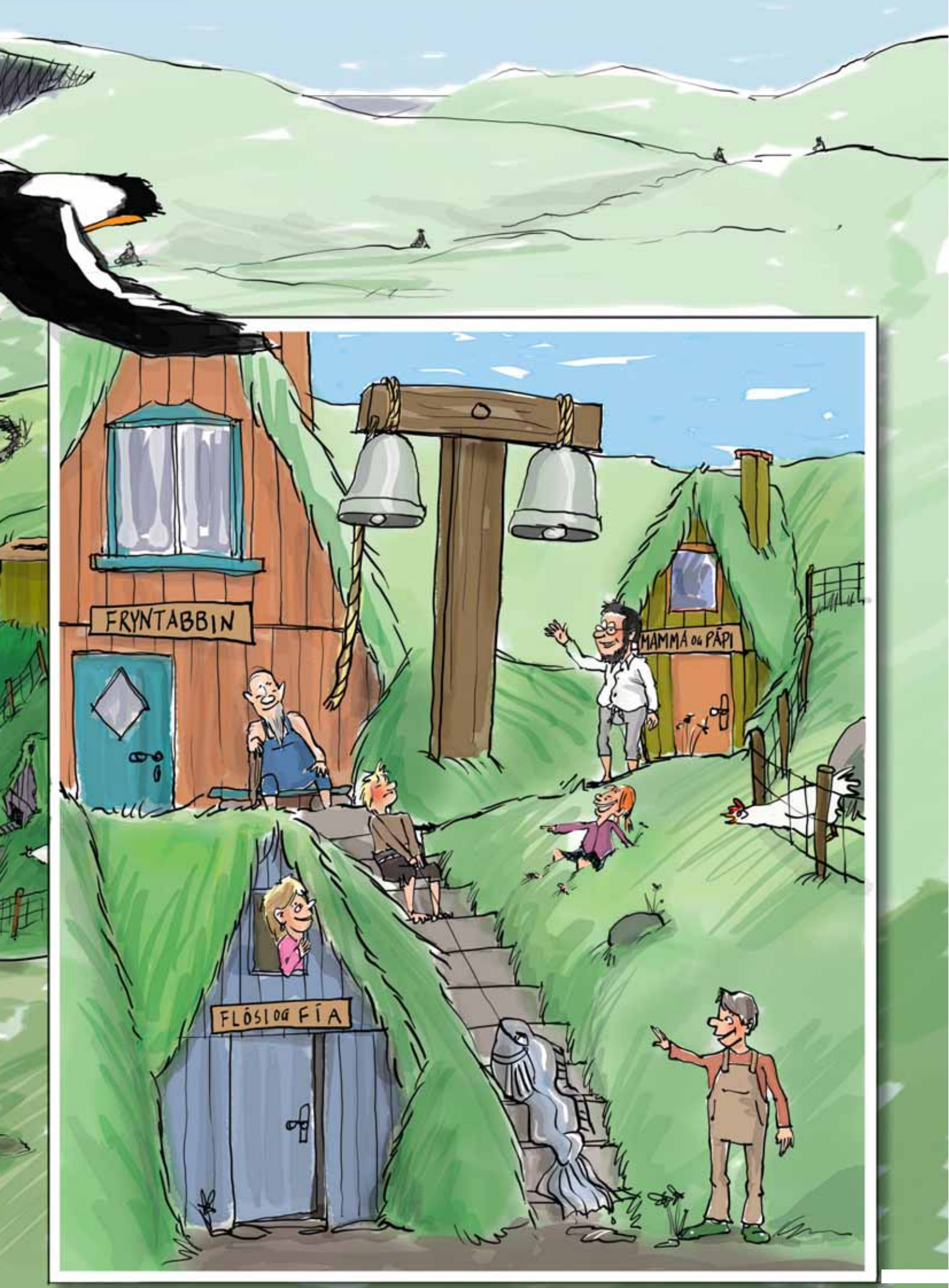
FRYNTABBIN
MAMMA OG PÁPI
FLÓSI OG FÍA

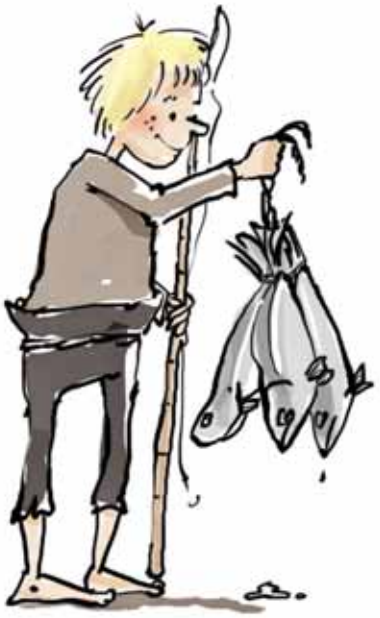

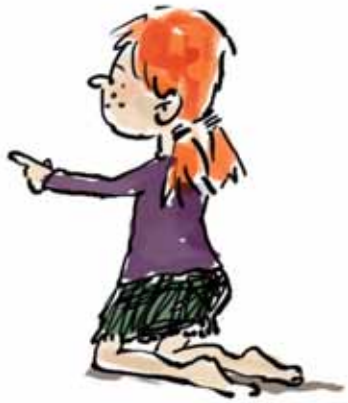

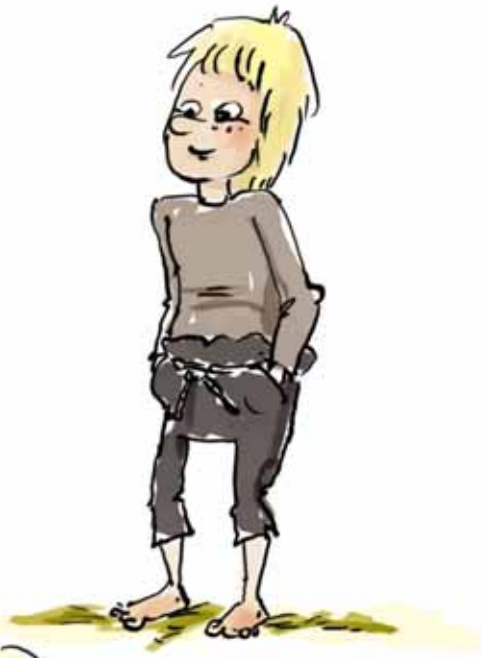

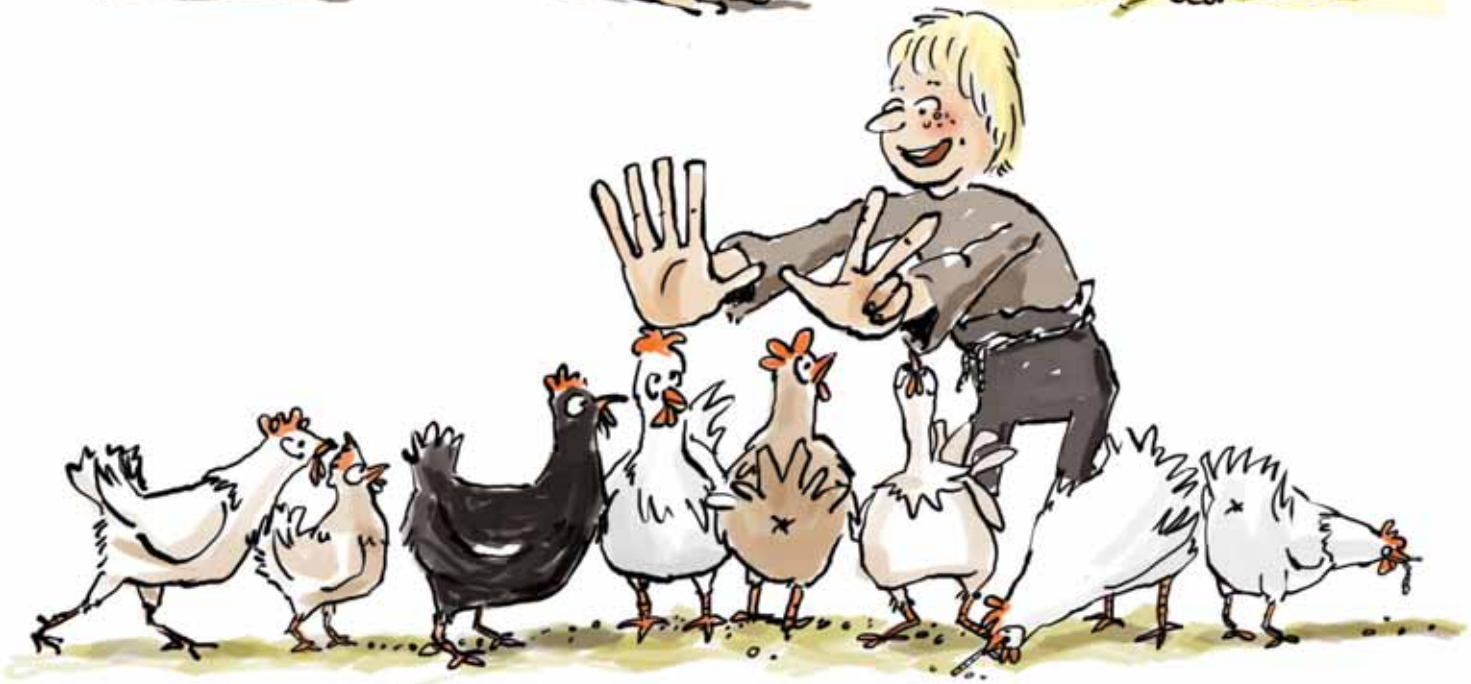

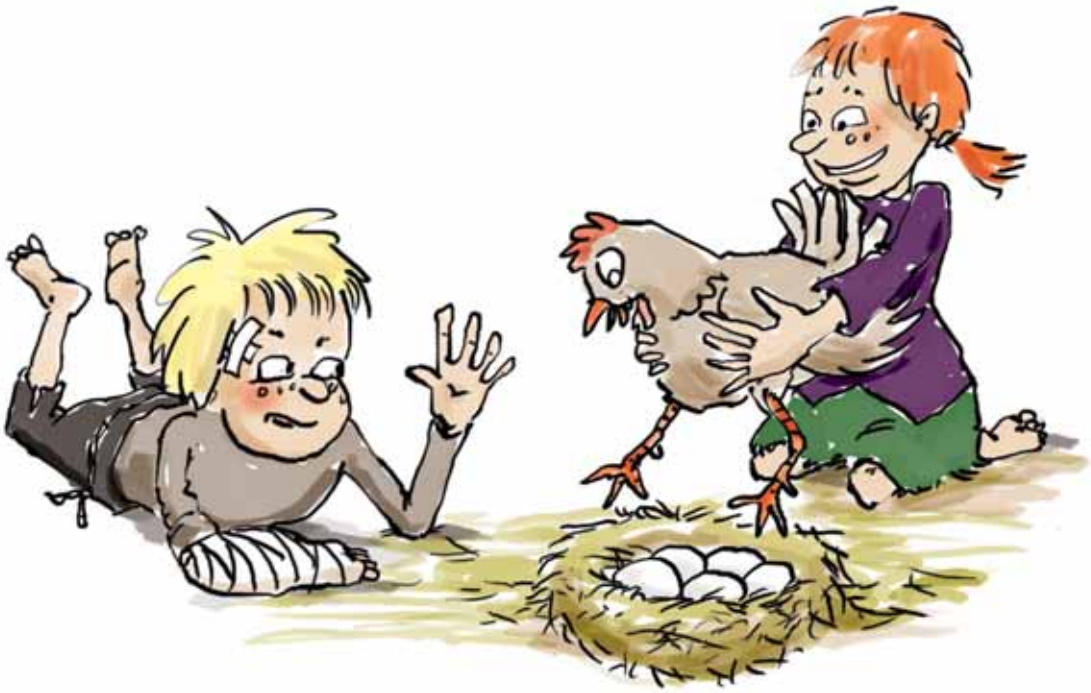

1

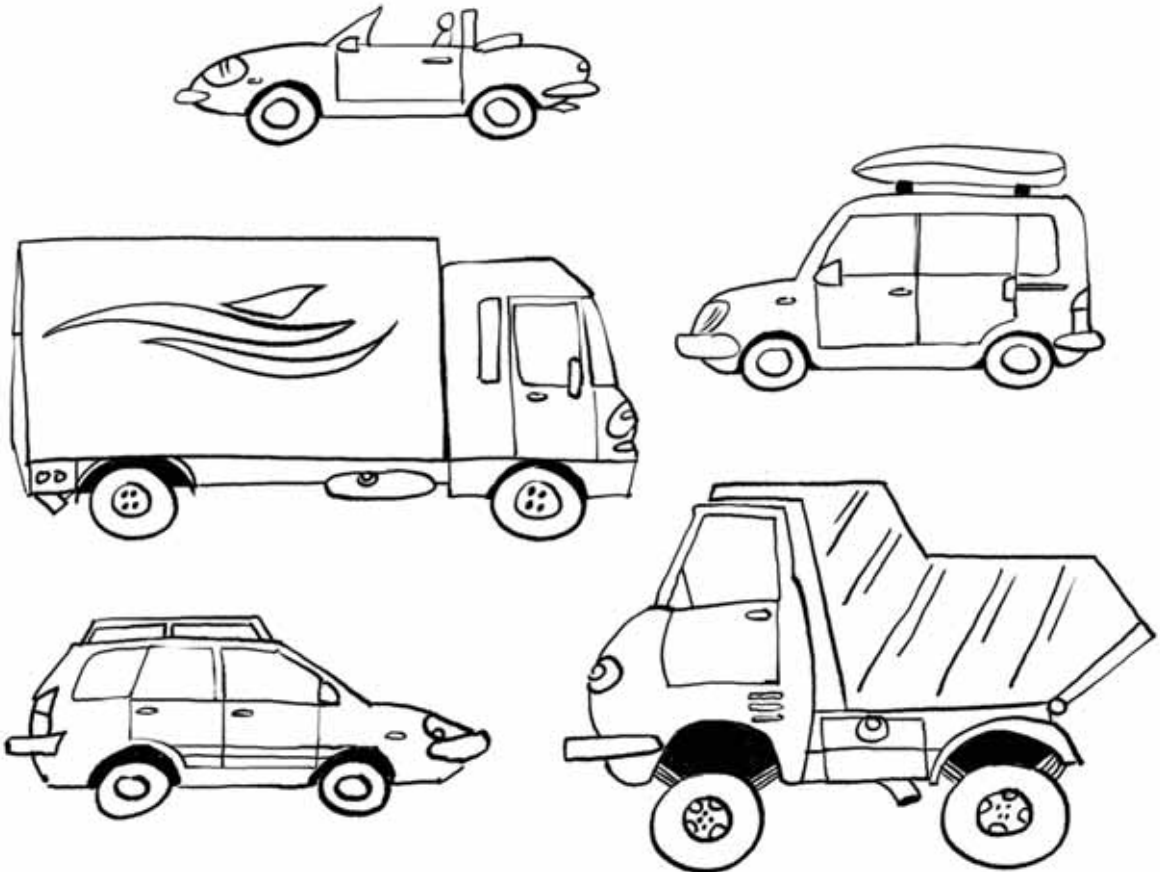

Lita sama slag akfør við sama liti. Set ein kross fyri hvønn lastbil.

2

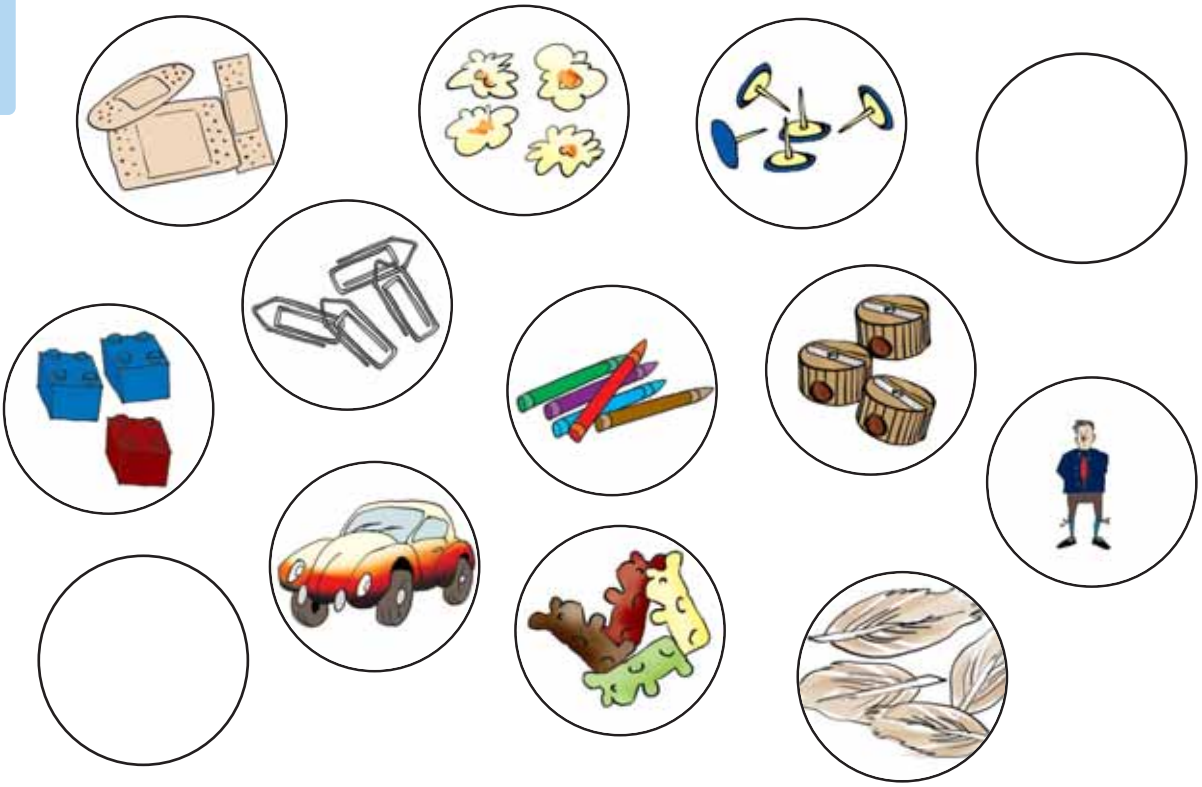

Tekna striku ímillum sirklar við sama tali av lutum.

1

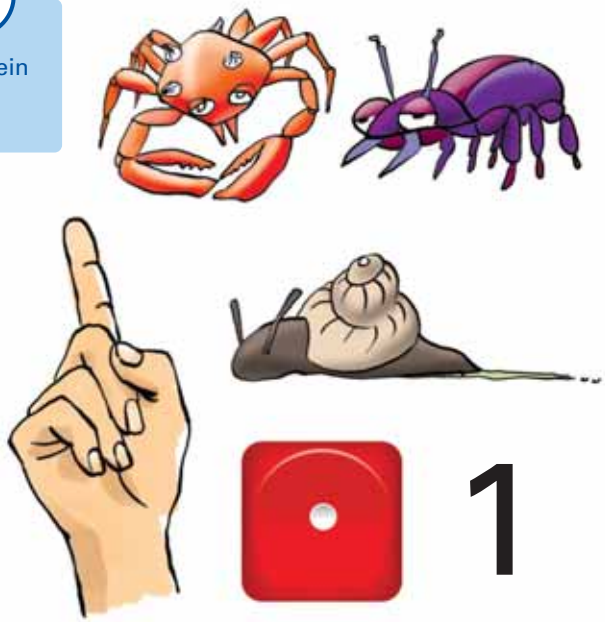

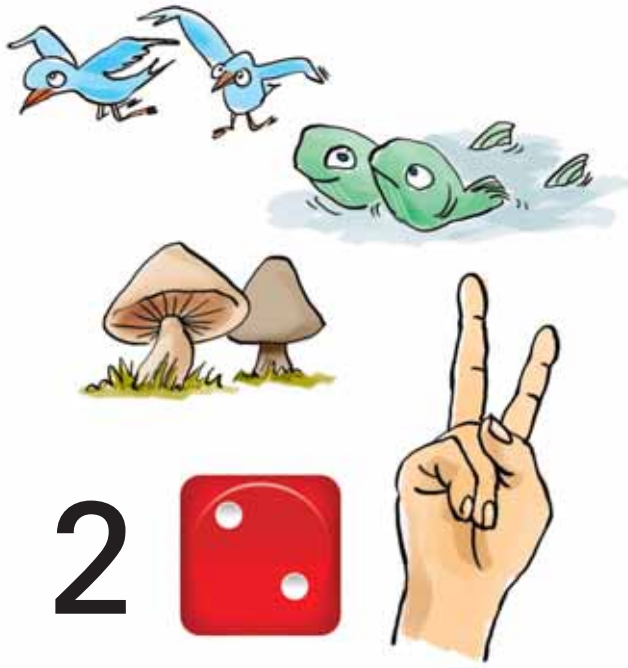

Prát um ein og tveir.

2

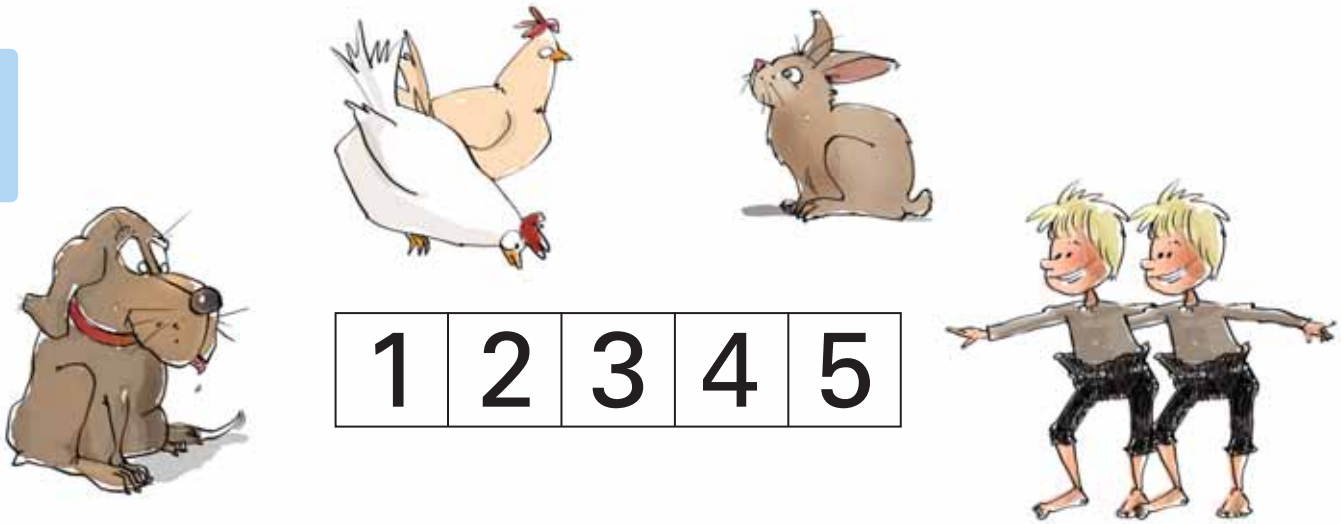

Tekna striku til tey røttu tølini.

3

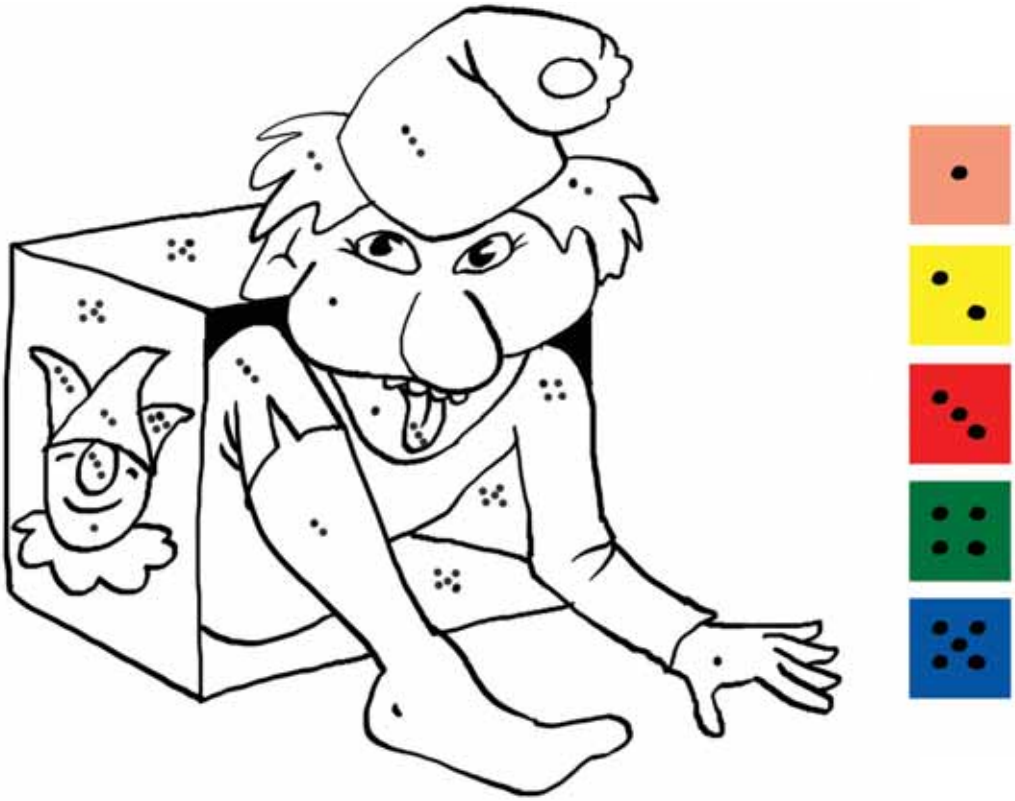

Lita við teimum røttu litunum.

1

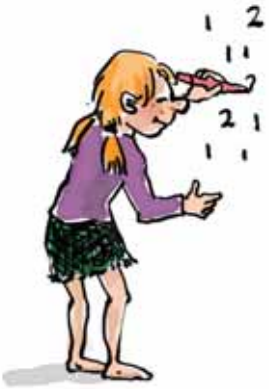

Skriva tøl.

2 2

2

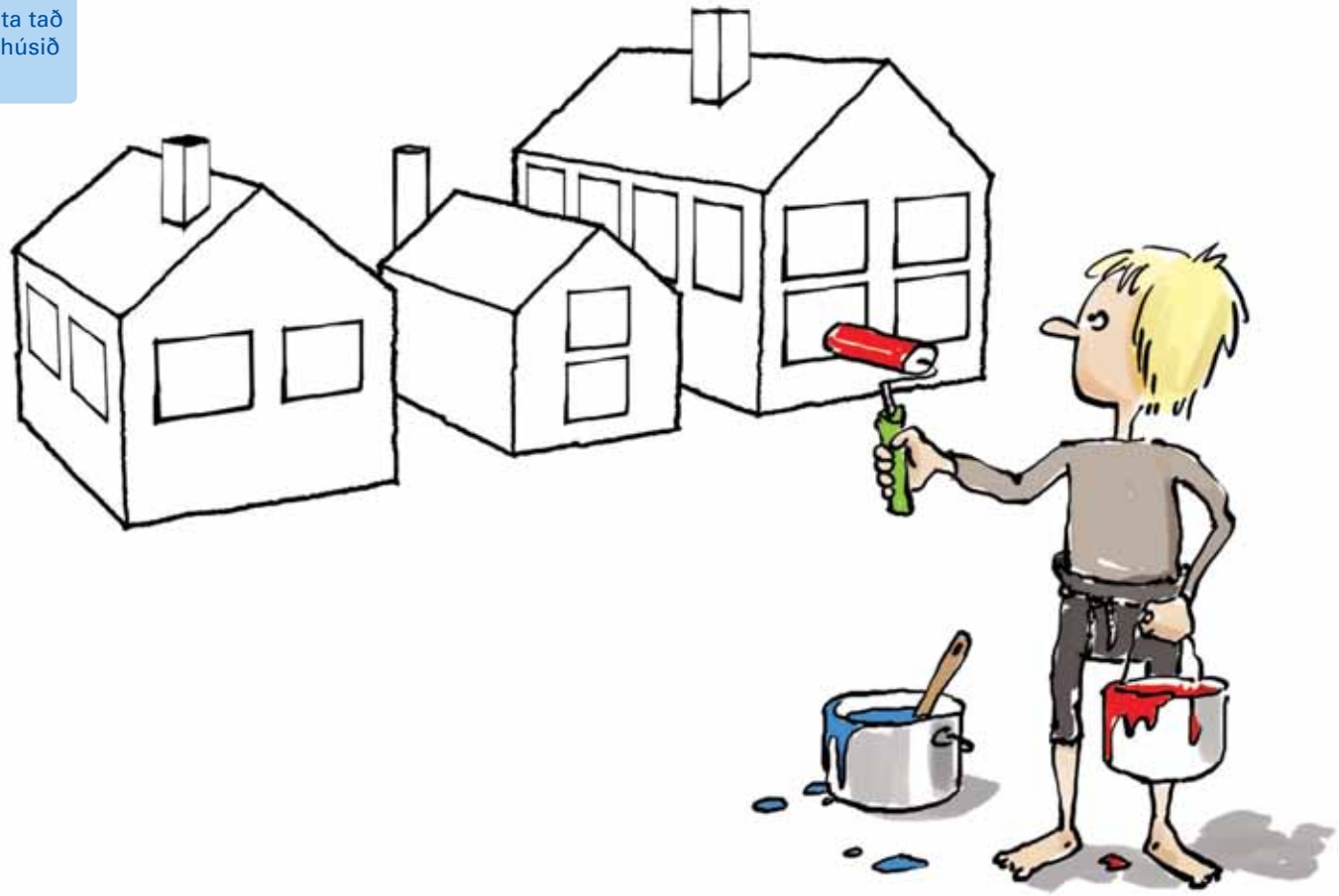

Lita tað størsta húsið reytt. Lita tað minsta húsið blátt.

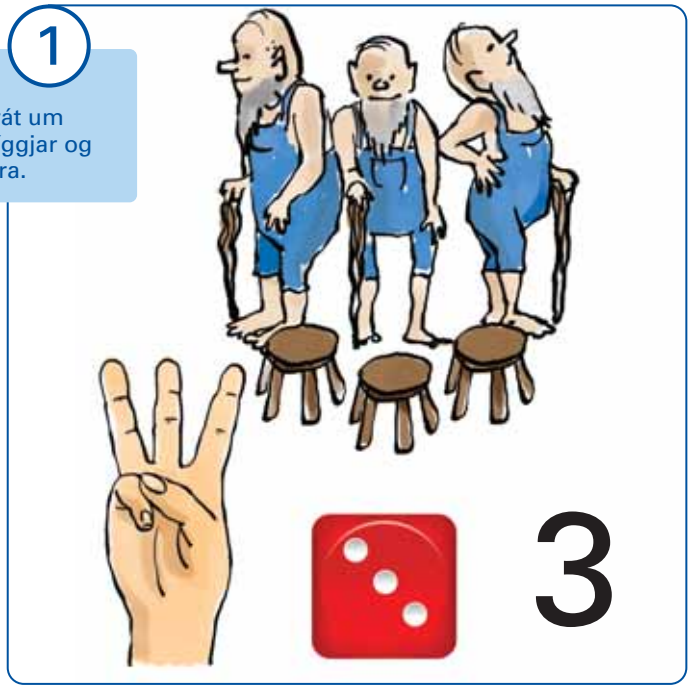

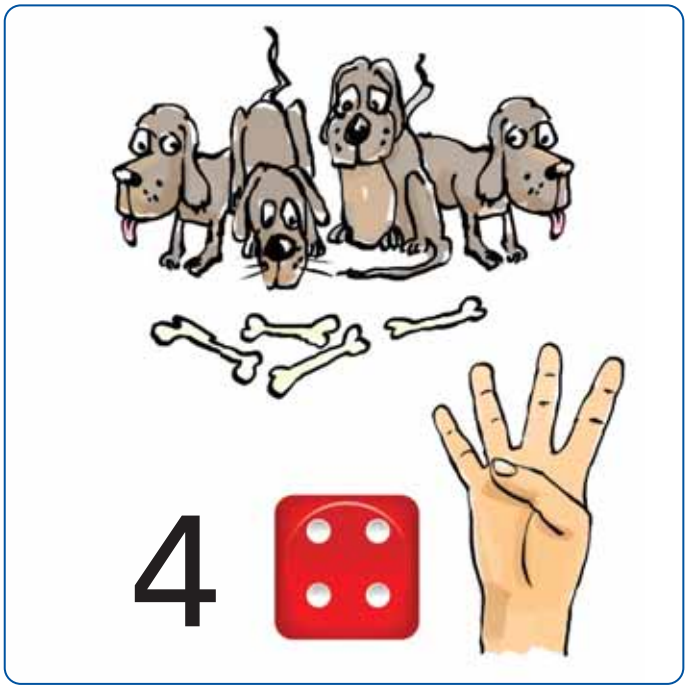

1

Prát um tríggjar og fýra.

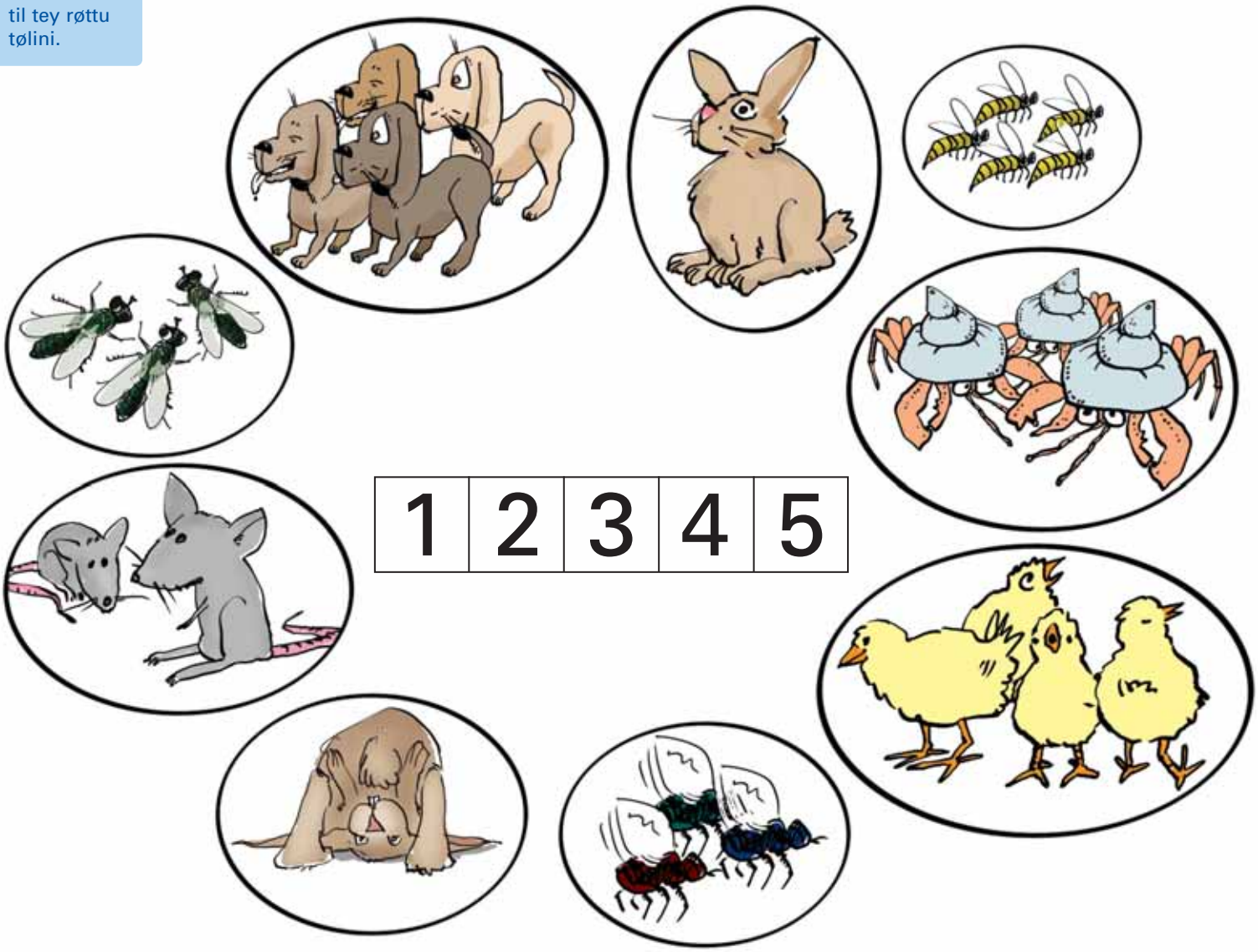

2

Tekna strikur til tey røttu tølini.

1

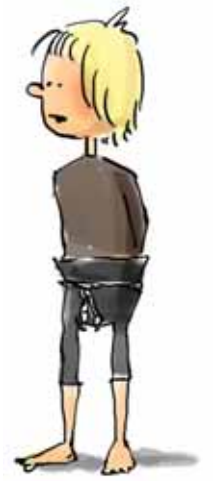

Skriva tøl.

3 3

4 4

2

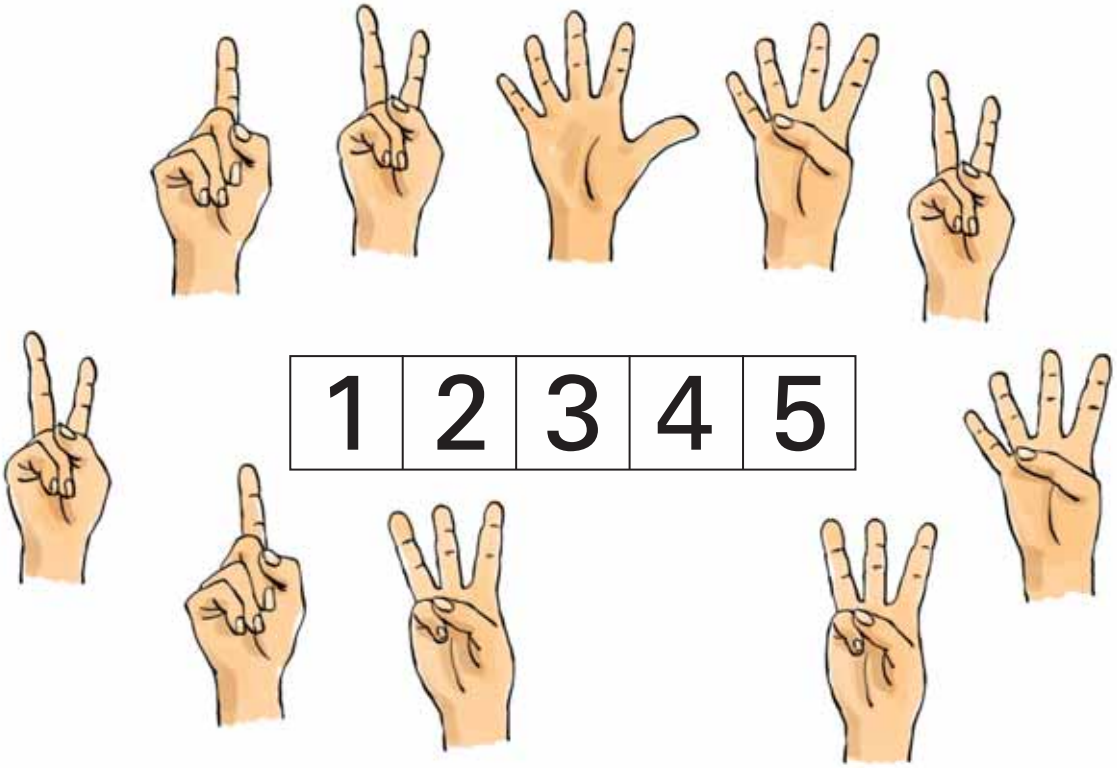

Tekna strikur til tey røttu tølini.

3

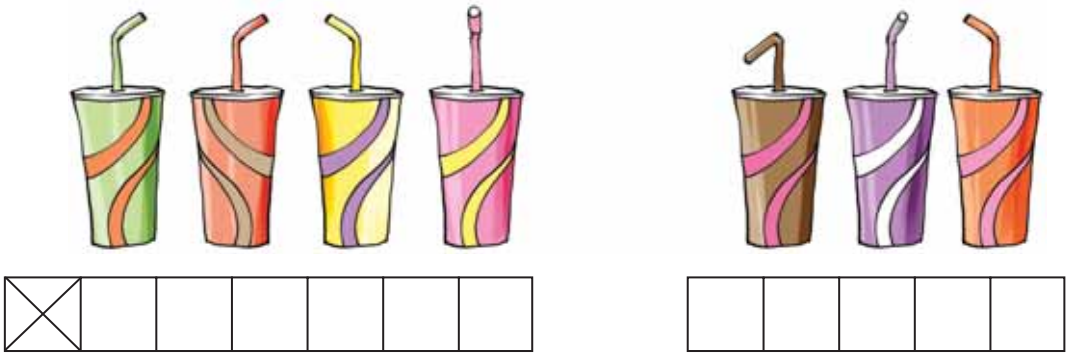

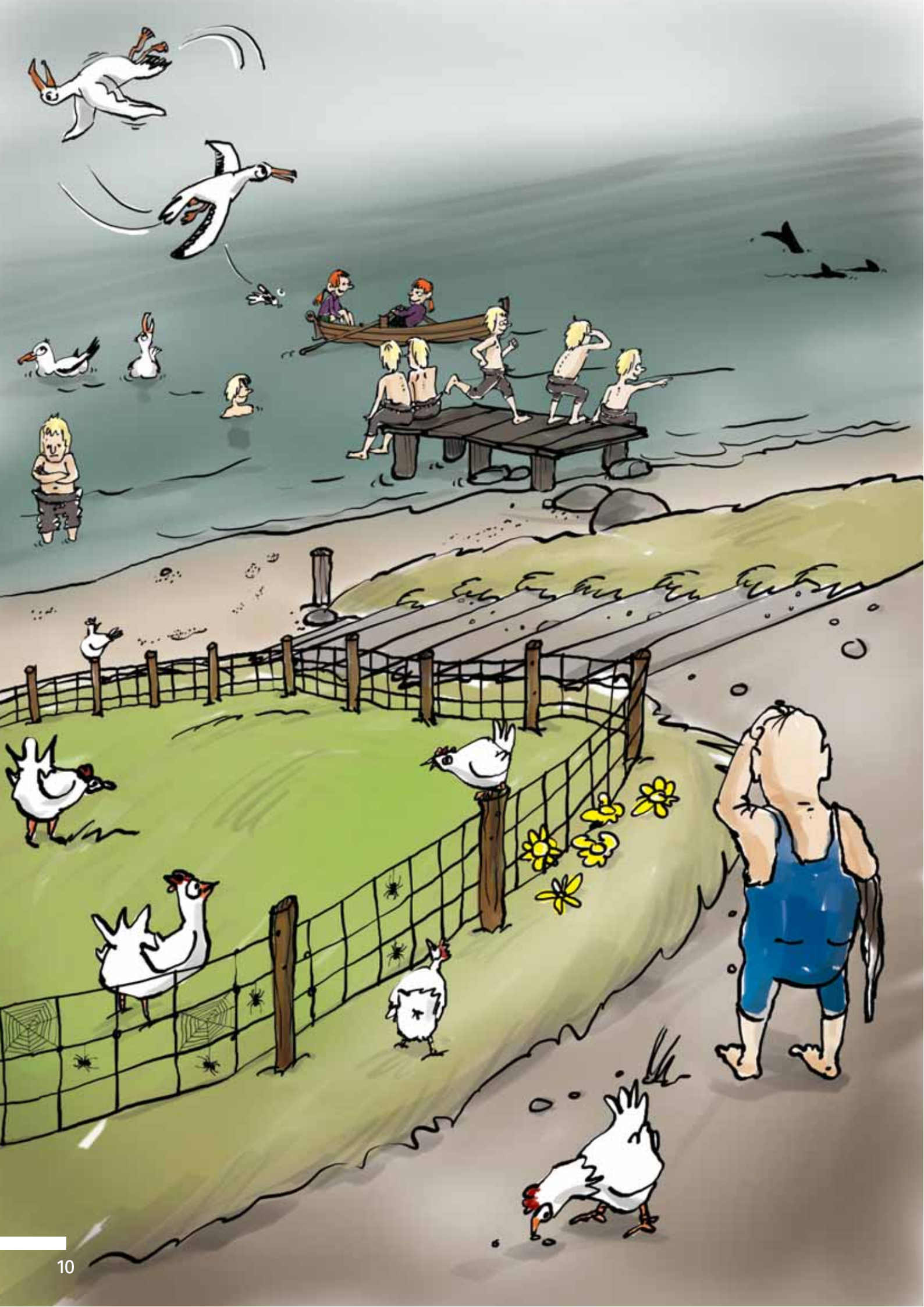

Tekna eina striku rundan um tey fæstu bikørini. Set líka nógvar krossar, sum tað eru bikør.

1

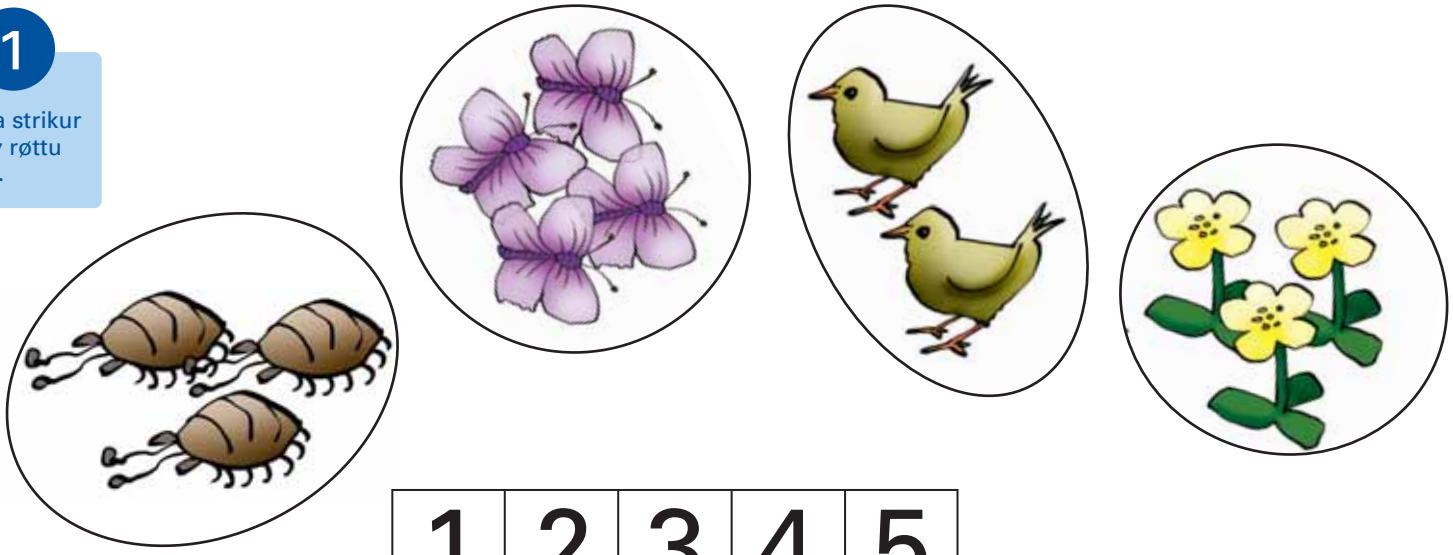

Tekna strikur til tey røttu tølini.

1	2	3	4	5

2

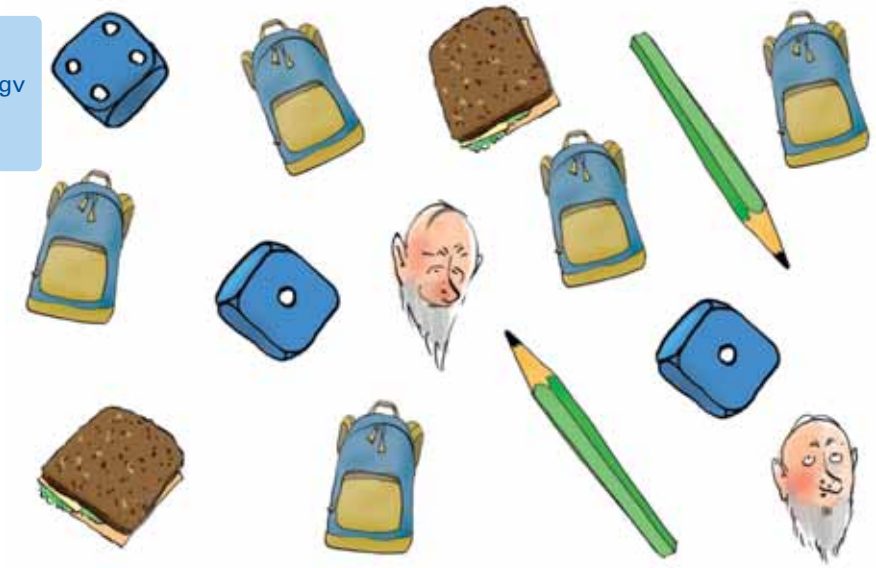

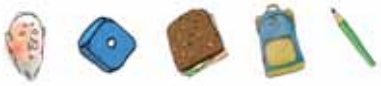

Hvussu nógv eru av hvørjum?

5				
4				
3				
2				
1				

3

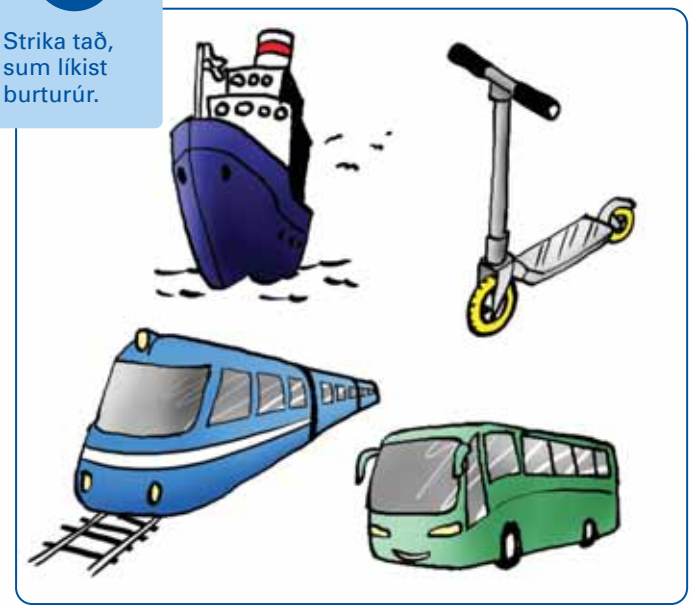

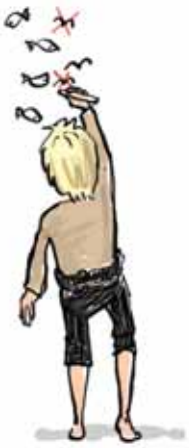

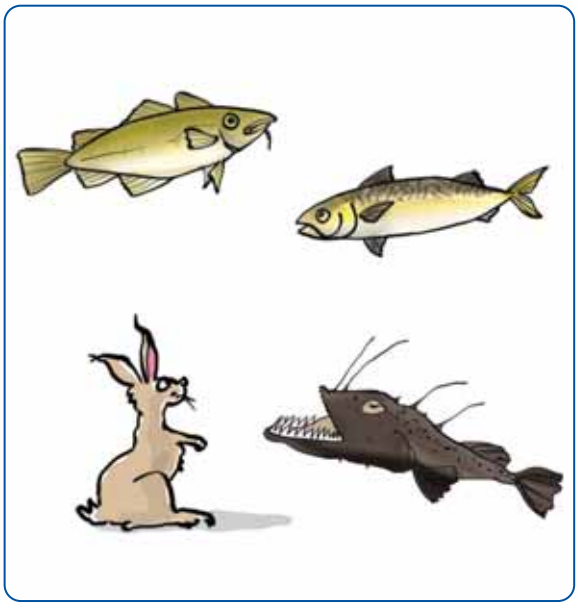

Strika tað, sum líkist burturúr.

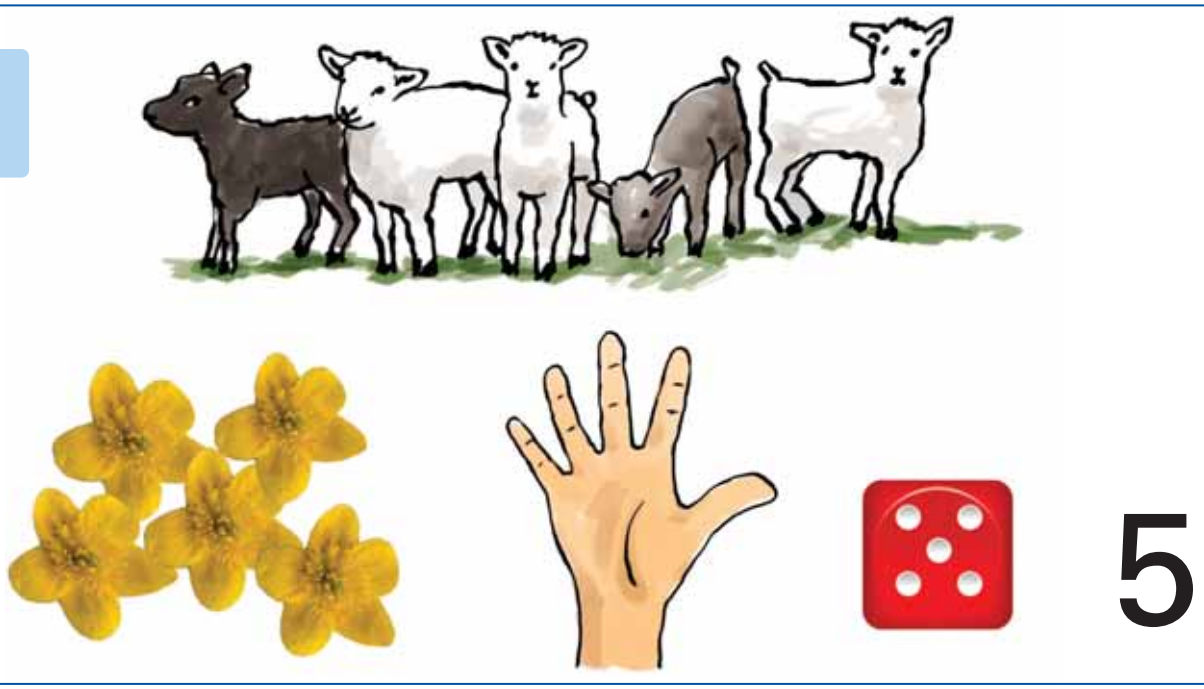

1

Prát um fimm.

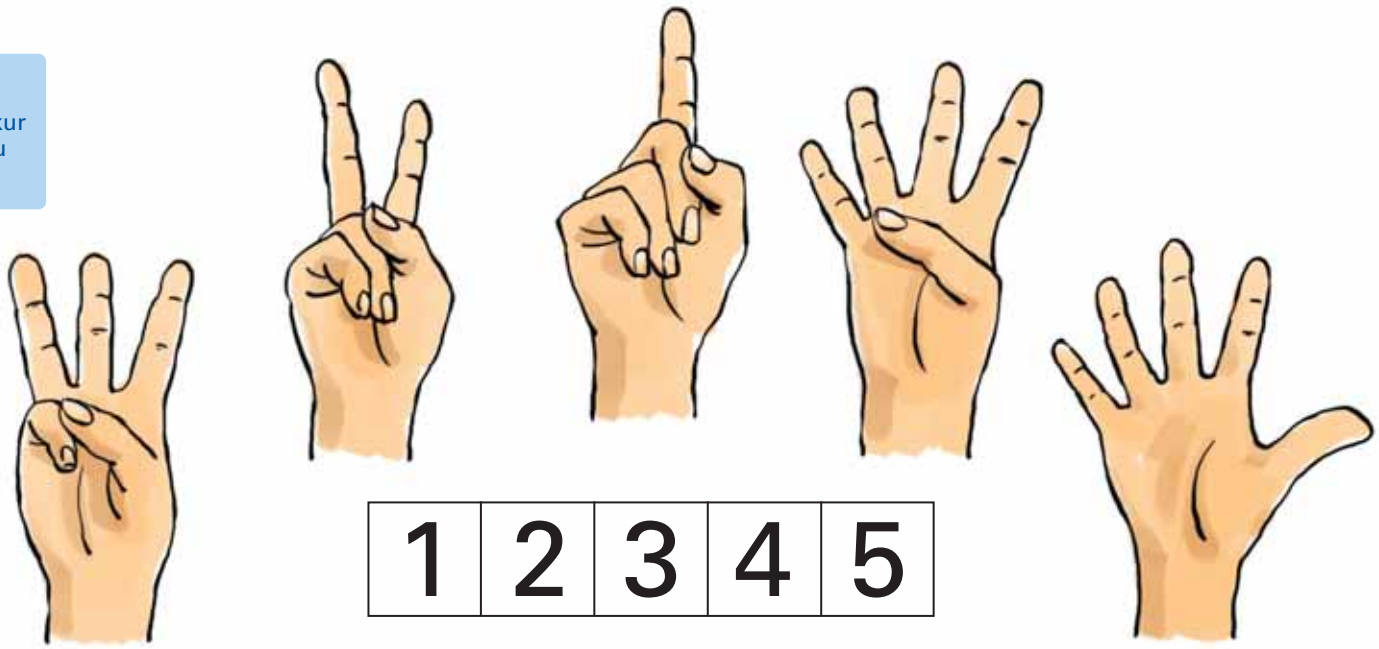

2

Tekna strikur til tey røttu tølini.

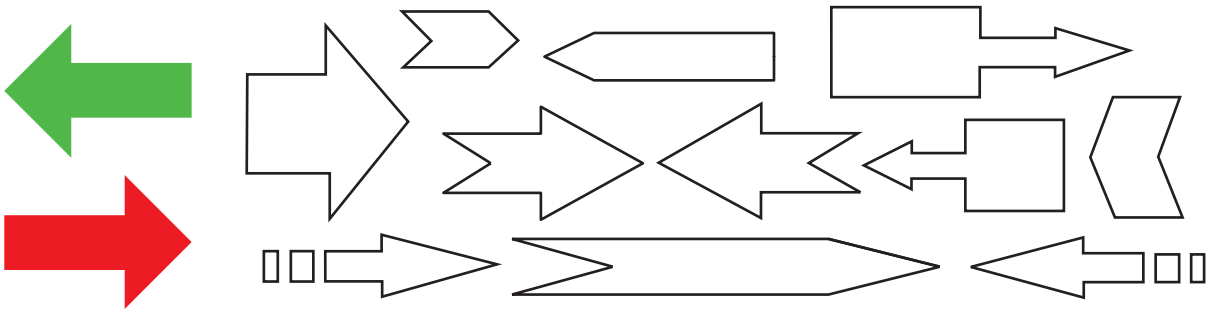

3

Pílar, sum peika til høgru, skulu litast reyðir. Pílar, sum peika til vinstru, skulu litast grønir.

1

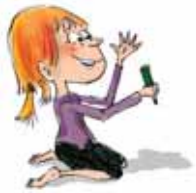

Skriva tøl.

5 5 _____ _____ _____ _____ _____ _____ _____ _____ _____

_____ _____ _____ _____ _____ _____ _____ _____ _____

2

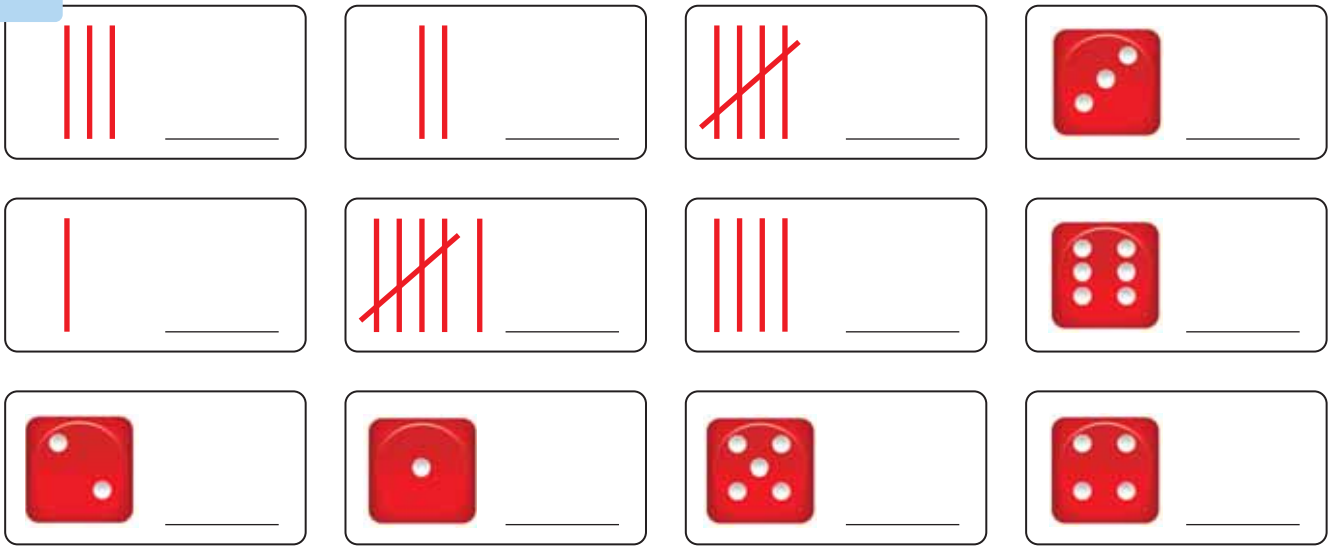

Skriva tøl.

3

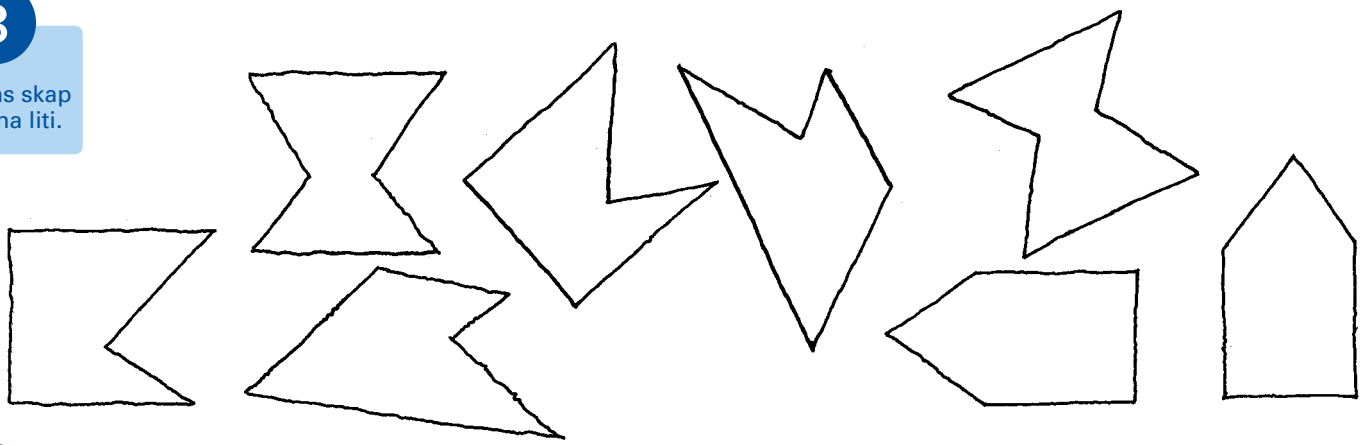

Lita eins skap við sama liti.

4

Hvagar fara fryntarnir?

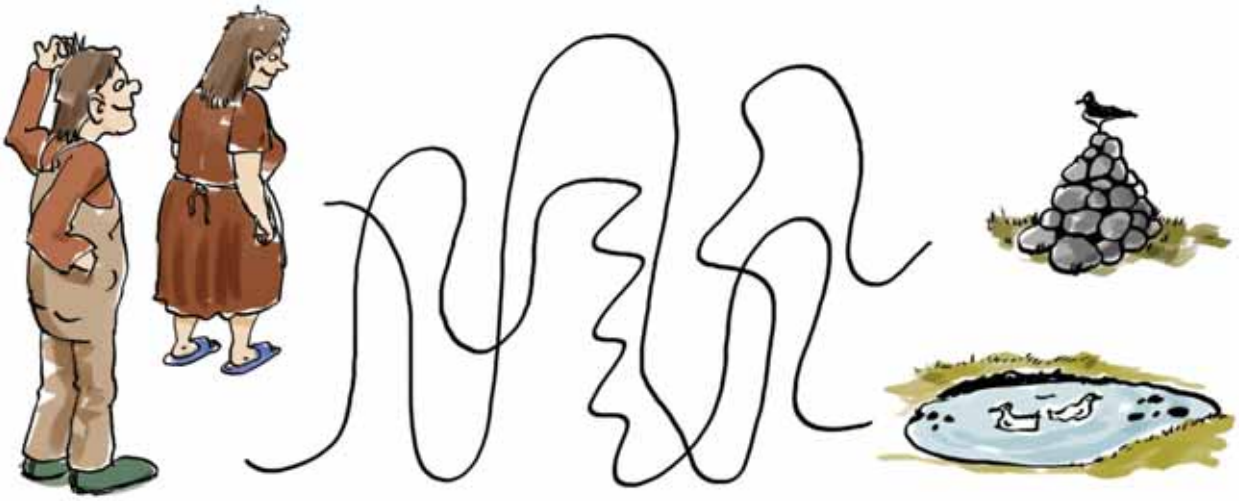

V

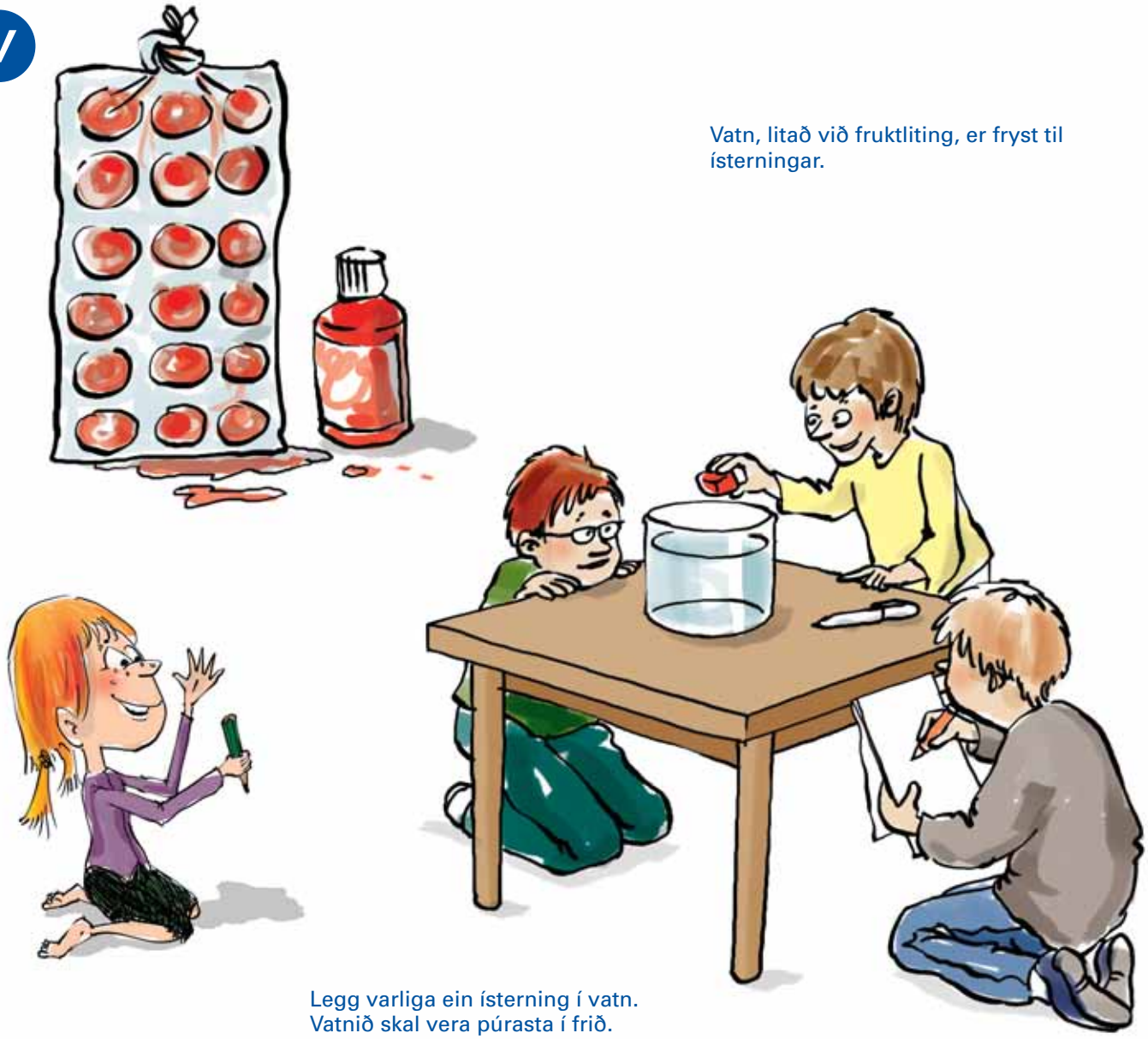

Vatn, litað við fruktliting, er fryst til ísterningar.

Legg varliga ein ísterning í vatn.
Vatnið skal vera púrasta í frið.

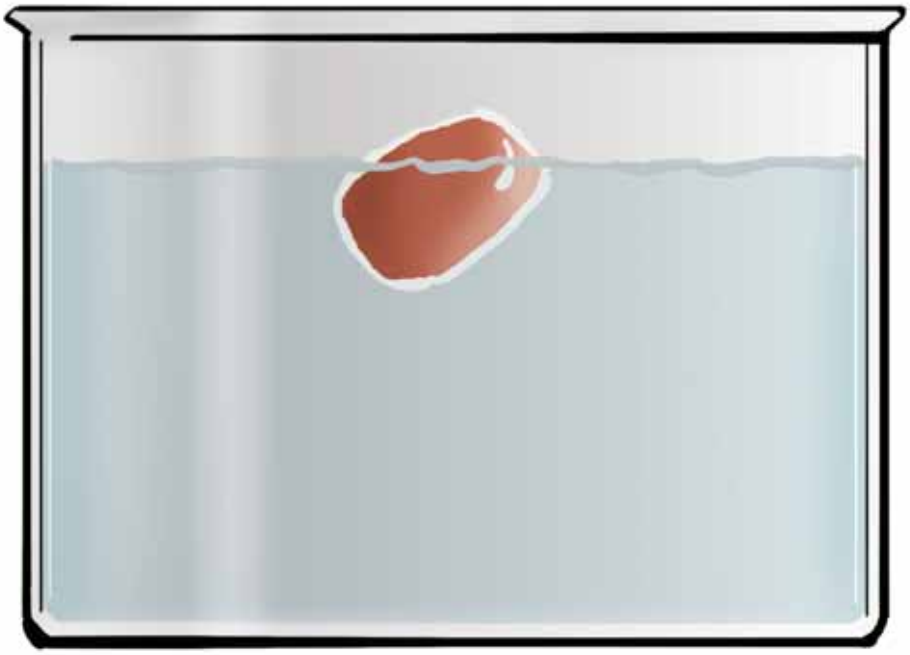

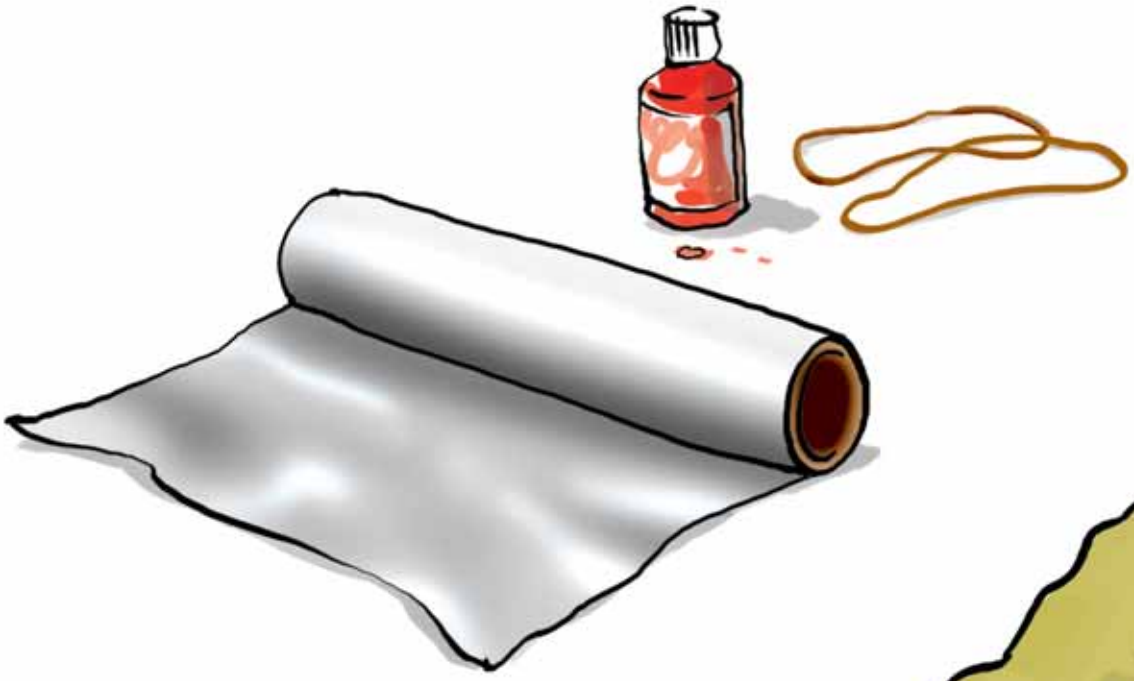

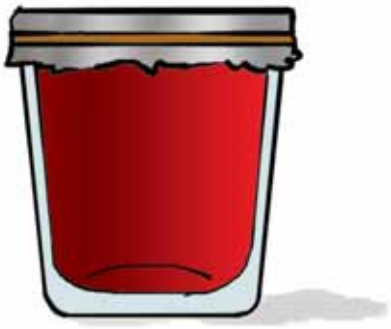

Hvat hendir, meðan ísterningurin liggur í vatninum?

Tekna tað, sum hendir.

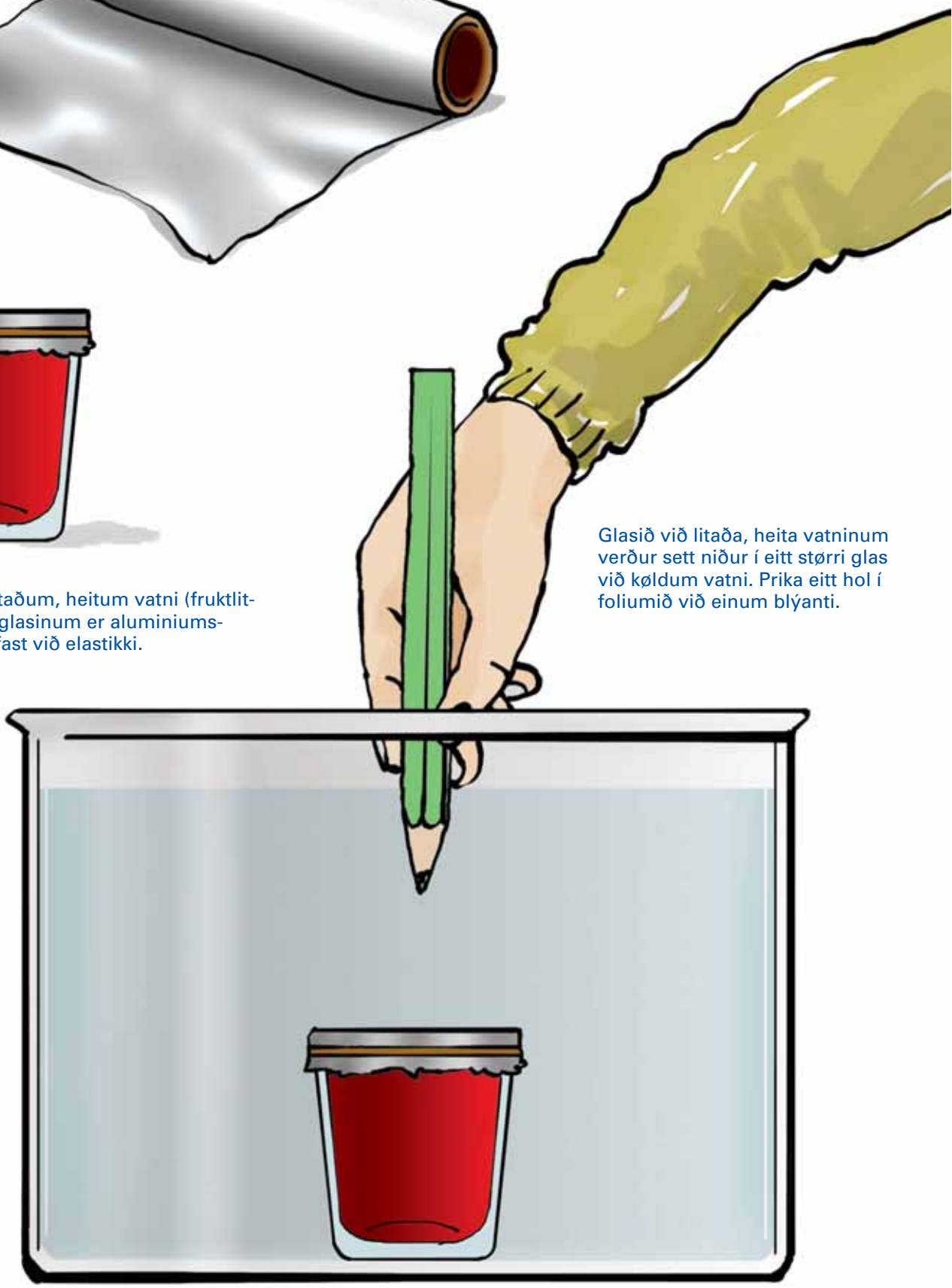

Eitt glas við litaðum, heitum vatni (fruktliting). Oman á glasinum er aluminiumsfolium spent fast við elastikki.

Glasið við litaða, heita vatninum verður sett niður í eitt størri glas við køldum vatni. Prika eitt hol í foliumið við einum blýanti.

Tekna tað, sum hendir.

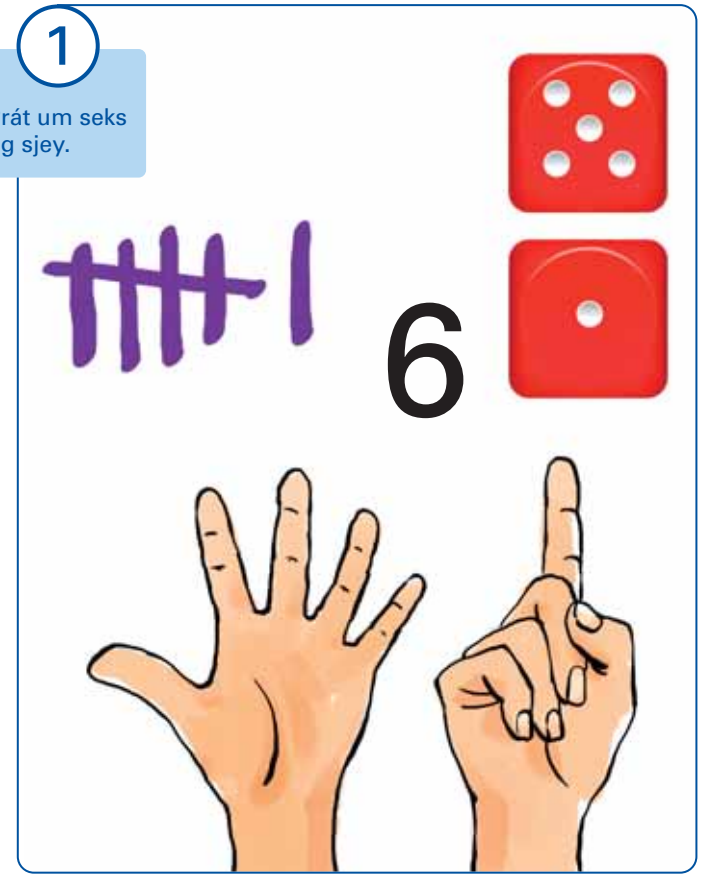

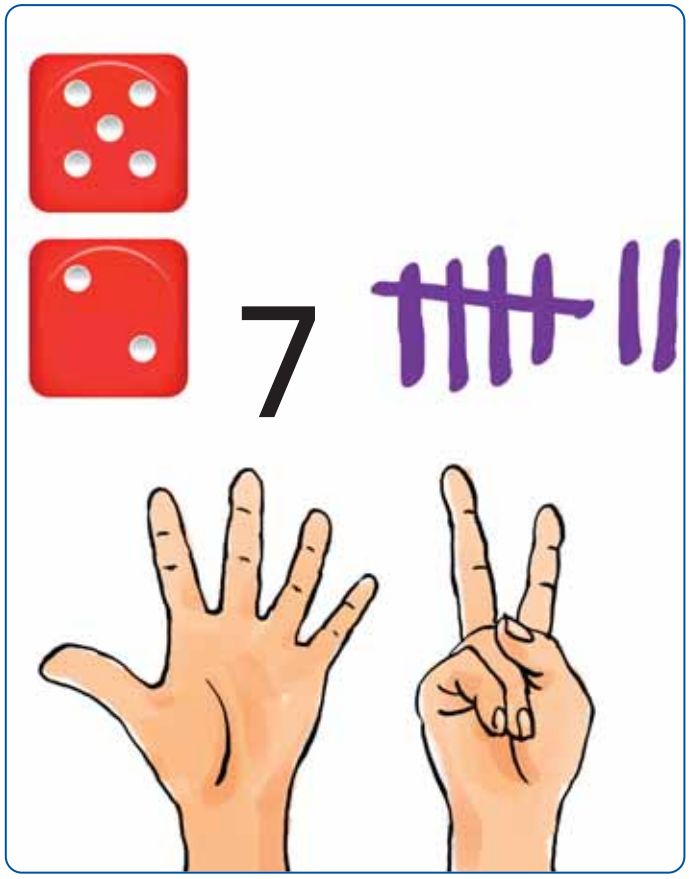

1

Prát um seks og sjey.

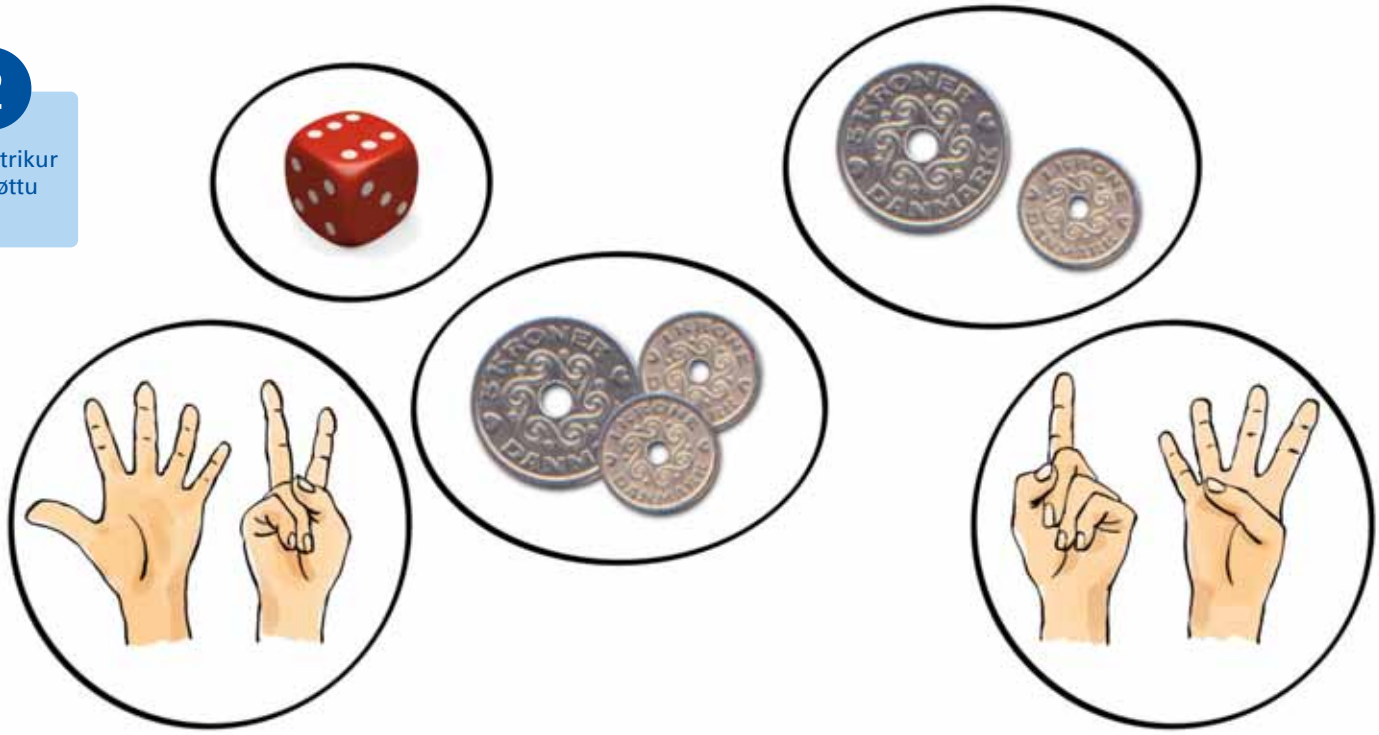

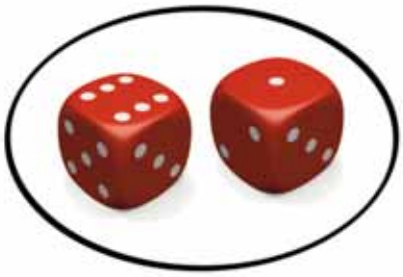

2

Tekna strikur til tey røttu tølini.

1	2	3	4	5

6	7	8	9	10

1

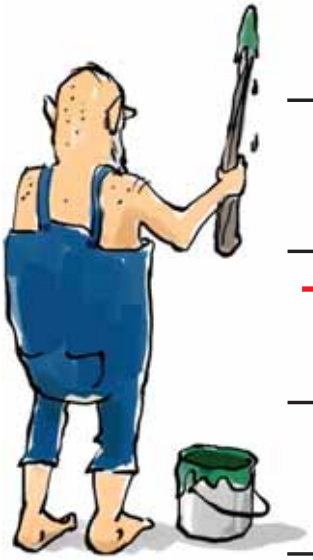

Skriva tøl.

6 6

7 7

2

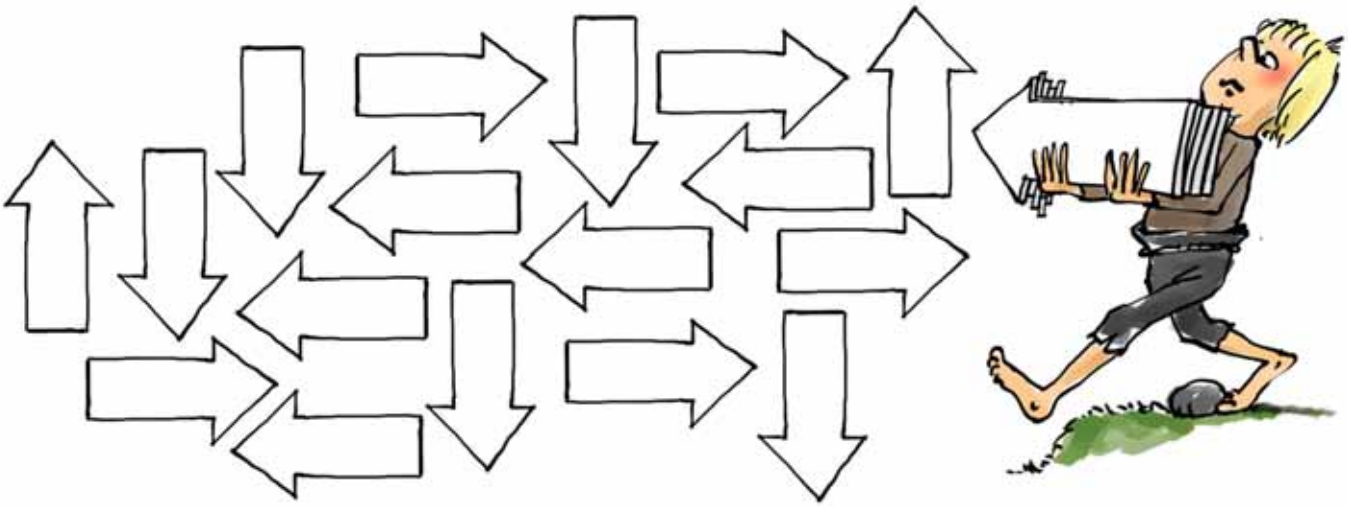

Lita pílar, sum venda sama veg, við sama liti.

3

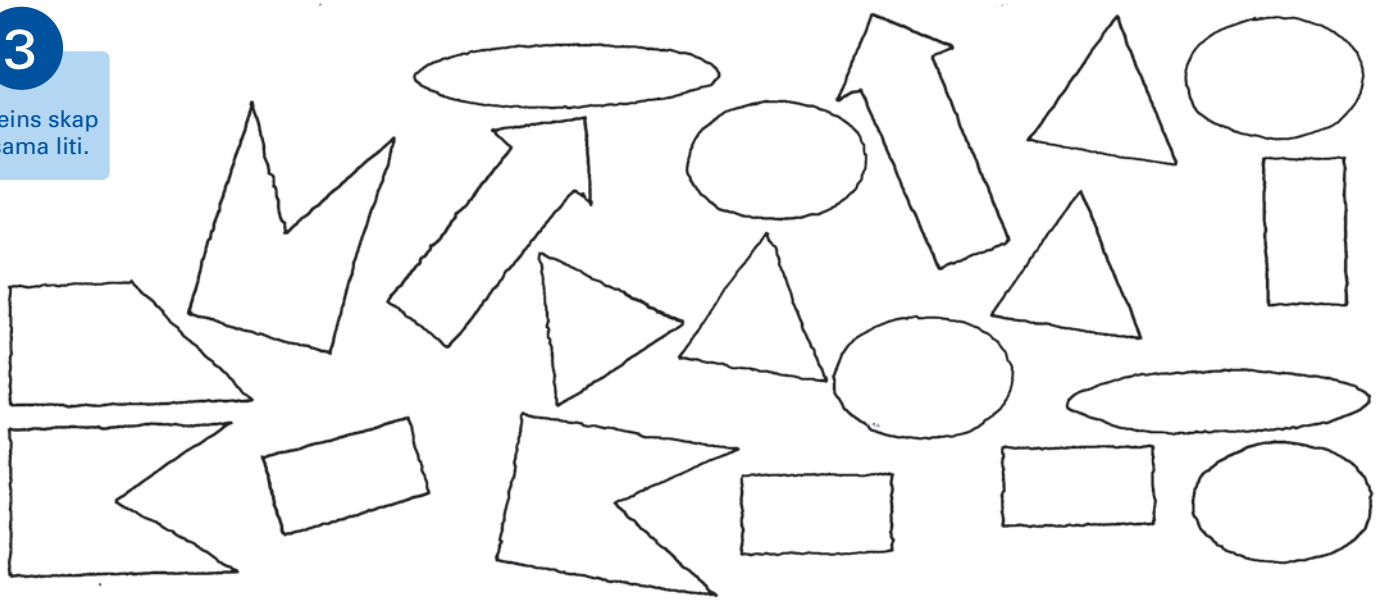

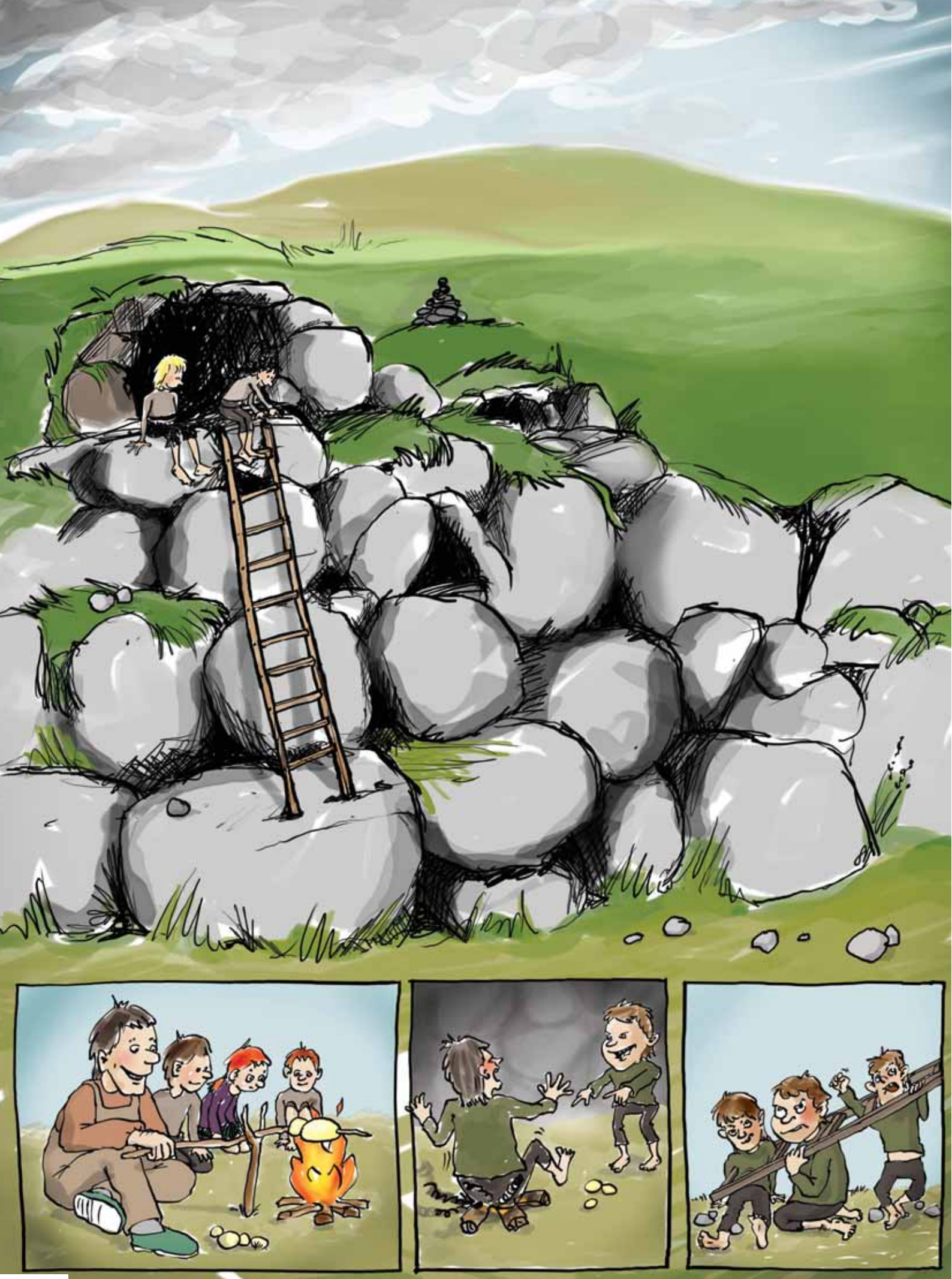

Lita eins skap við sama liti.

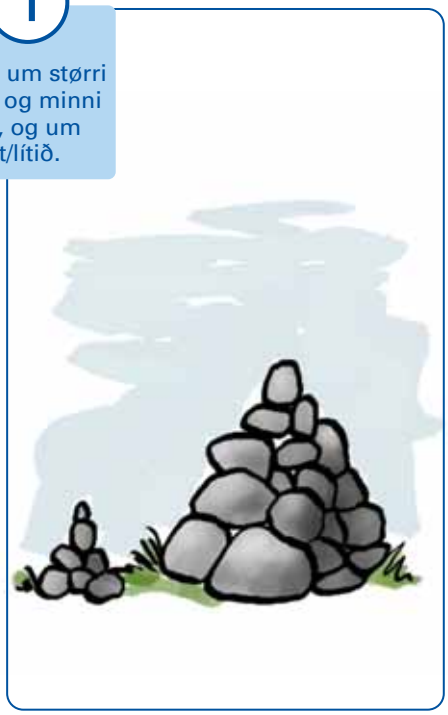

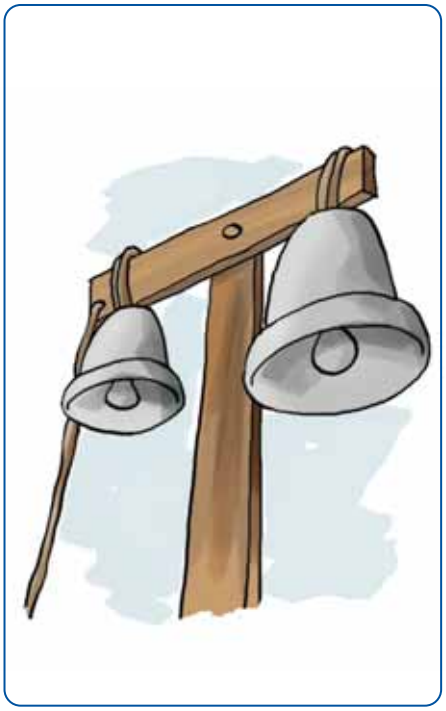

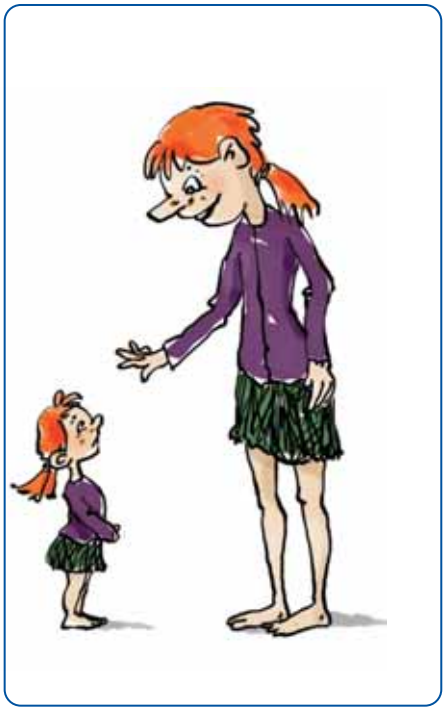

1

Prát um størri enn og minni enn, og um stórt/lítið.

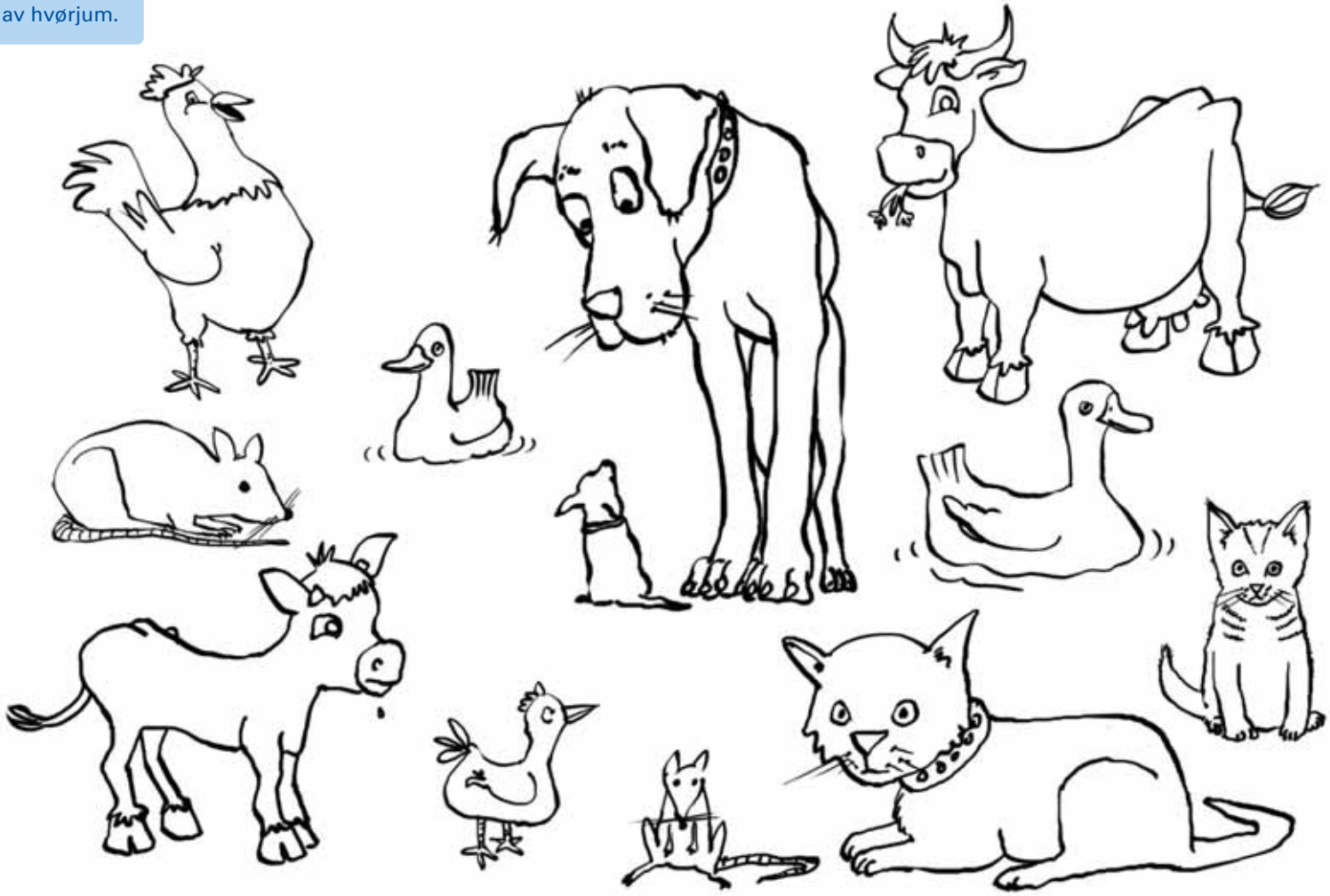

2

Lita tað størra av hvørjum.

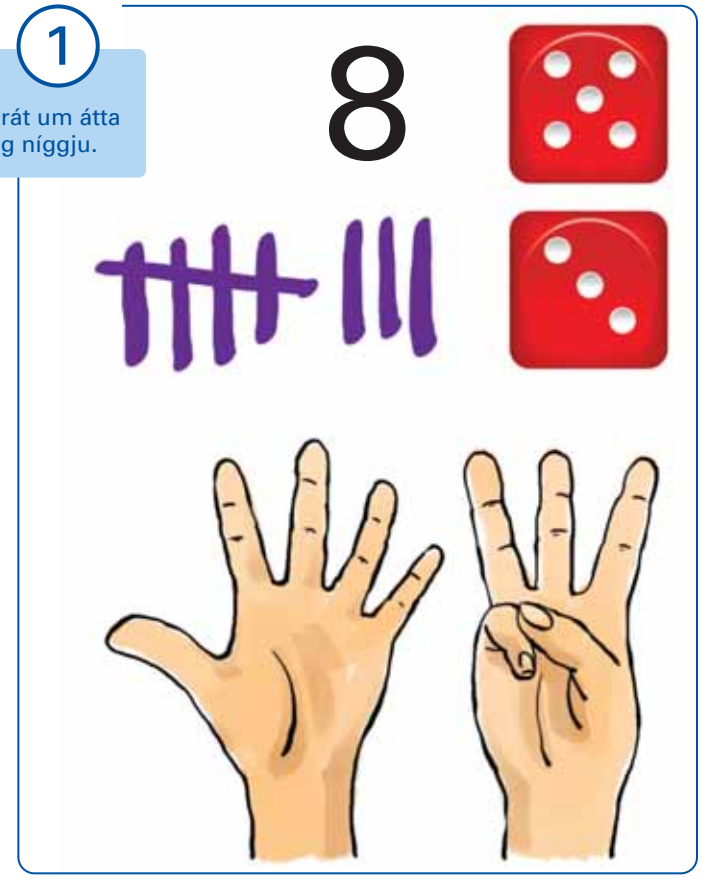

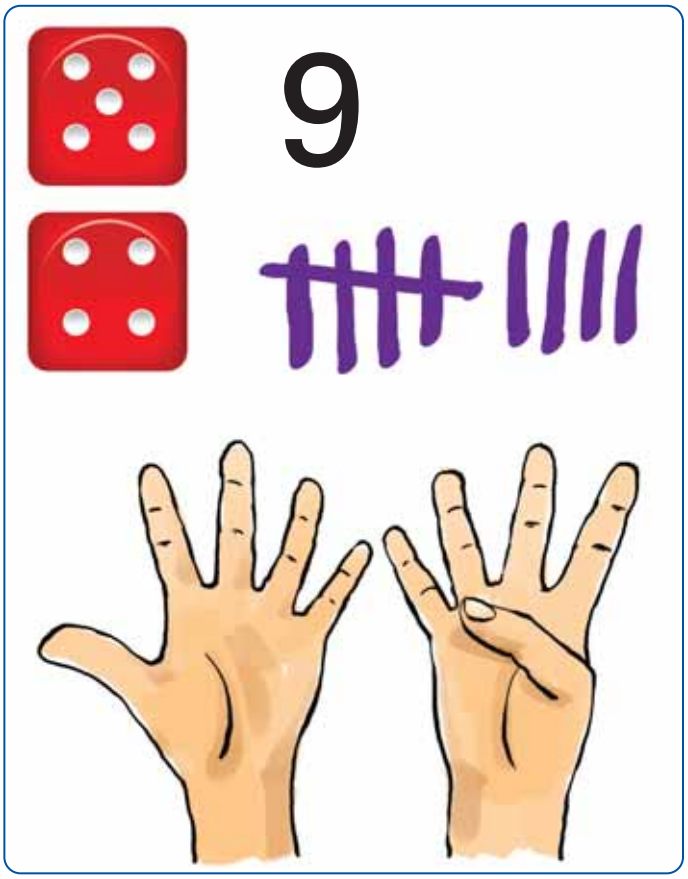

1

Prát um átta og níggju.

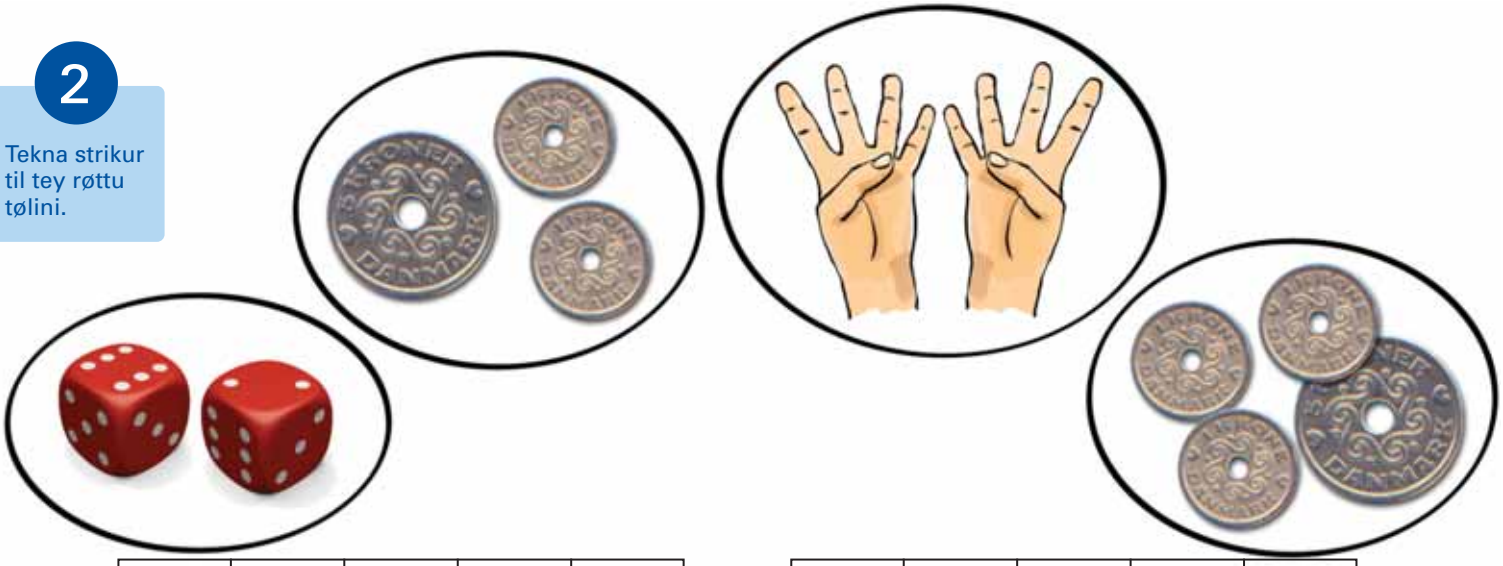

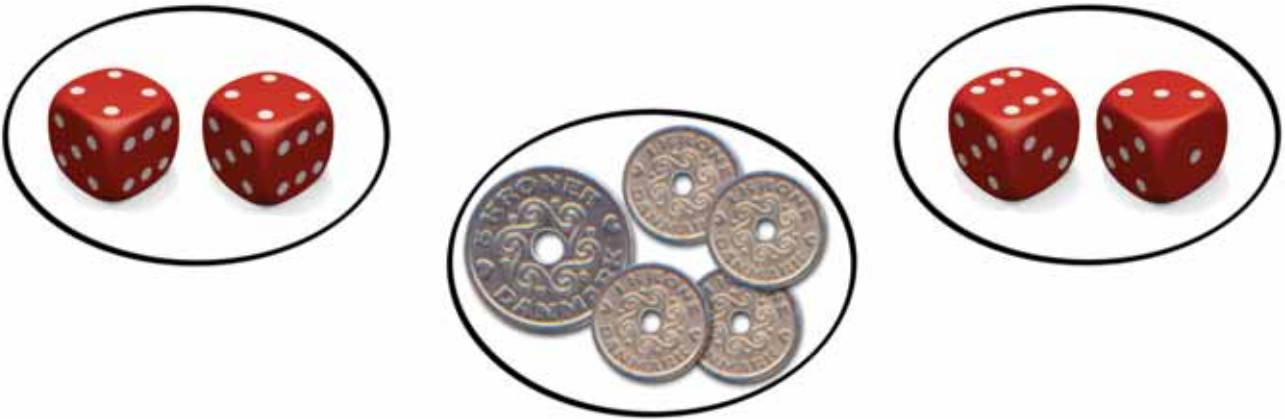

2

Tekna strikur til tey røttu tølini.

1	2	3	4	5

6	7	8	9	10

1

Skriva tøl.

8 8

9 9

2

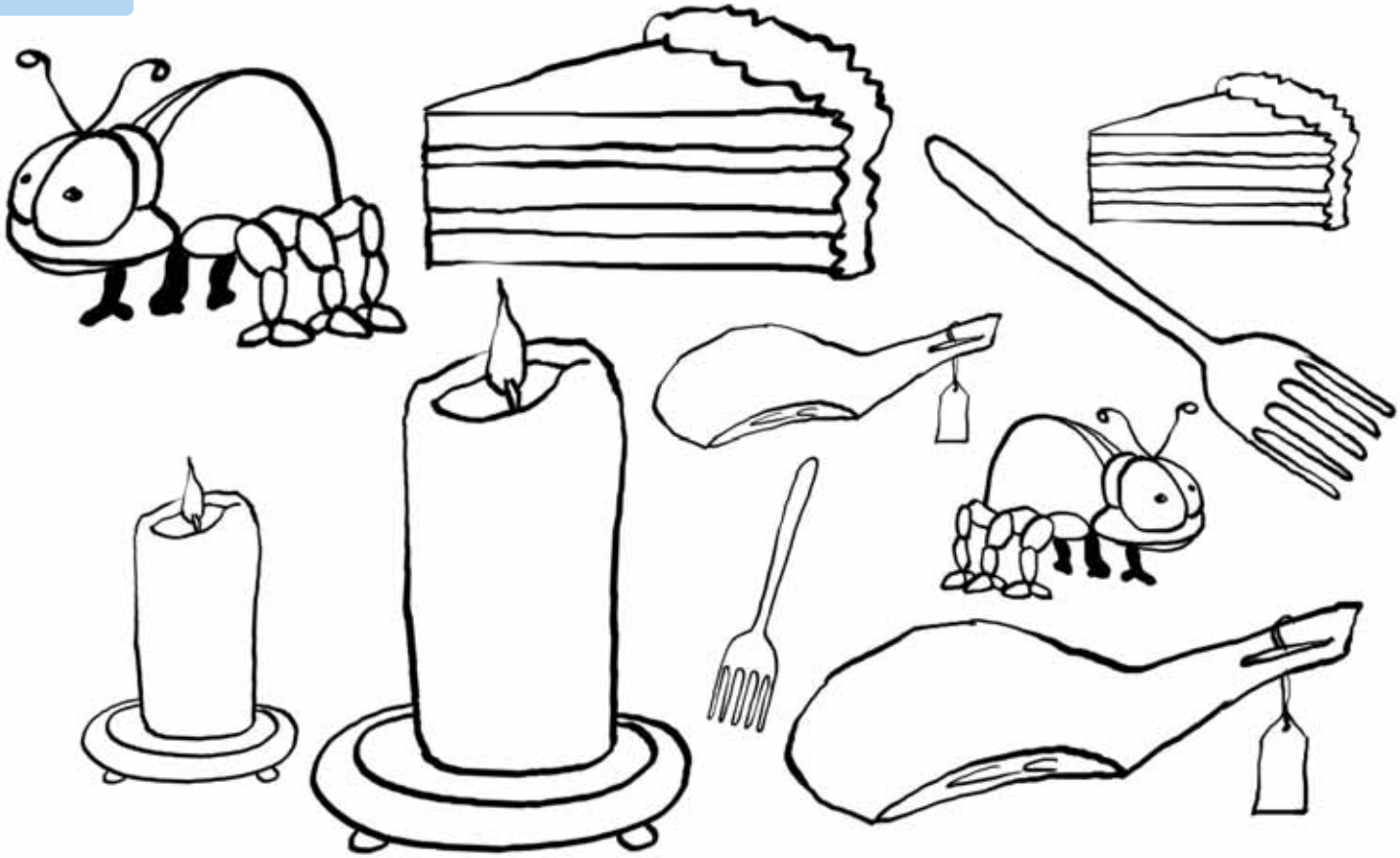

Lita tað størra av hvørjum.

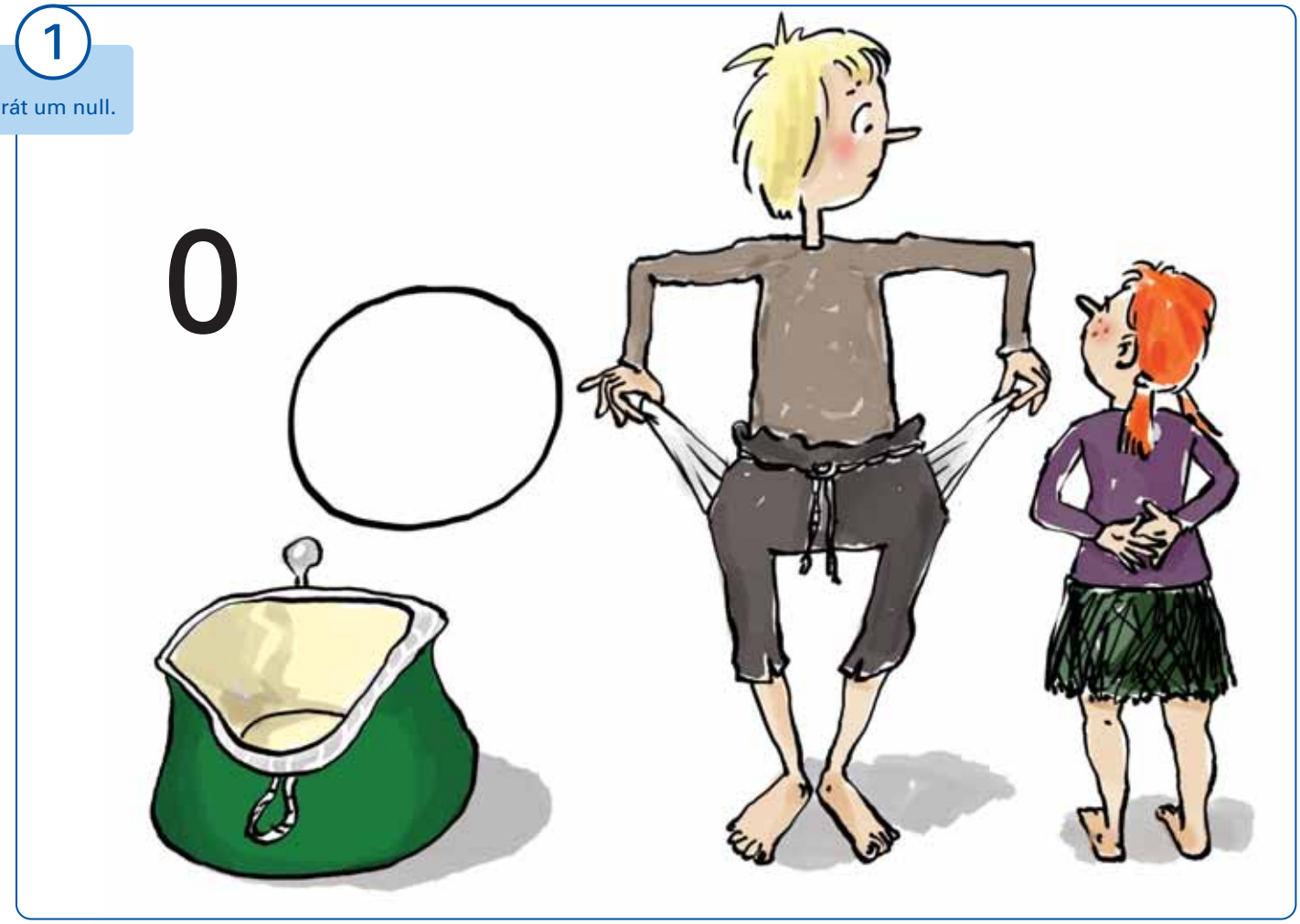

1

Prát um null.

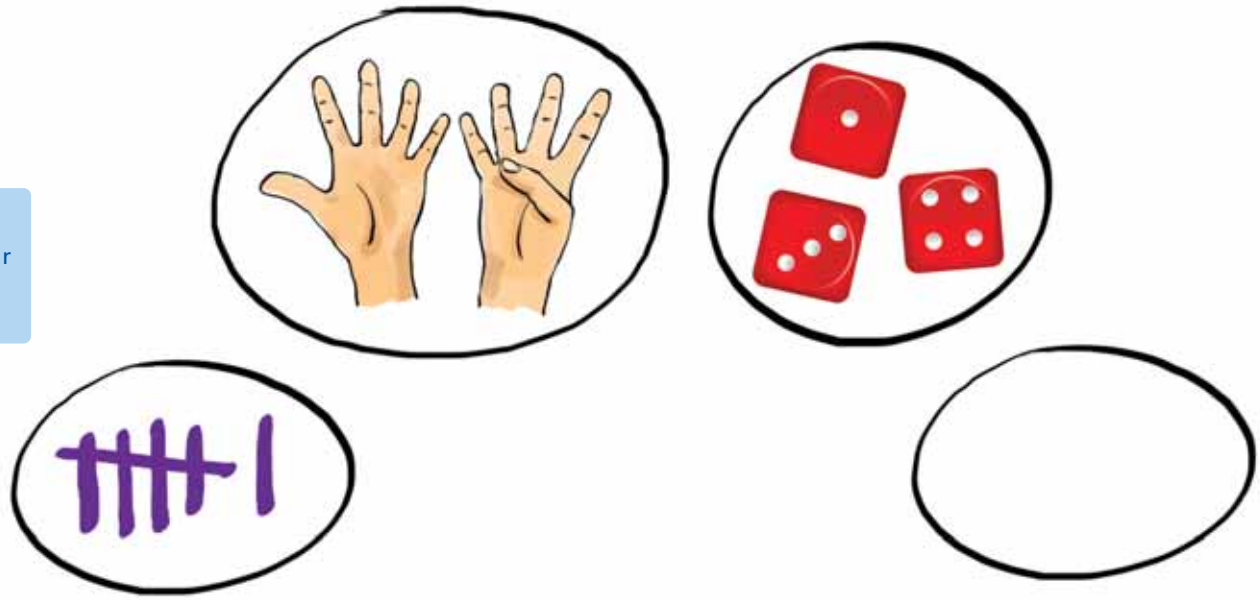

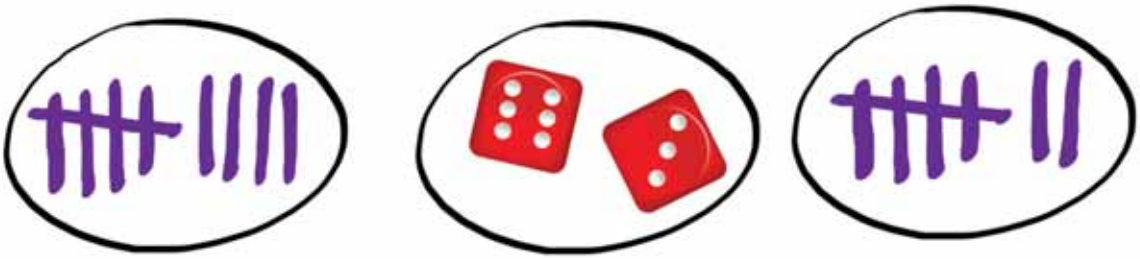

2

Tekna strikur til tey røttu tølini.

0	1	2	3	4	5

6	7	8	9	10

1

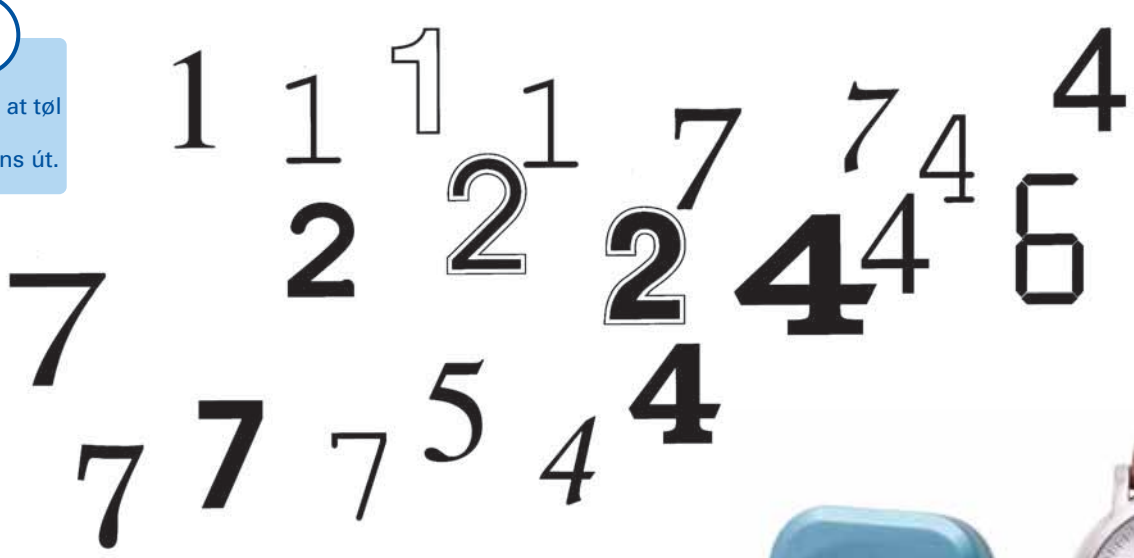

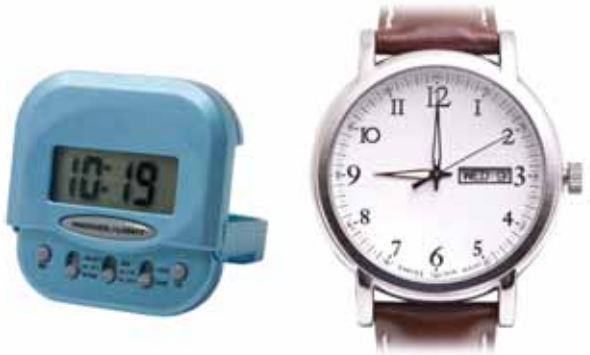

Prát um, at tøl ikki altíð síggja eins út.

2

Skriva við vanligum tølum.

9_ 5_ 6_ 4_

3

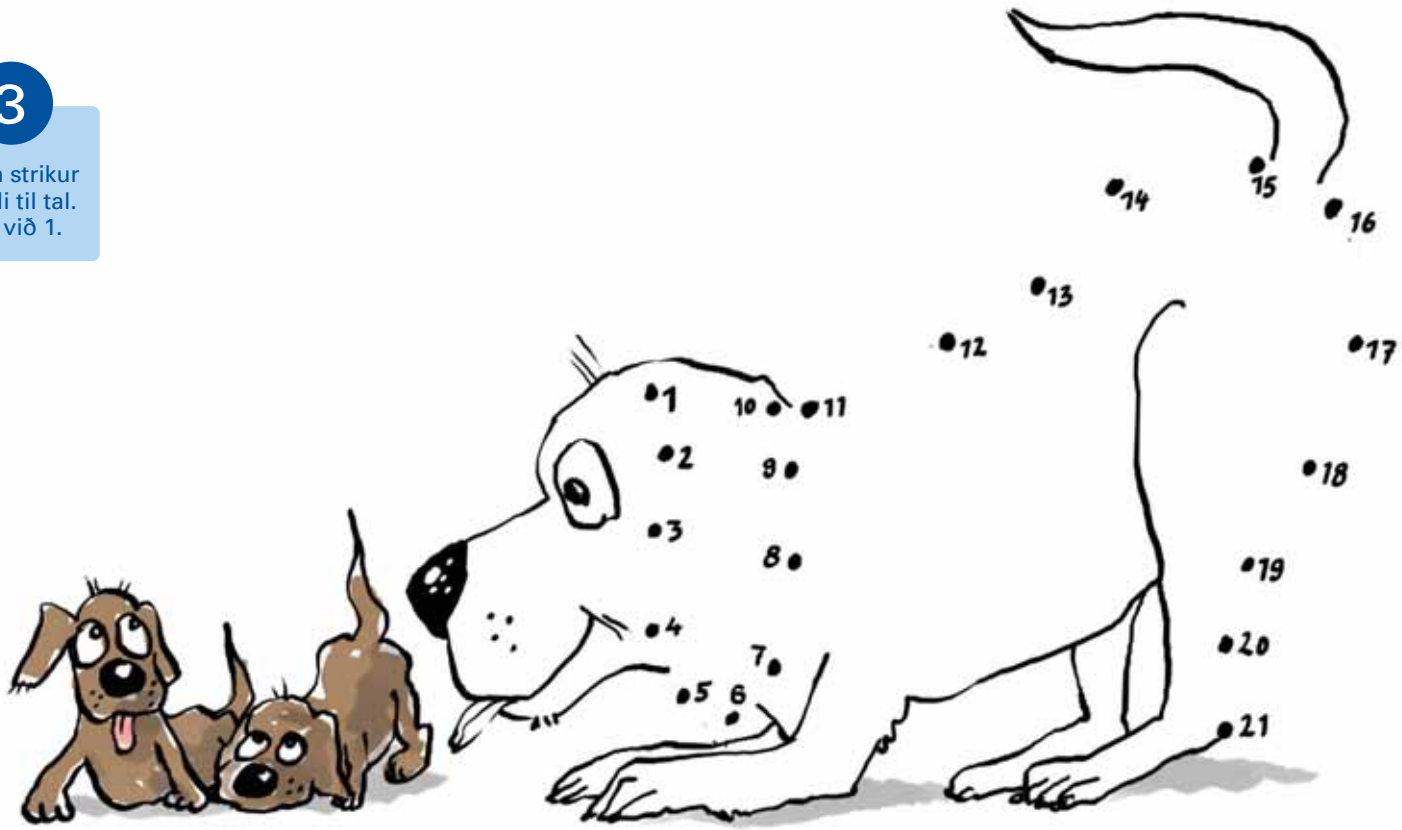

Tekna strikur frá tali til tal. Byrja við 1.

1

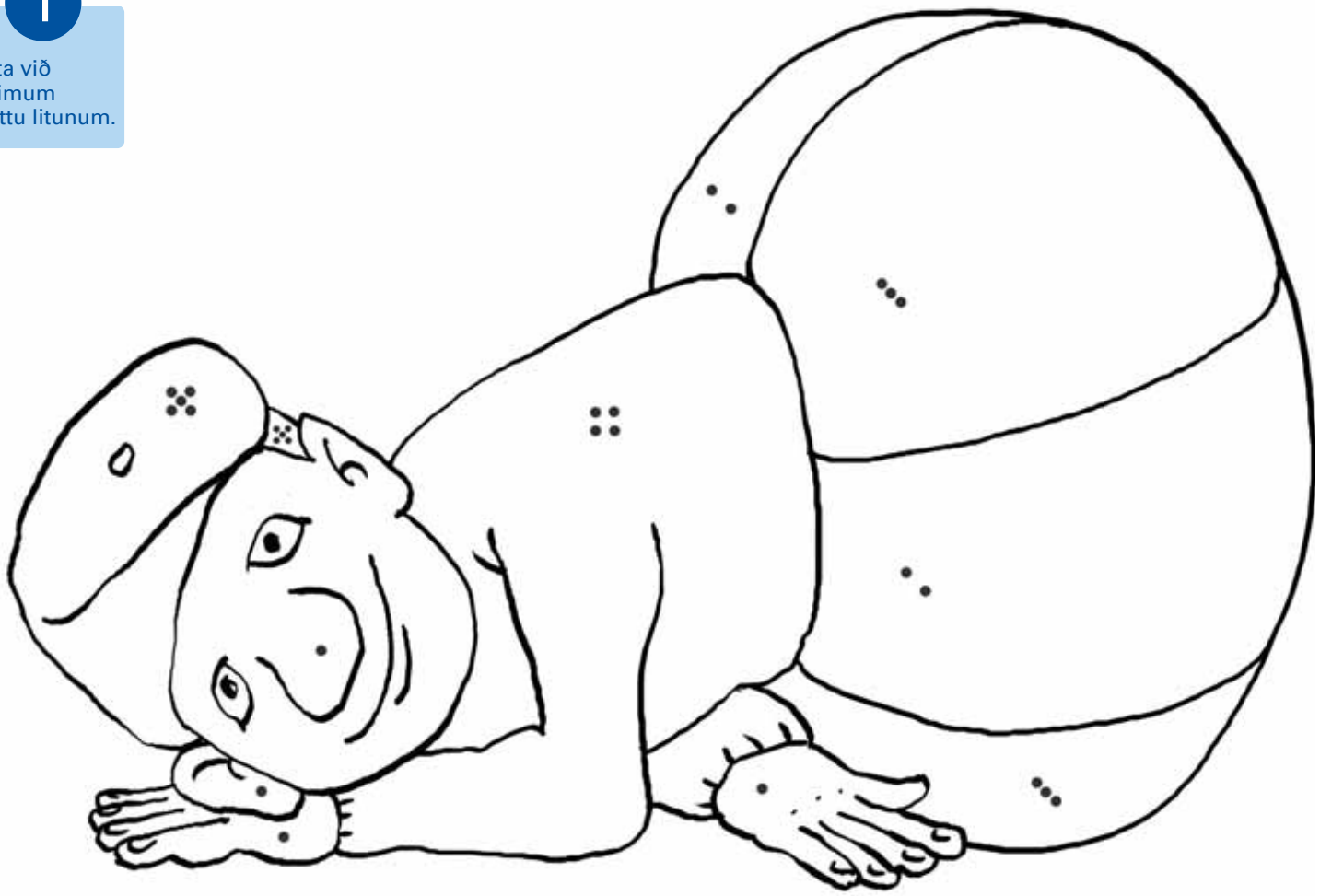

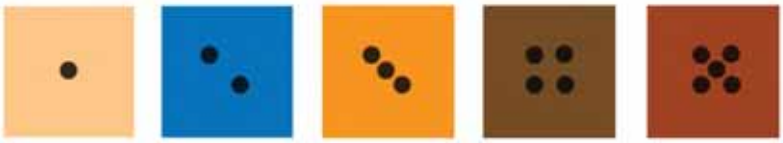

Lita við teimum røttu litunum.

2

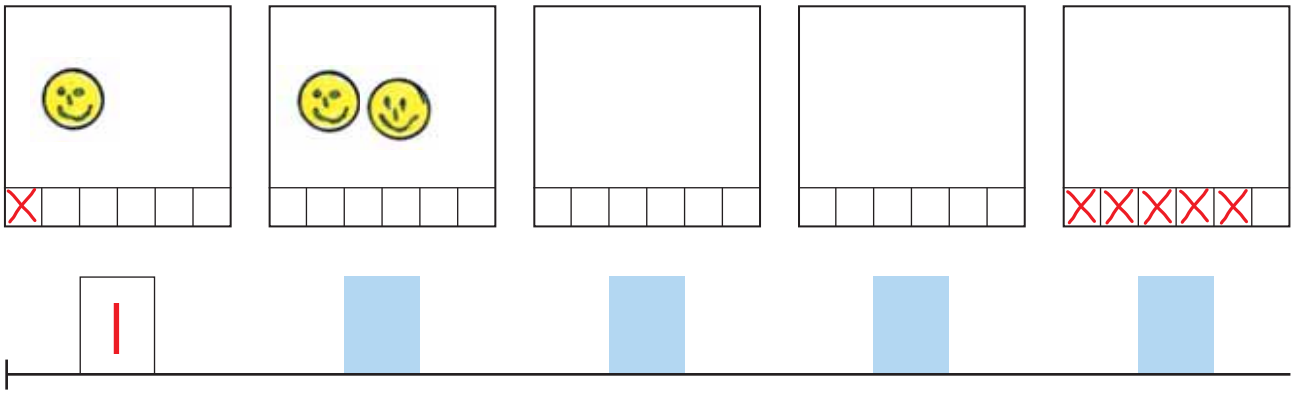

Tekna líka nógvar sólir og krossar sum talið á tallinjuni.

1

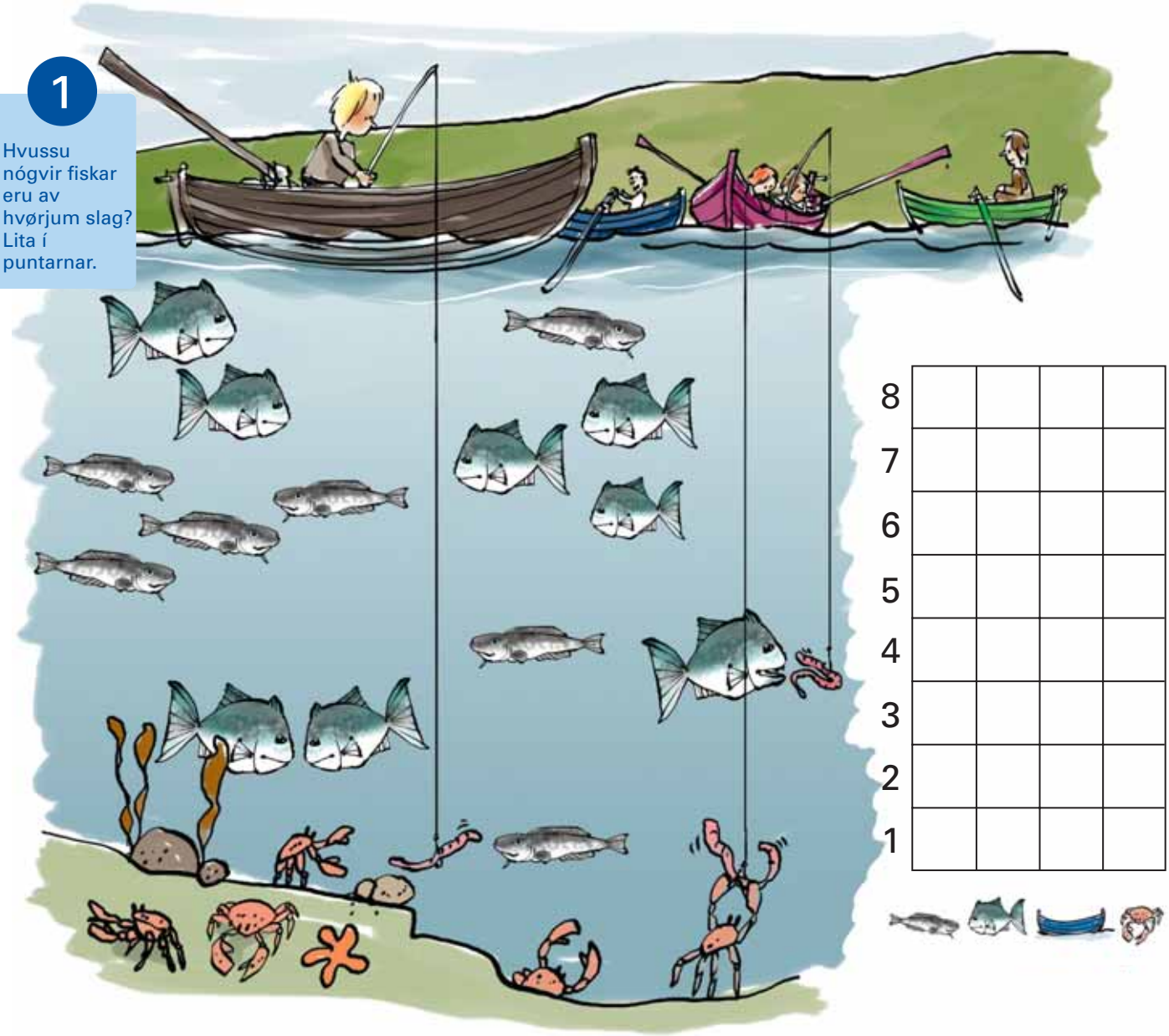

Hvussu nógvir fiskar eru av hvørjum slag? Lita í puntarnar.

8				
7				
6				
5				
4				
3				
2				
1				

2

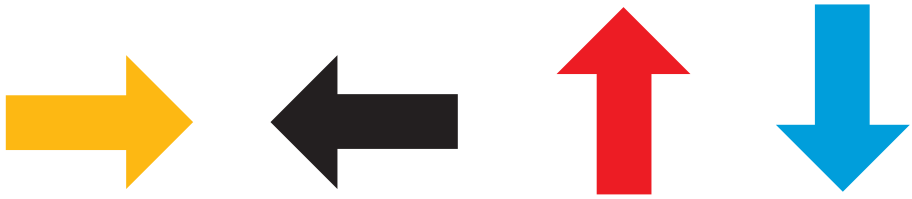

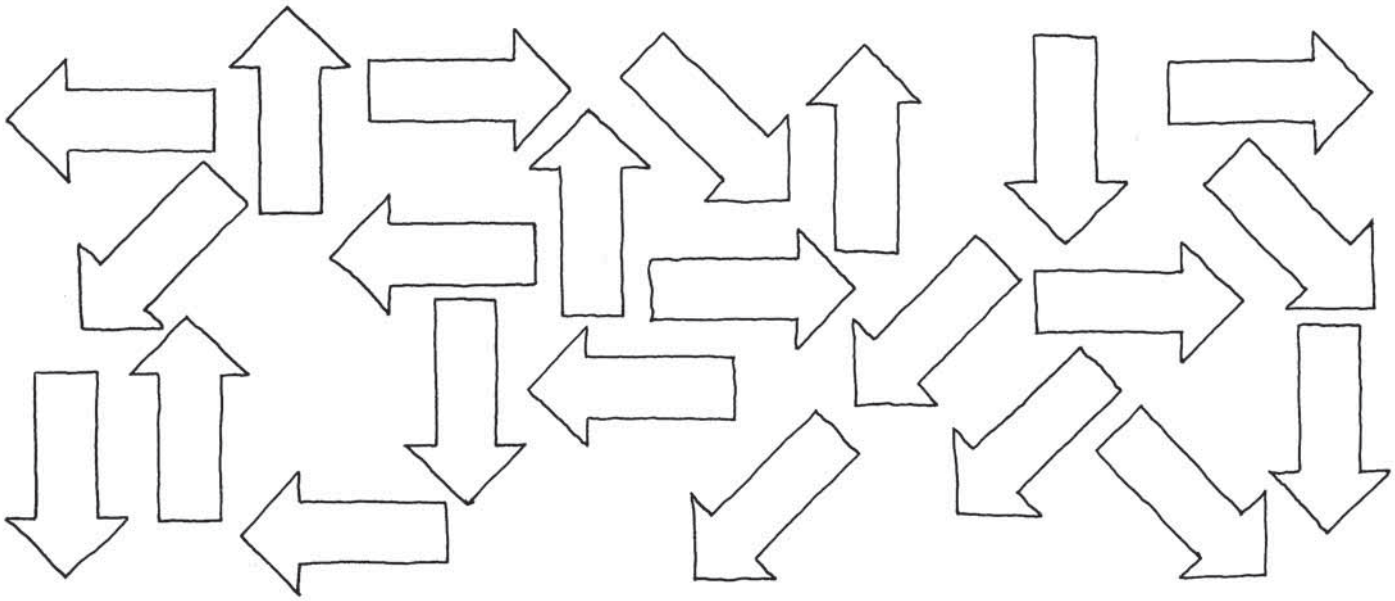

Lita pílarnar við tí rætta litinum.

1

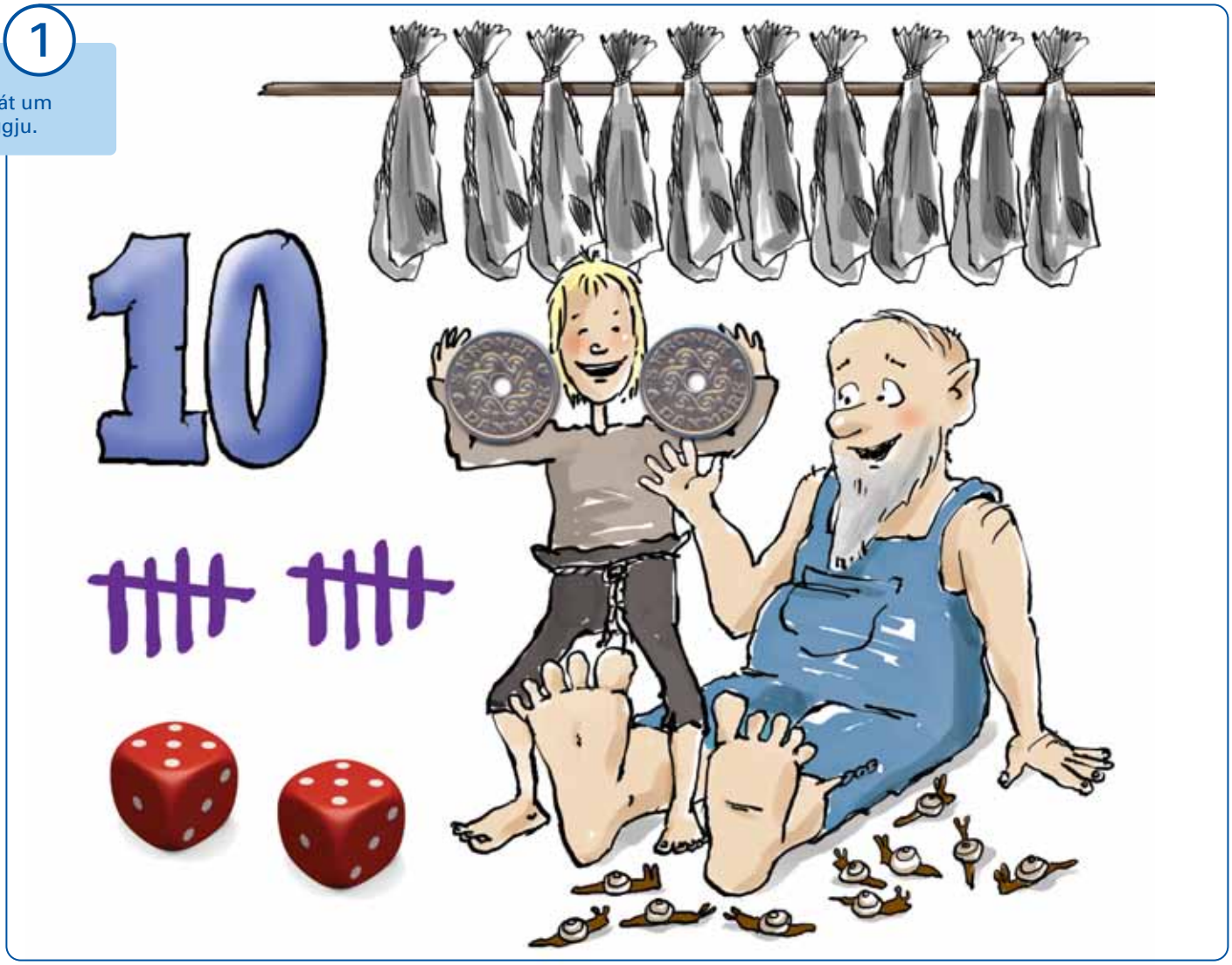

Prát um tíggju.

2

Hvussu nógv er klokkan?

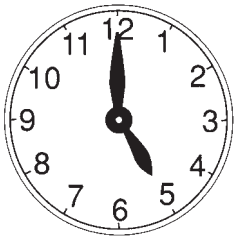

_____

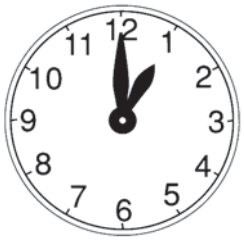

_____

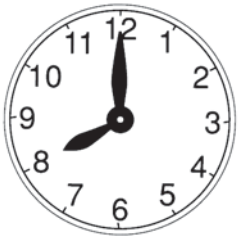

_____

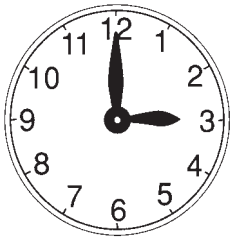

_____

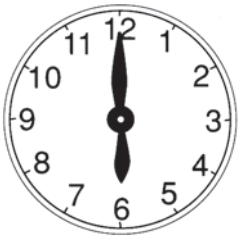

_____

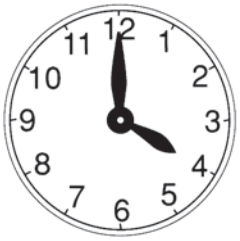

_____

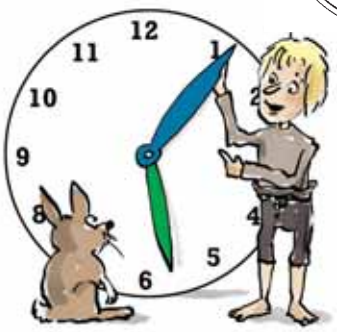

1

Skriva tøl.

10 10 ___ ___ ___ ___ ___ ___ ___

___ ___ ___ ___ ___ ___ ___ ___ ___

___ ___ ___ ___ ___ ___ ___ ___ ___

2

Tekna so nógv skap, sum talið sigur.

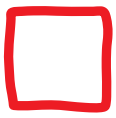

7

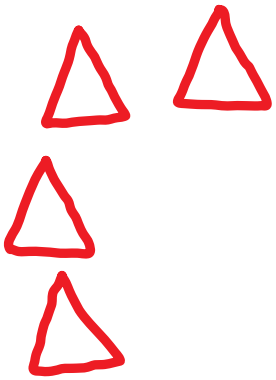

10

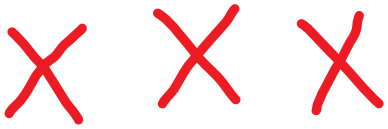

9

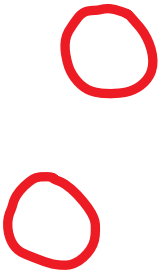

8

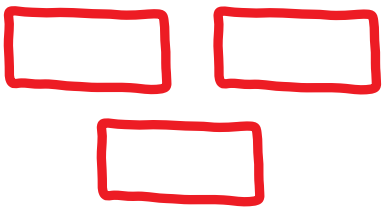

8

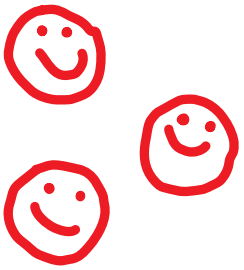

10

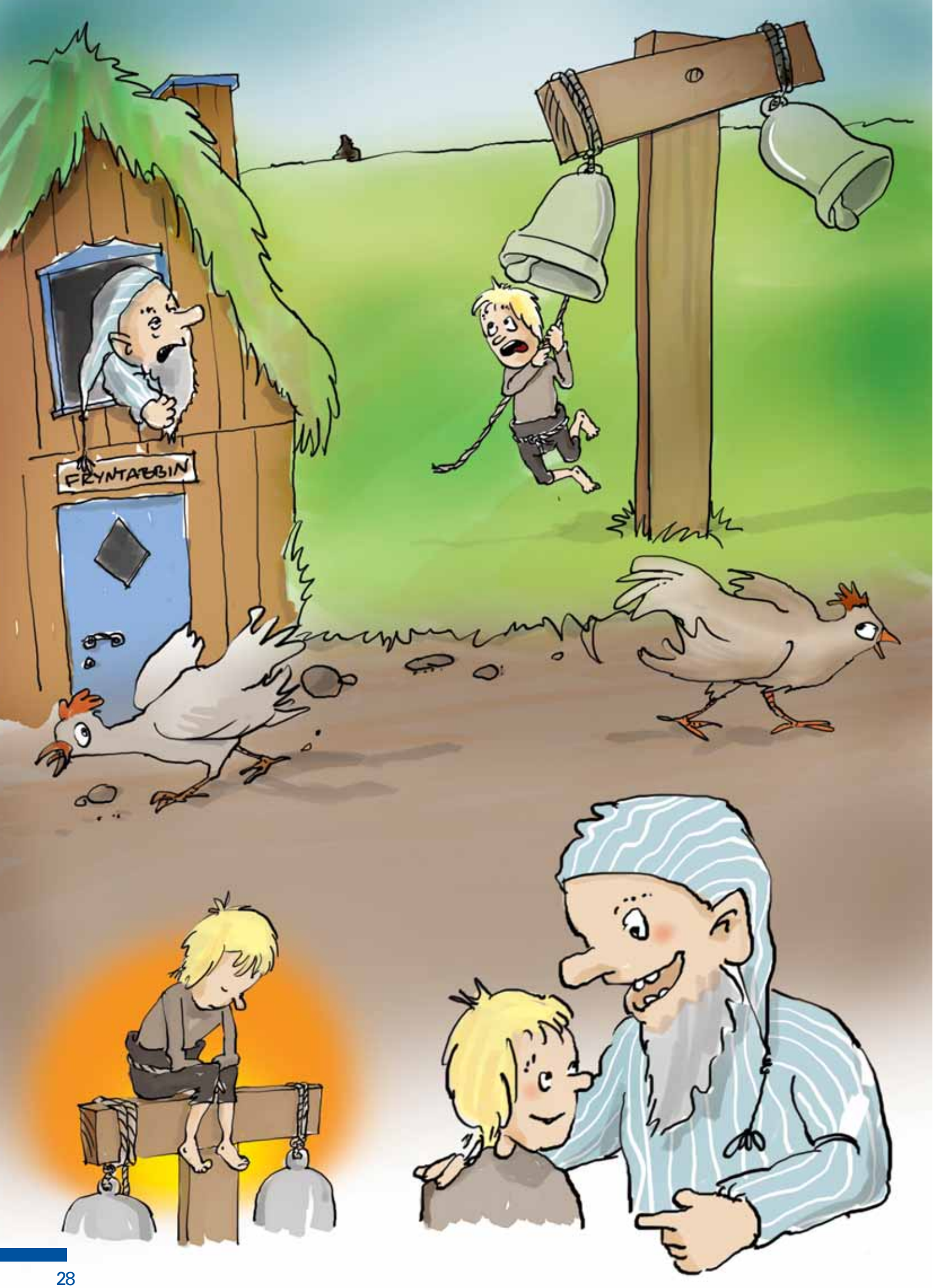
FRYNTABBIN

1

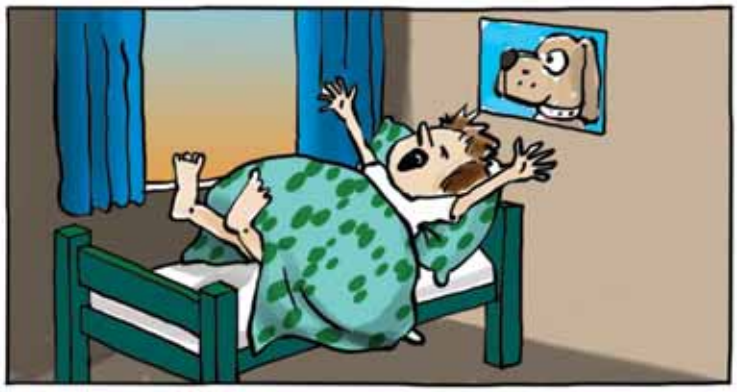

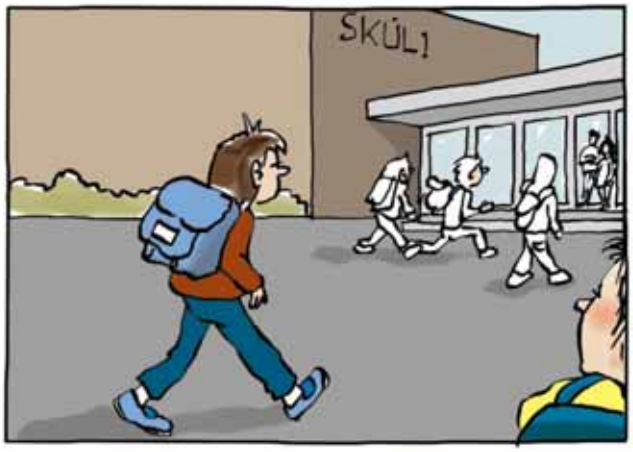

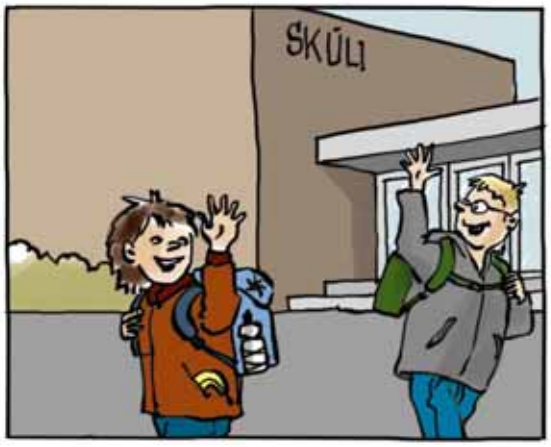

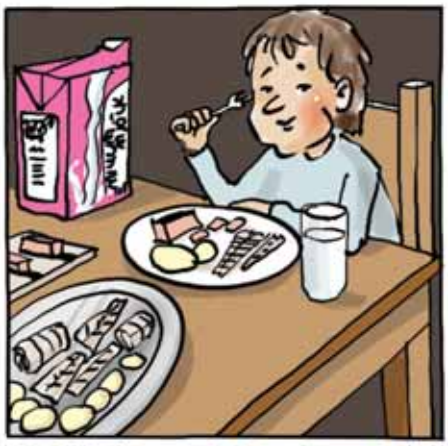

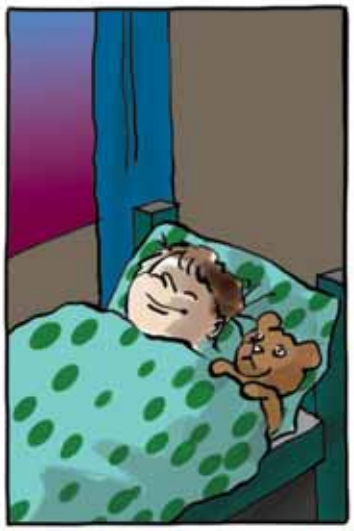

Nær fert tú upp?
Nær skalt tú í skúla?
Nær ert tú liðugur í skúlanum?
Nær etur tú?
Nær skalt tú í song?

2

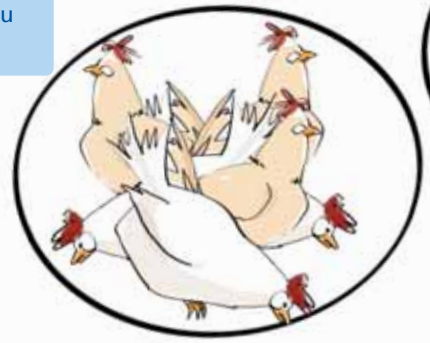

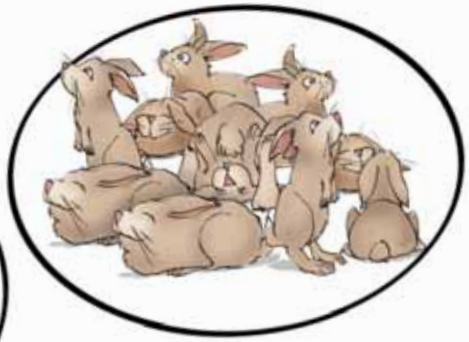

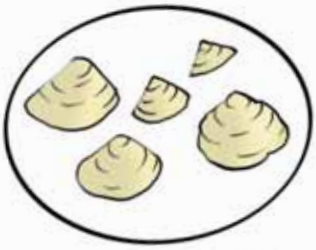

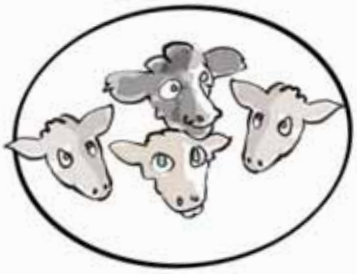

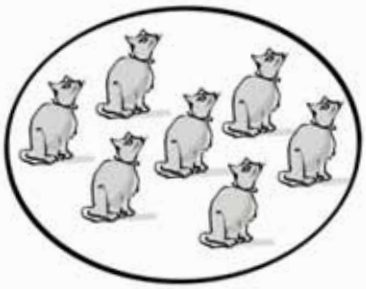

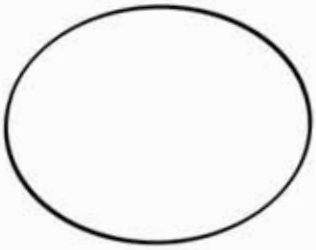

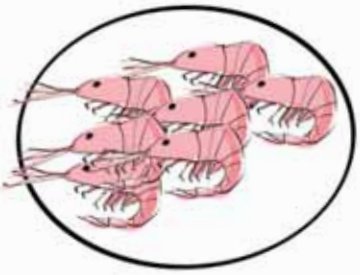

Tekna strikur til tey røttu tølini.

0	1	2	3	4	5

6	7	8	9	10

1

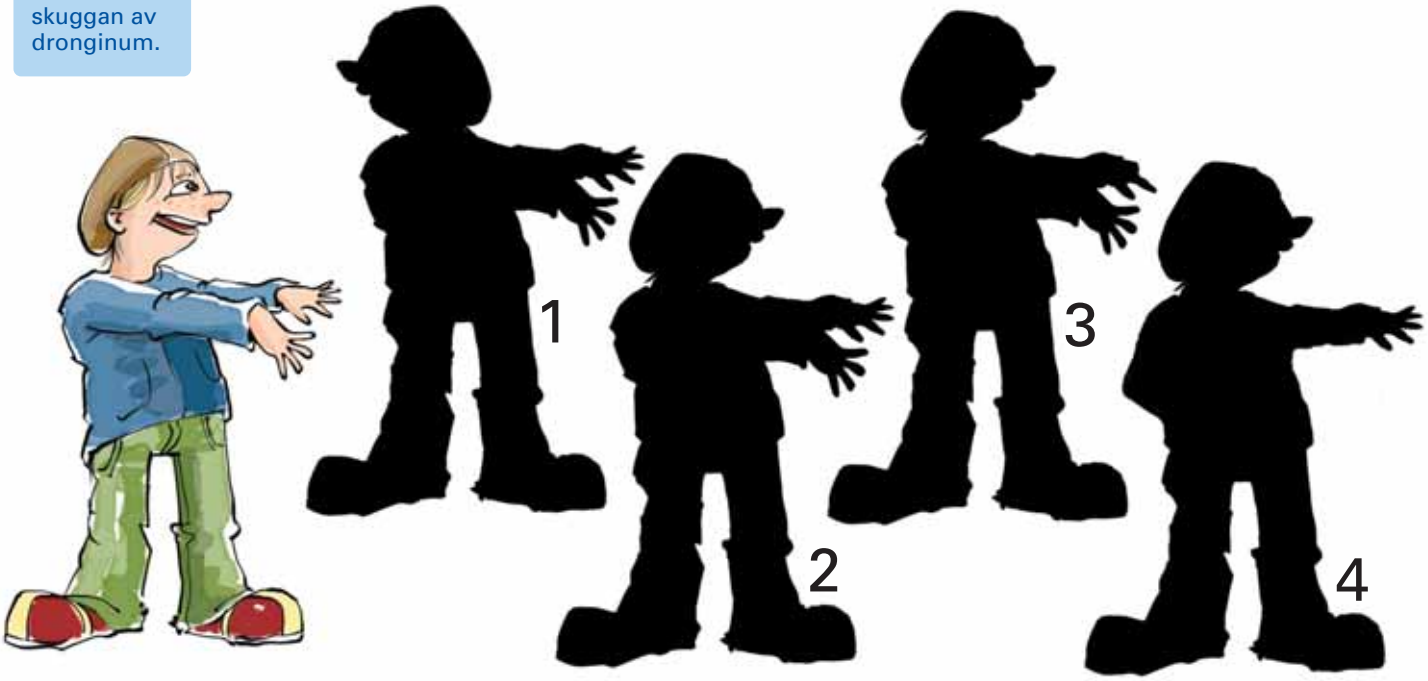

Finn rætta skuggan av dronginum.

2

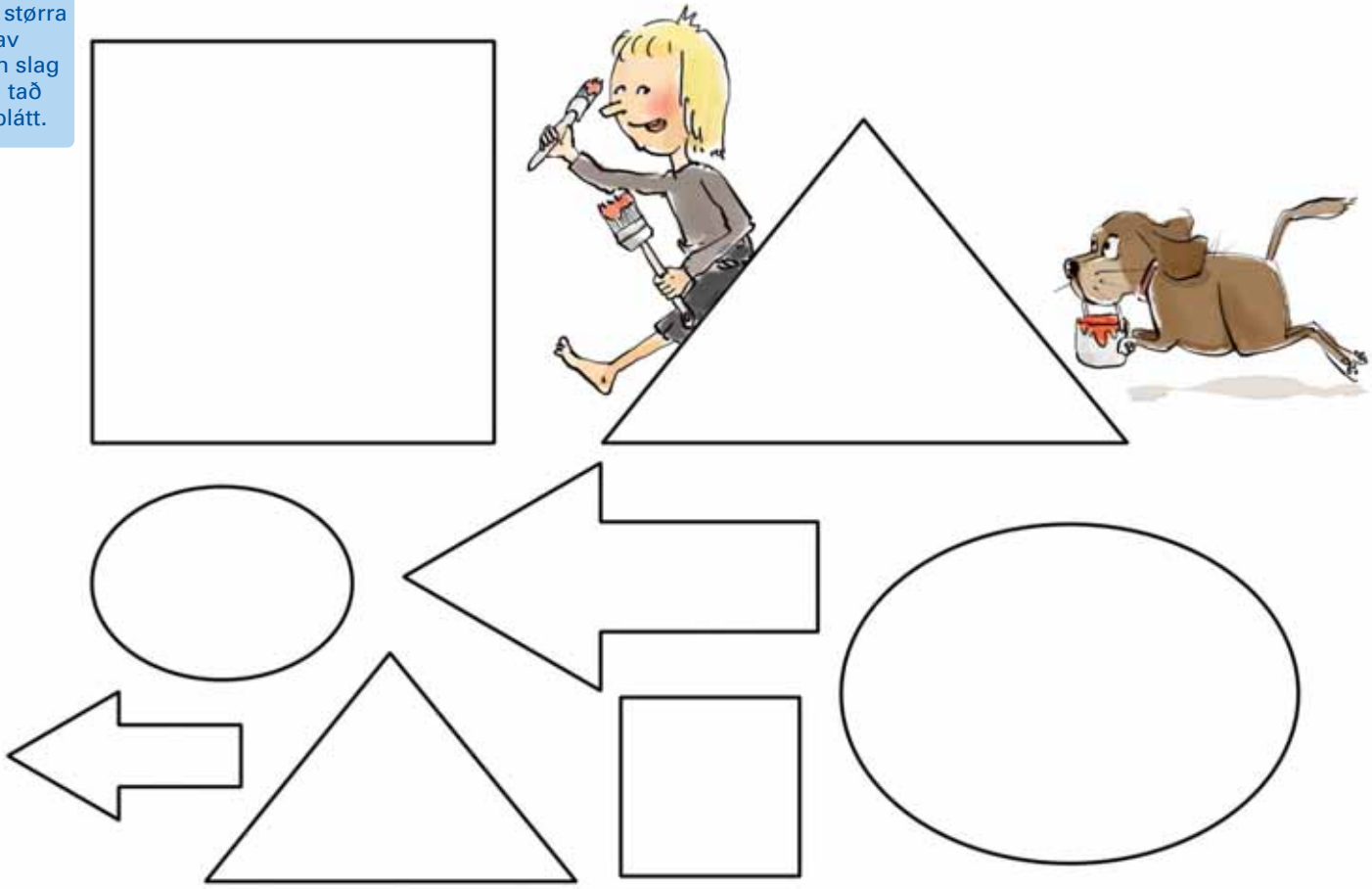

Lita tað størra skapið av hvørjum slag reytt og tað minna blátt.

1

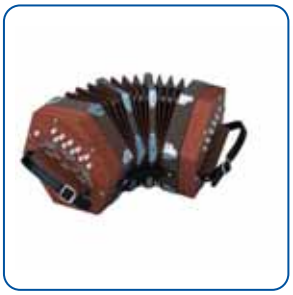

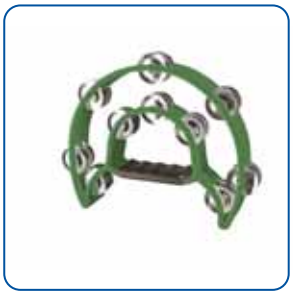

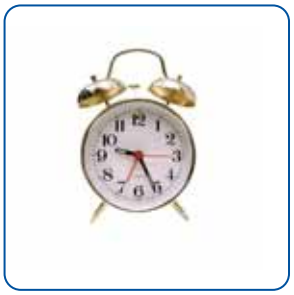

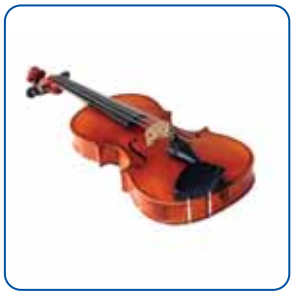

Strika tað, sum líkist burturúr.

2

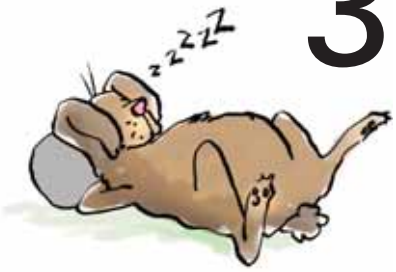

Lita tølini talgild.

3 5 4

7 8 2

3

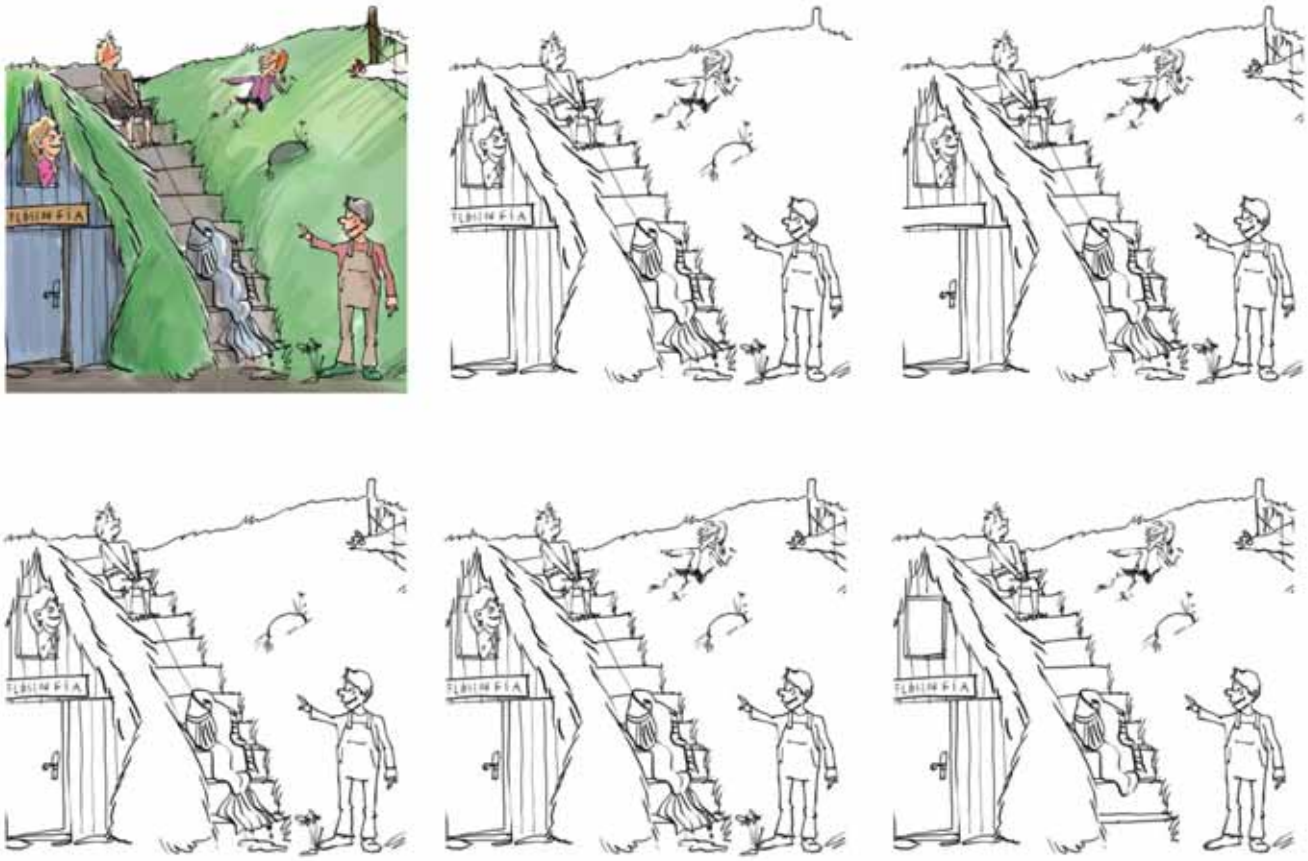

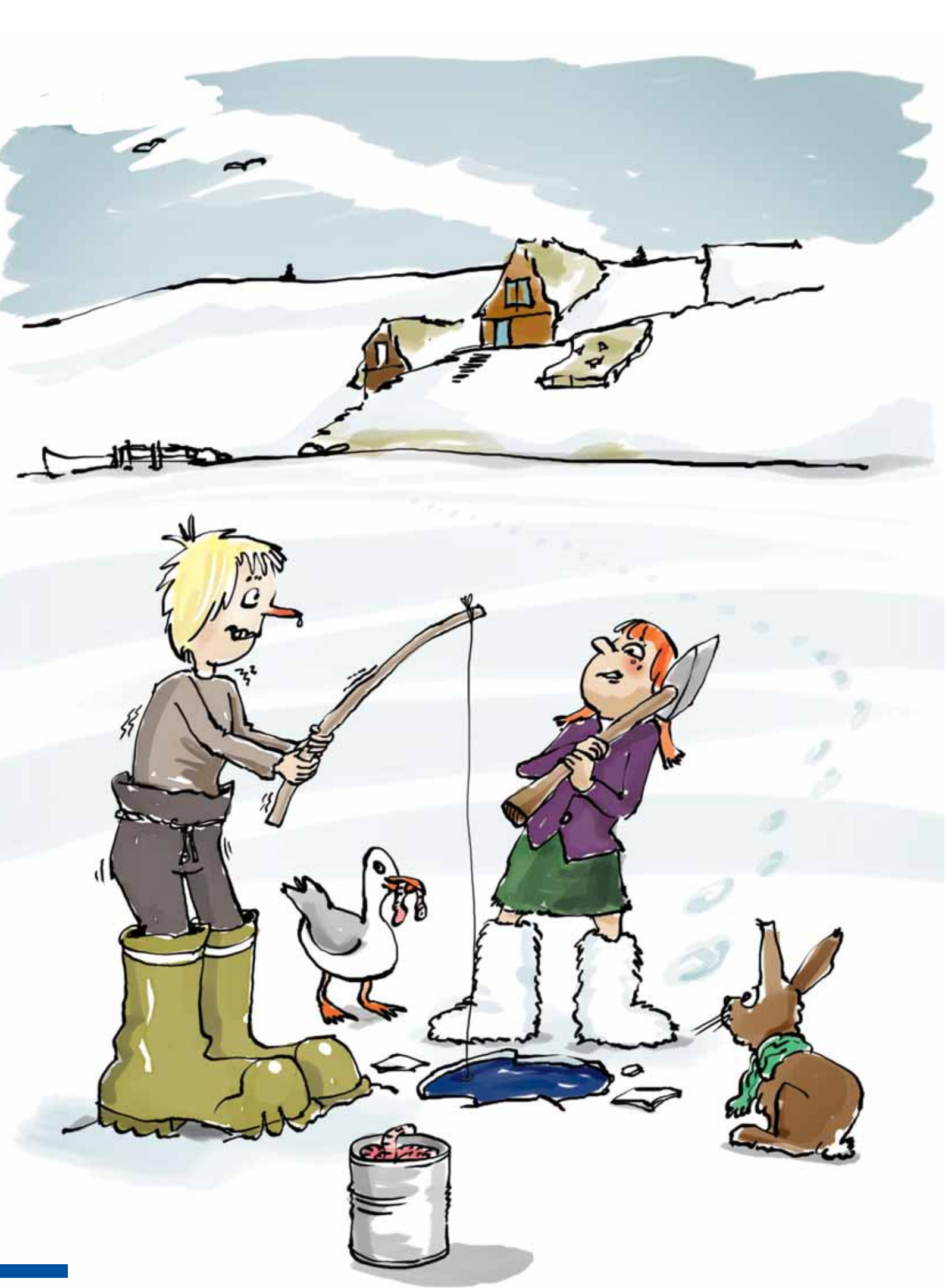

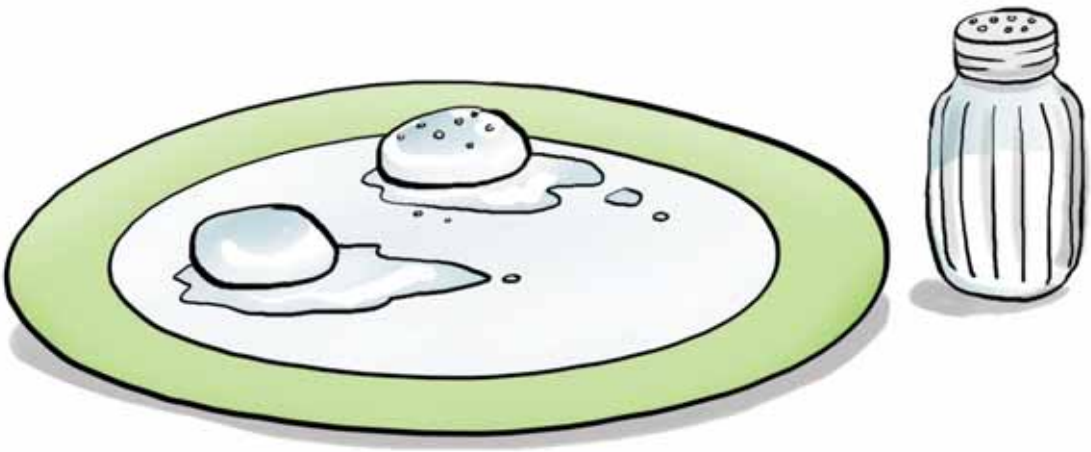

Hvørjar tvær tekningar eru eins?

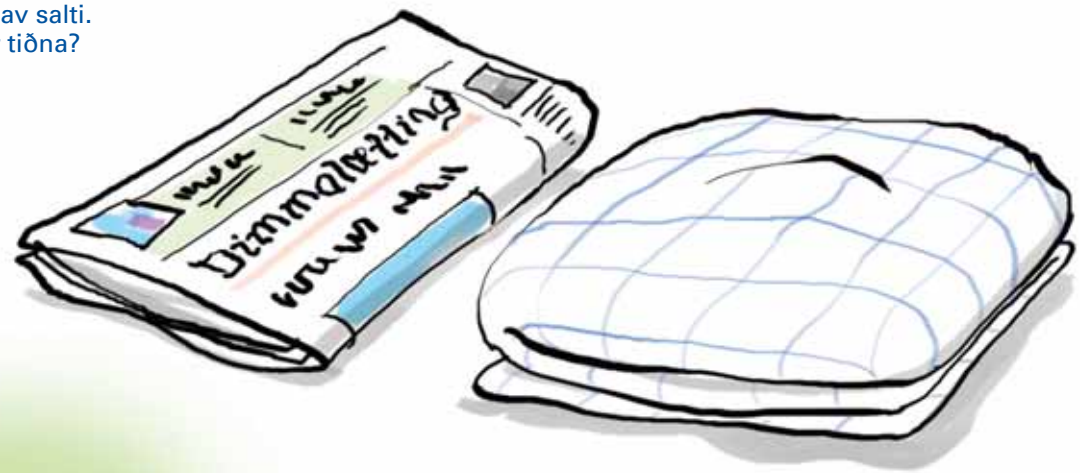

Vit leggja tveir ísterningar á ein talerk.
Á annan stroya vit eitt sindur av salti.
Er munur á, hvussu leingi teir tiðna?

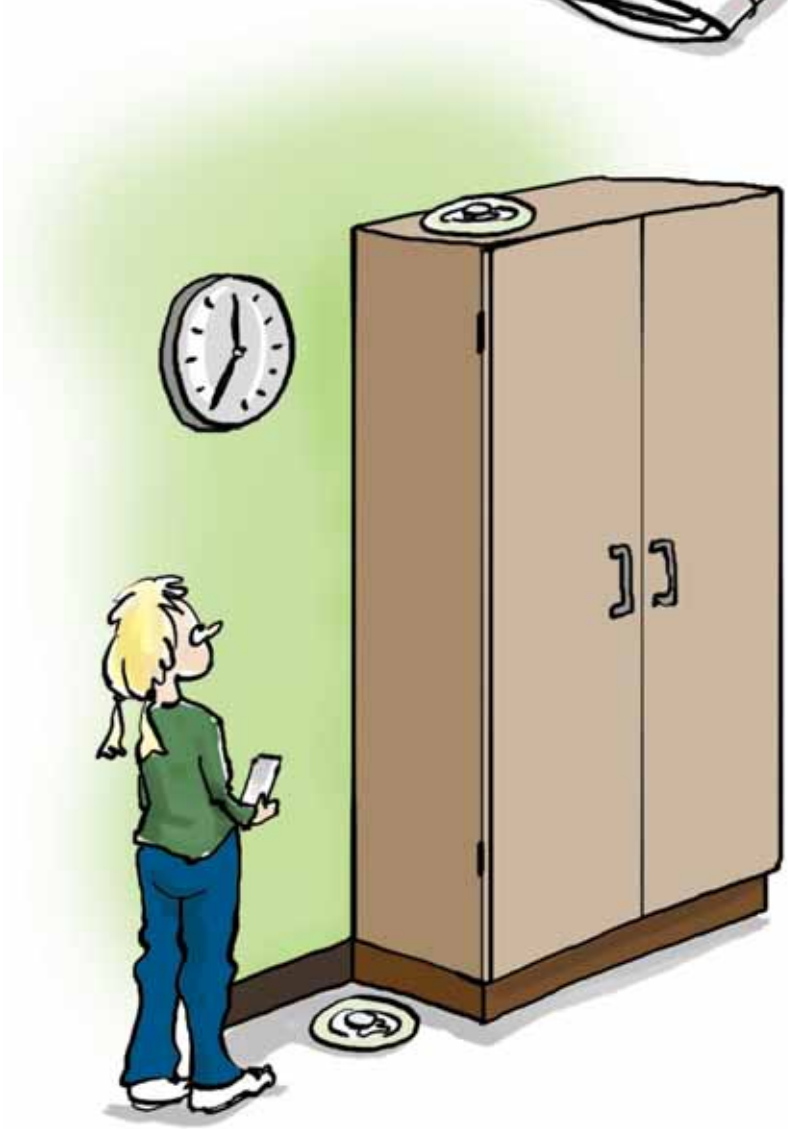

Ein innballaður ísterningur. Tiðnar hann skjótari ella seinni enn teir á talerkinum? Hevur tað nakran týdning, hvat ísterningurin er ballaður inn í?

Tveir ísterningar liggja á hvør sínum talerki. Annar talerkurin stendur á gólvinum, hin stendur uppi á einum skápi. Hvat hendir?

1

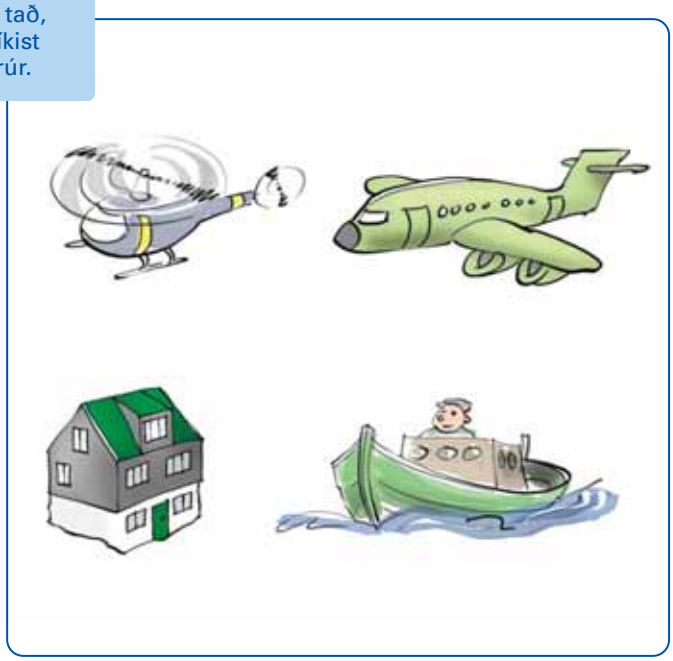

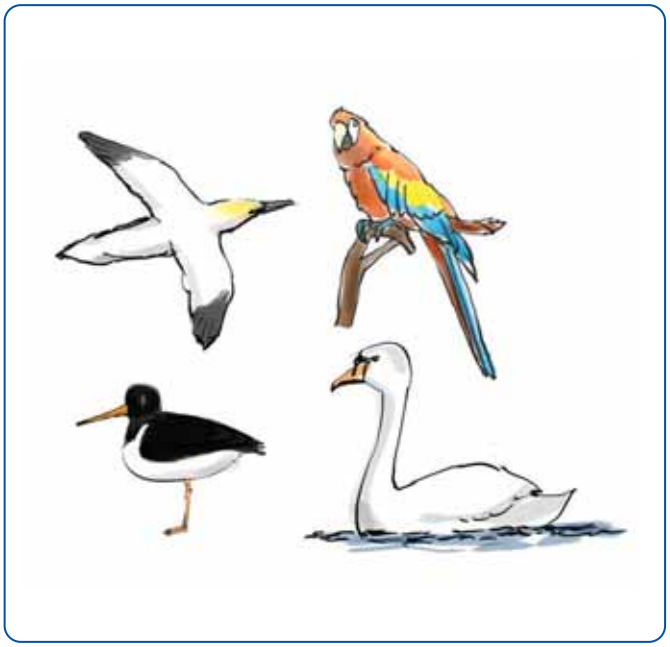

Strika tað, sum líkist burturúr.

2

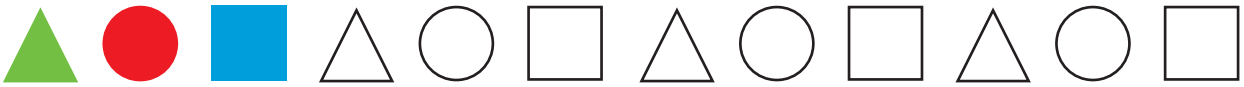

Lita skapini, so mynstrið heldur fram.

3

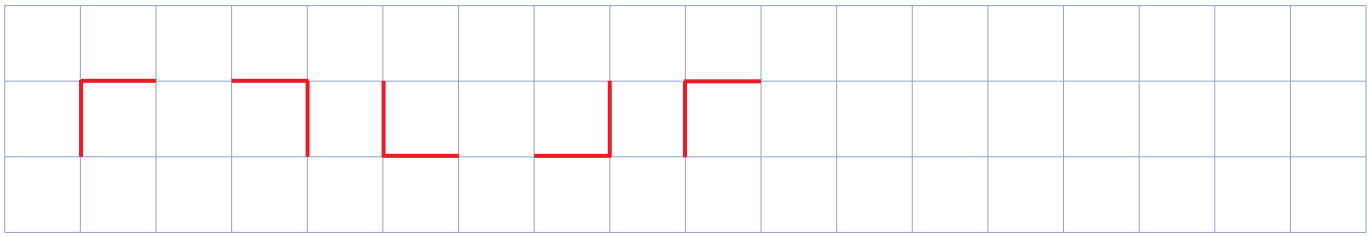

Halt fram við mynstrinum.

4

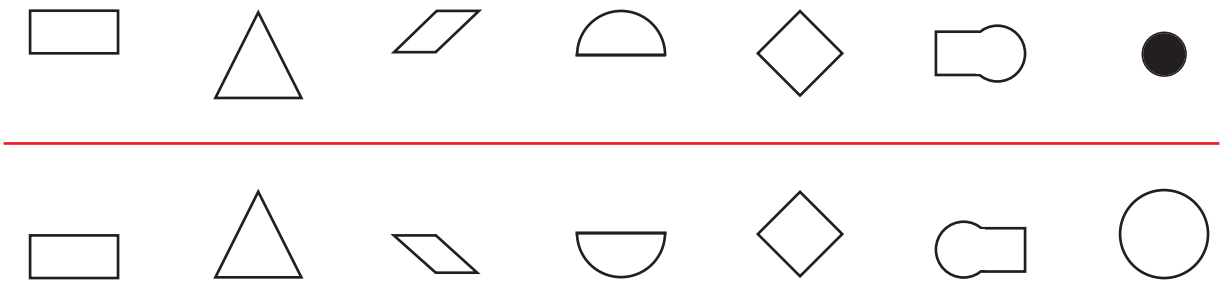

Lita tað skapið niðan fyri linjuna, sum ikki er eins við tað omanfyri.

1

Hvussu nógv eru av hvørjum? Lita í puntarnar.

8				
7				
6				
5				
4				
3				
2				
1				

2

Skriva tølini.

7__ 1__ 4__ 6__ 9__

10__ 3__ 8__ 2__ 5__

1

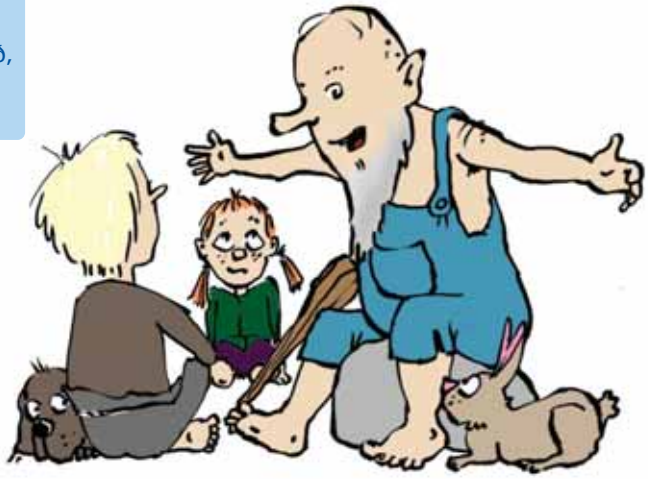

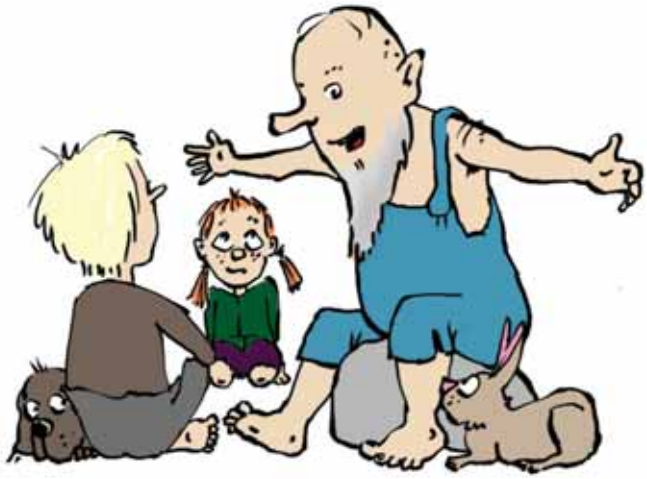

Finn 5 villur. Set kross við, har villurnar eru.

2

Tekna, so tað eru eins nógv skap, sum tølini siga.

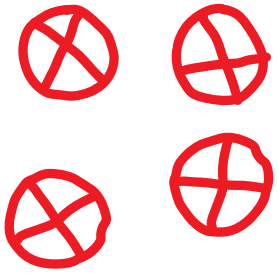

8

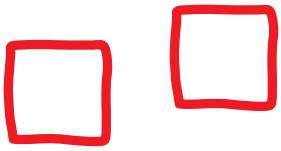

5

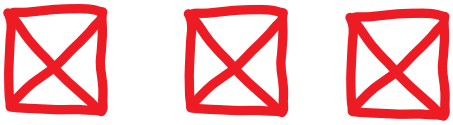

6

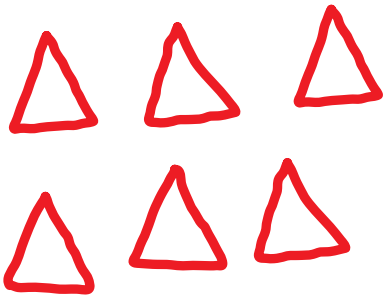

10

3

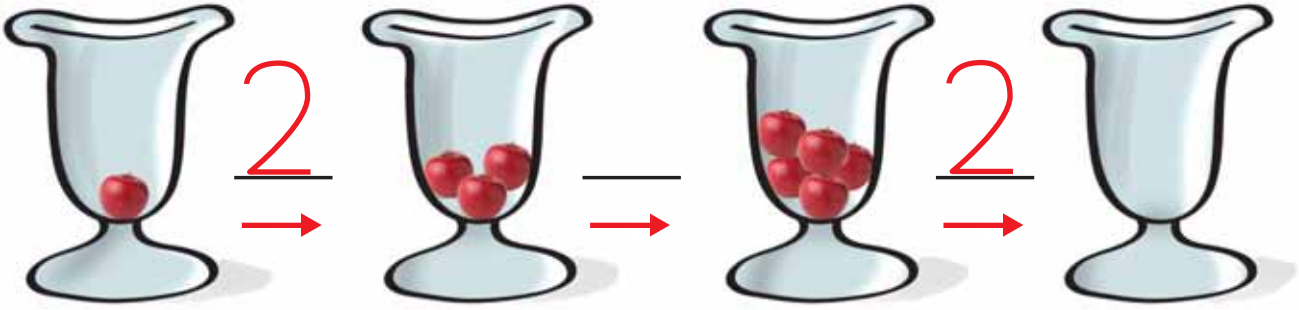

Skriva tal og tekna súrepli.

1

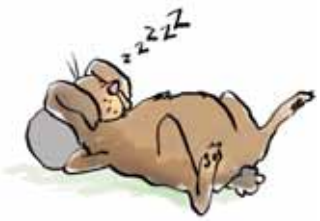

Lita tølini talgild.

0 8 1

6 3 2

2

Hvussu nógv vísa báðir terningarnir?

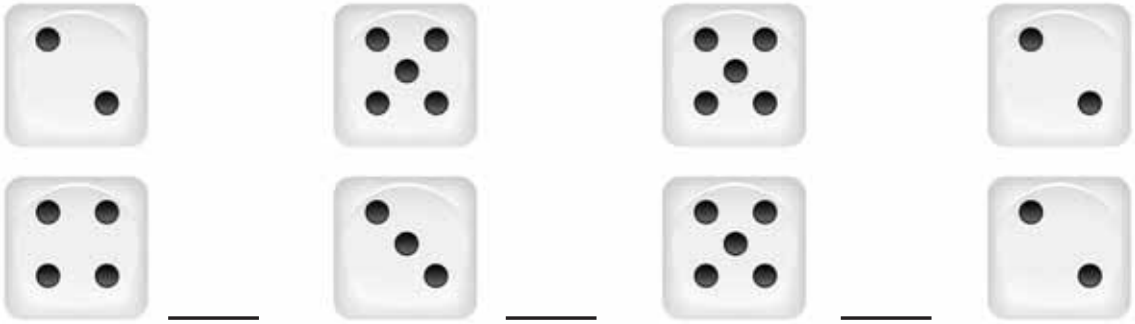

_____ _____ _____ _____

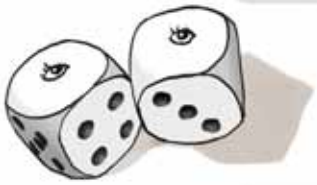

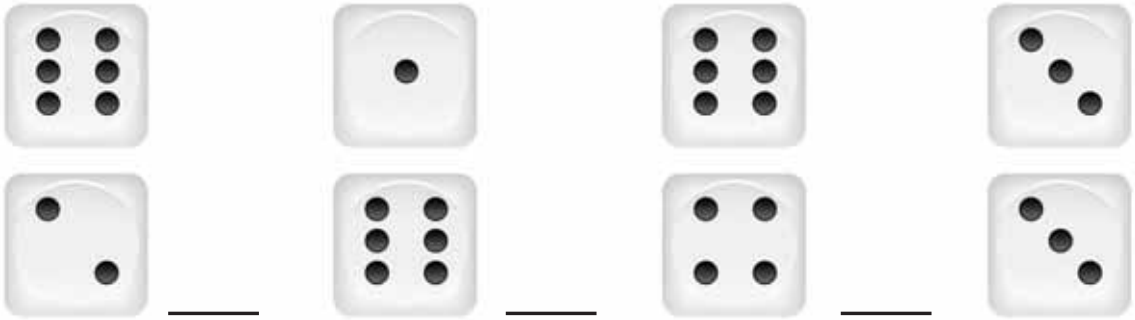

_____ _____ _____ _____

3

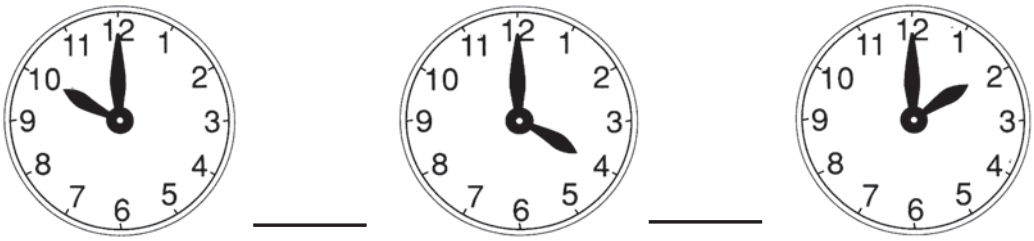

Hvussu nógv er klokkan?

_____ _____ _____

1

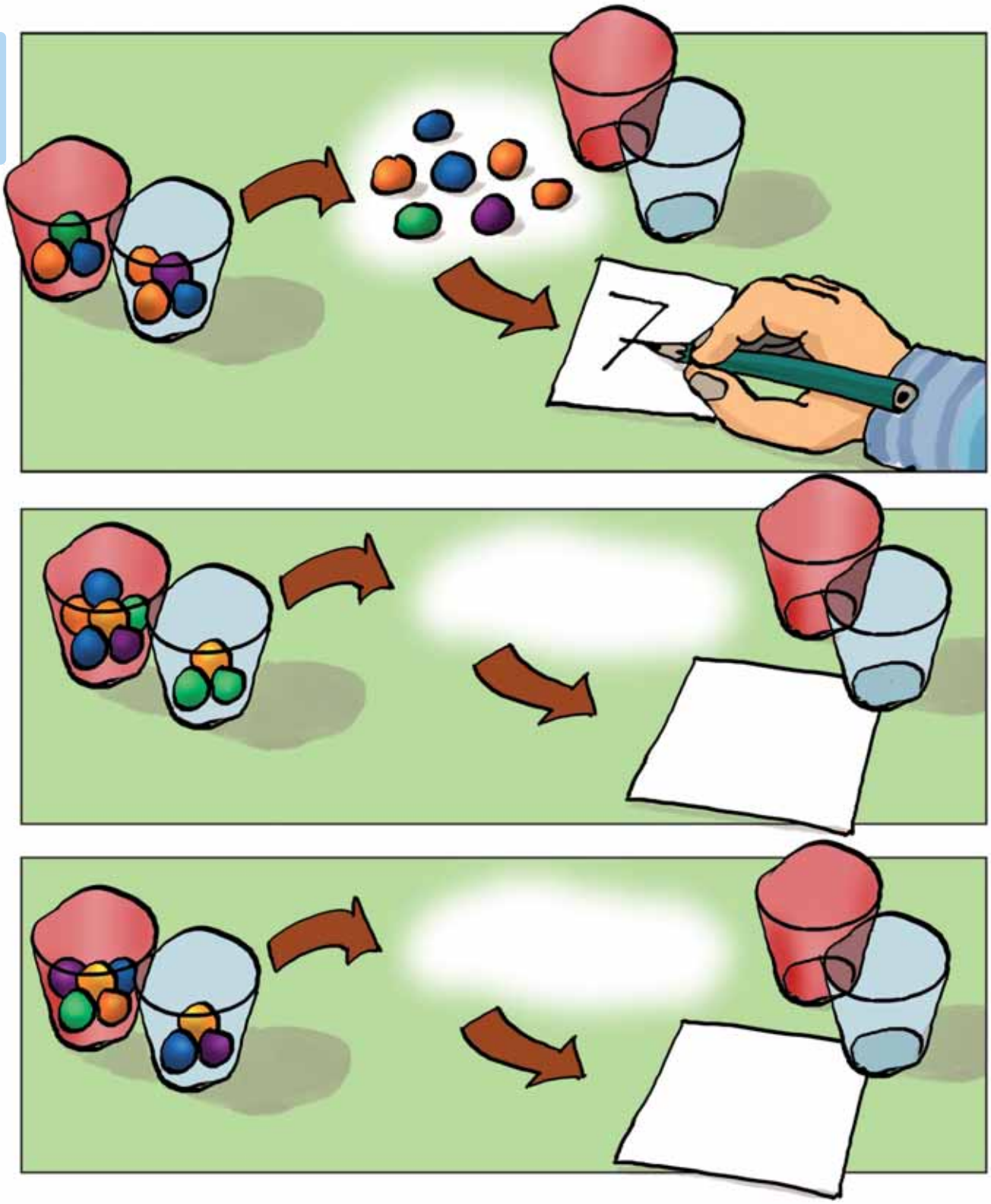

Hvussu nógvar kúlur eru til samans?

2

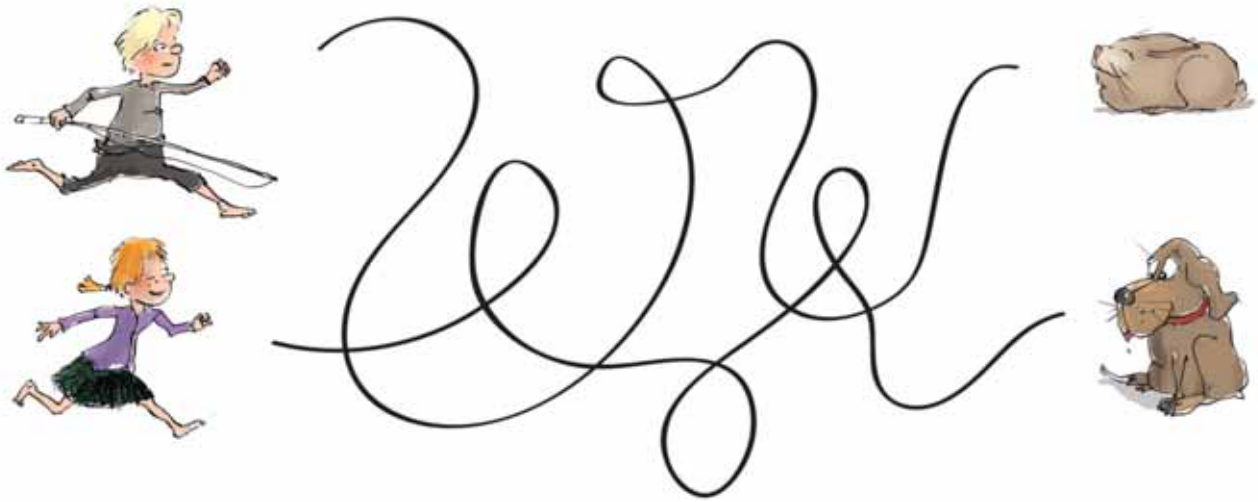

Hvagar fara fryntarnir?

1

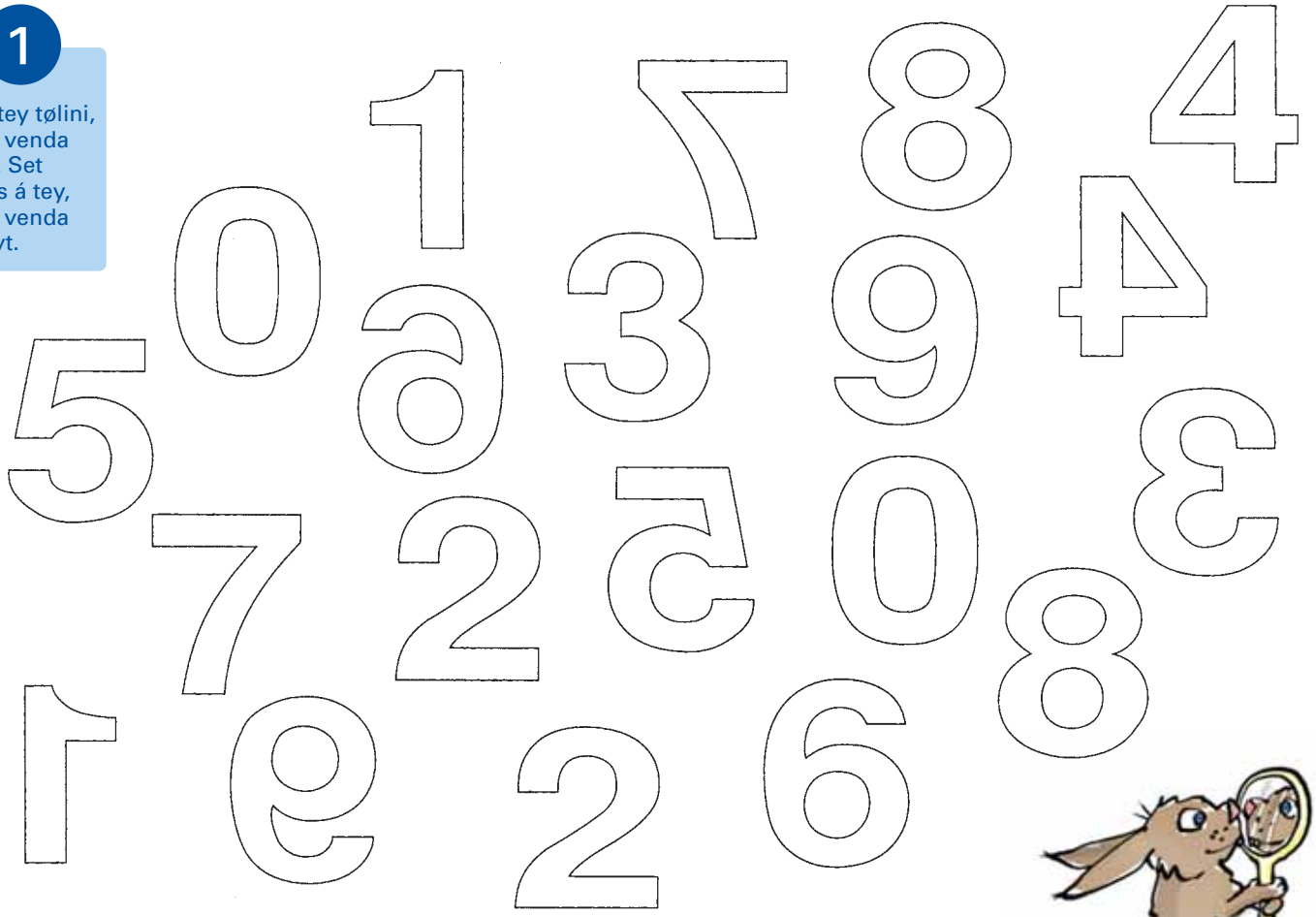

Lita tey tølini, sum venda rætt. Set kross á tey, sum venda skeivt.

2

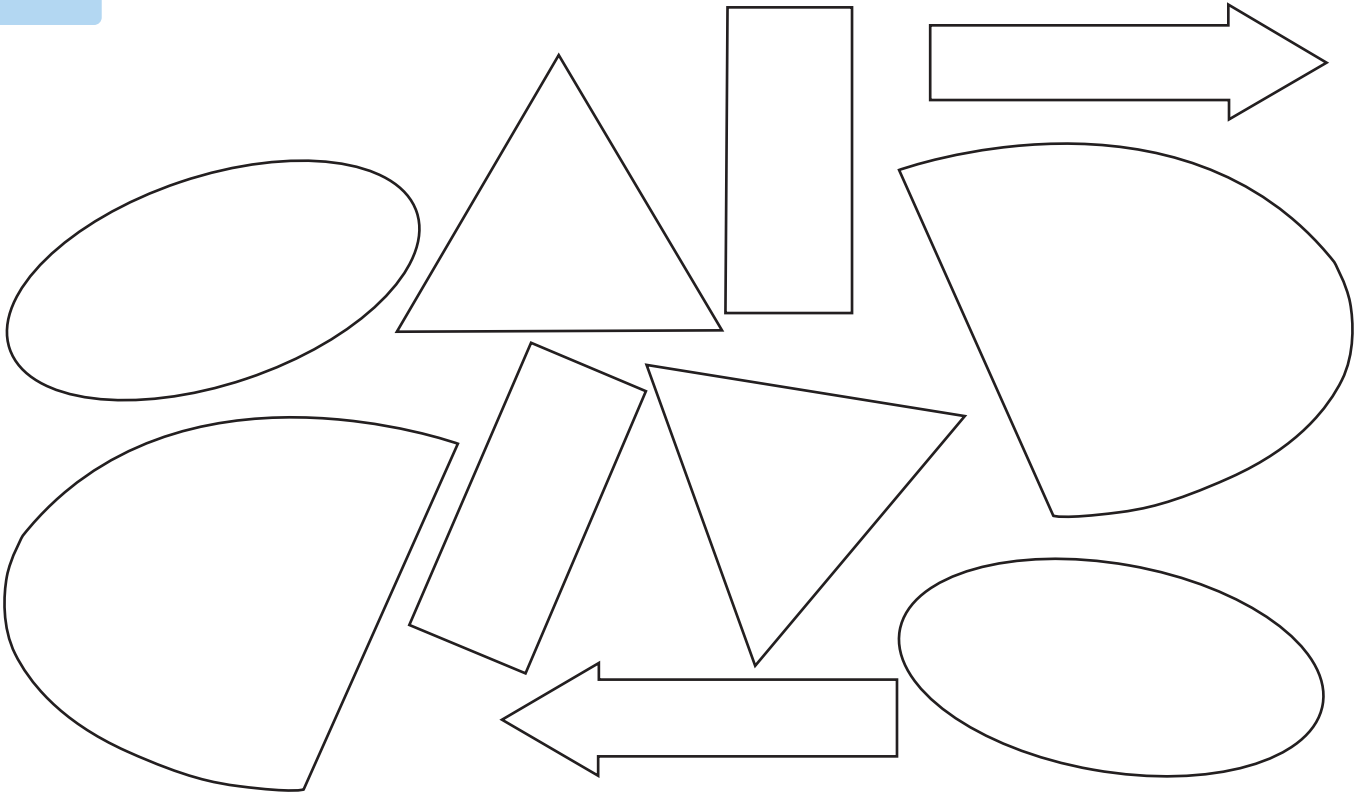

Lita eins skap við sama liti.

1

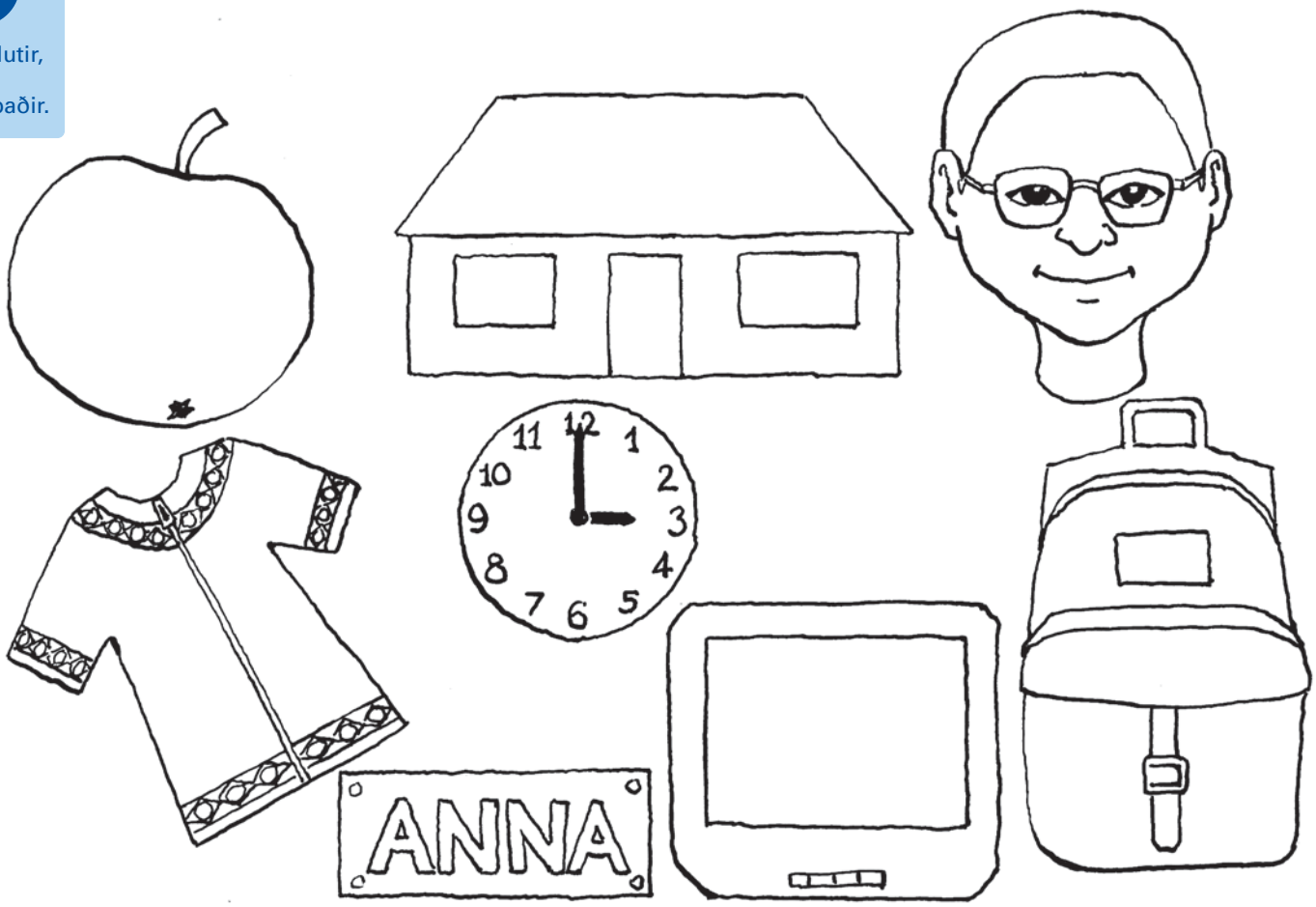

Lita teir lutir, sum eru samskapaðir.

2

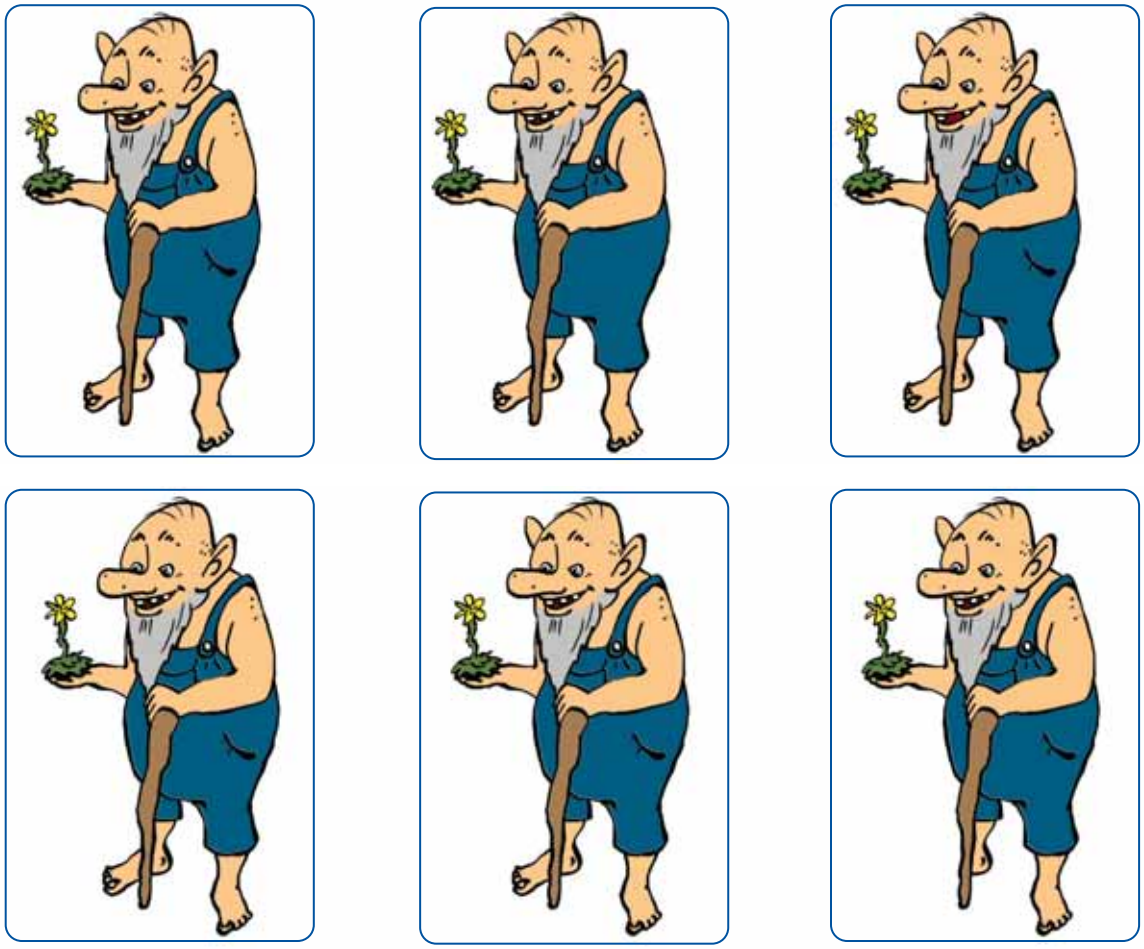

Set merki á tær báðar tekningar, sum eru eins.

1

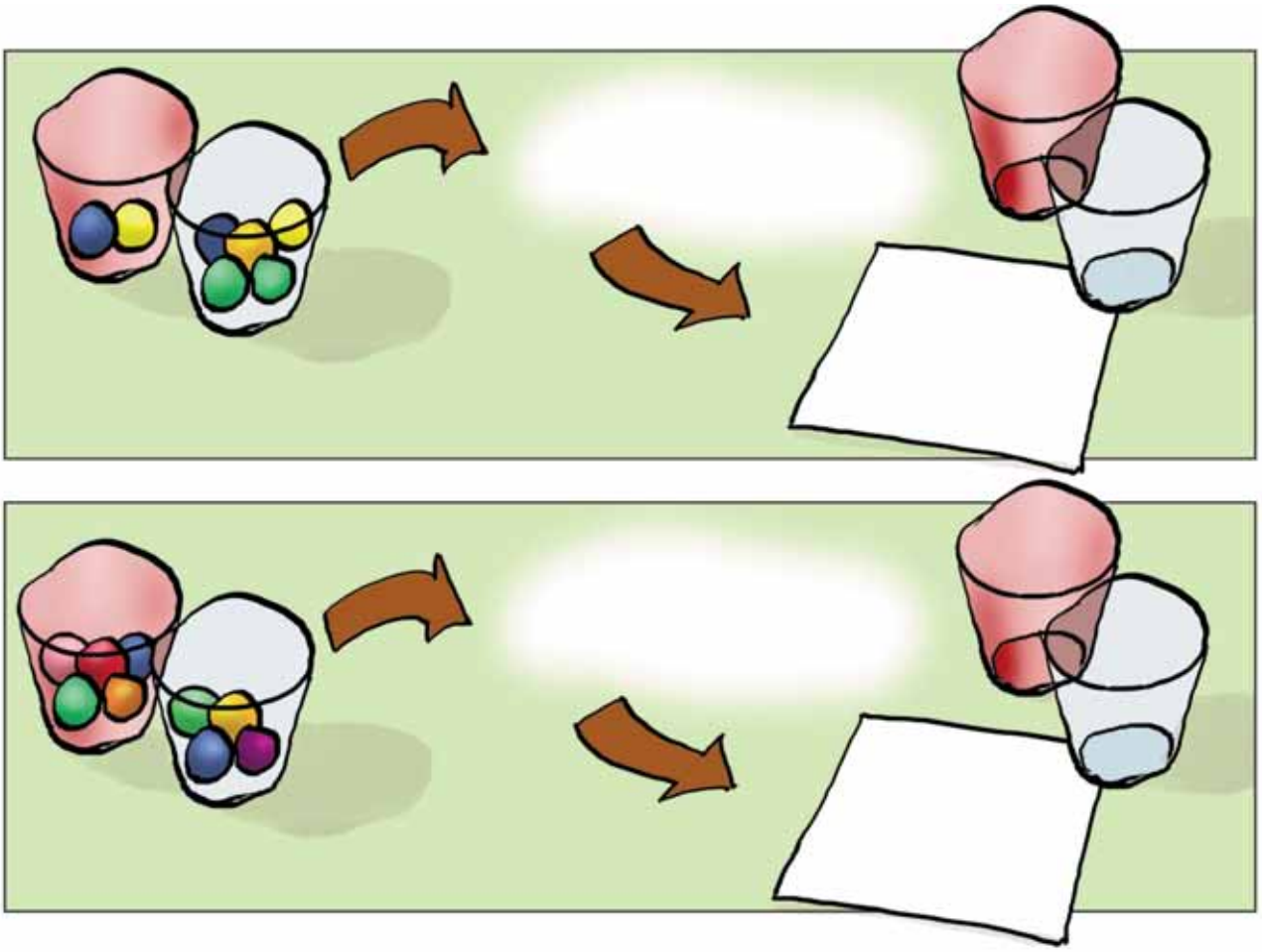

Hvussu nógvar kúlur eru til samans?

2

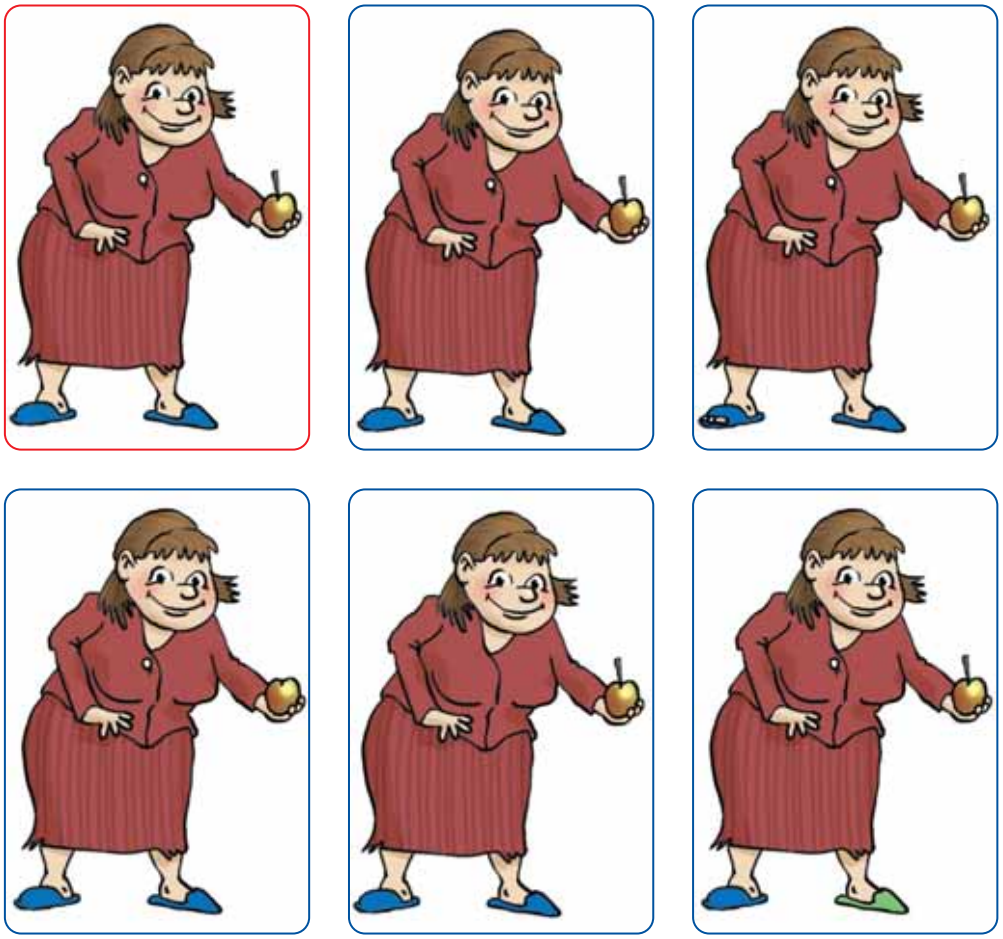

Finn eina villu á hvørjari tekning við bláari rammu. Set kross við villuna

Krákan

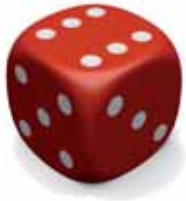

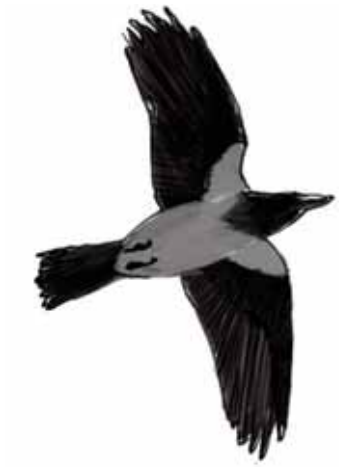

1 leikari

1 spæl

1	2	3	4	5	6

2 spæl

1	2	3	4	5	6

Starin

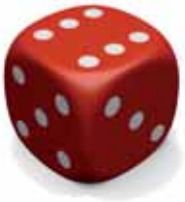

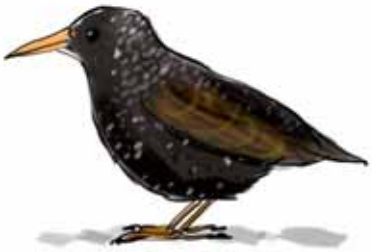

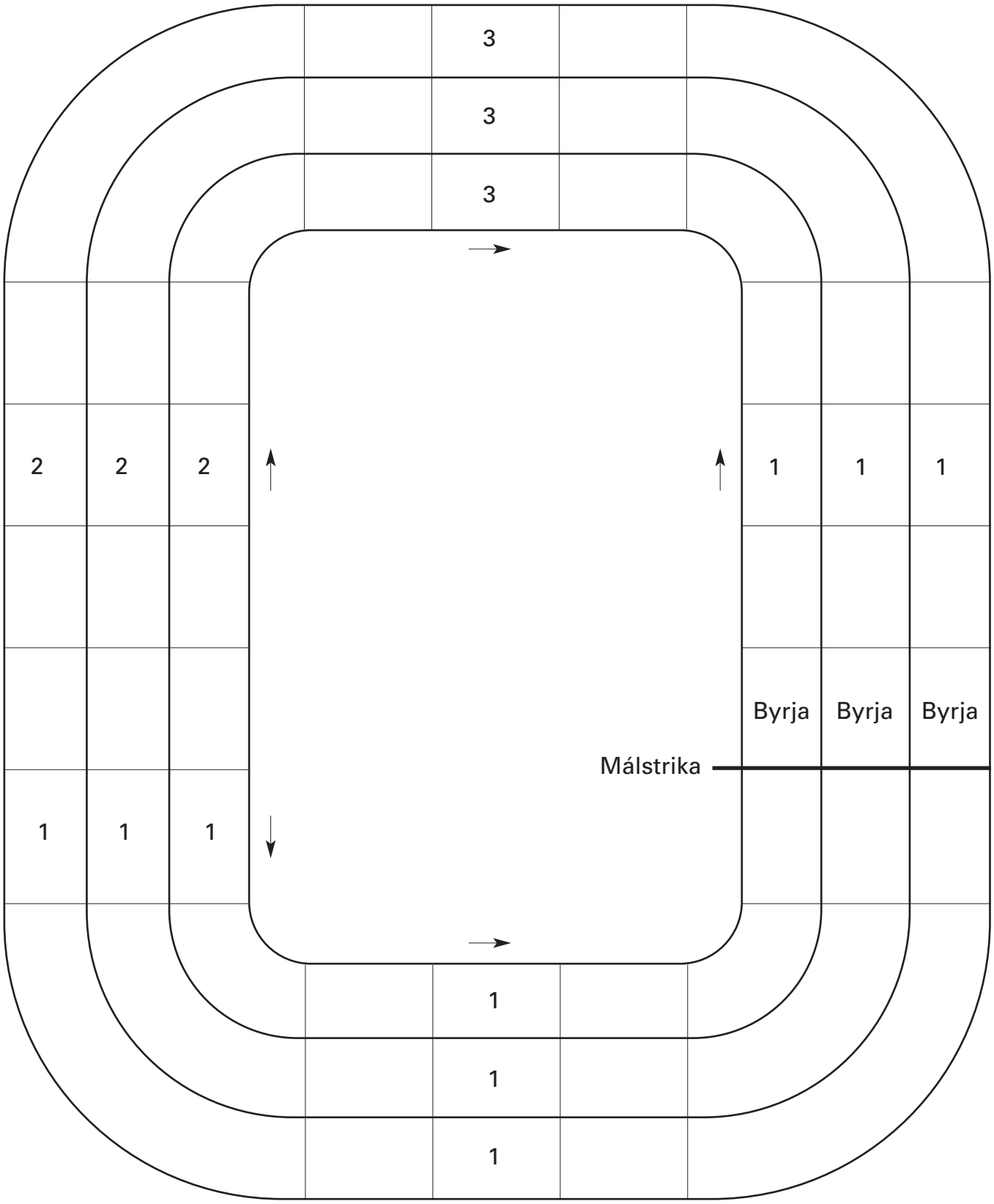

3 leikarar
1 terningur
3 litblýantar

1

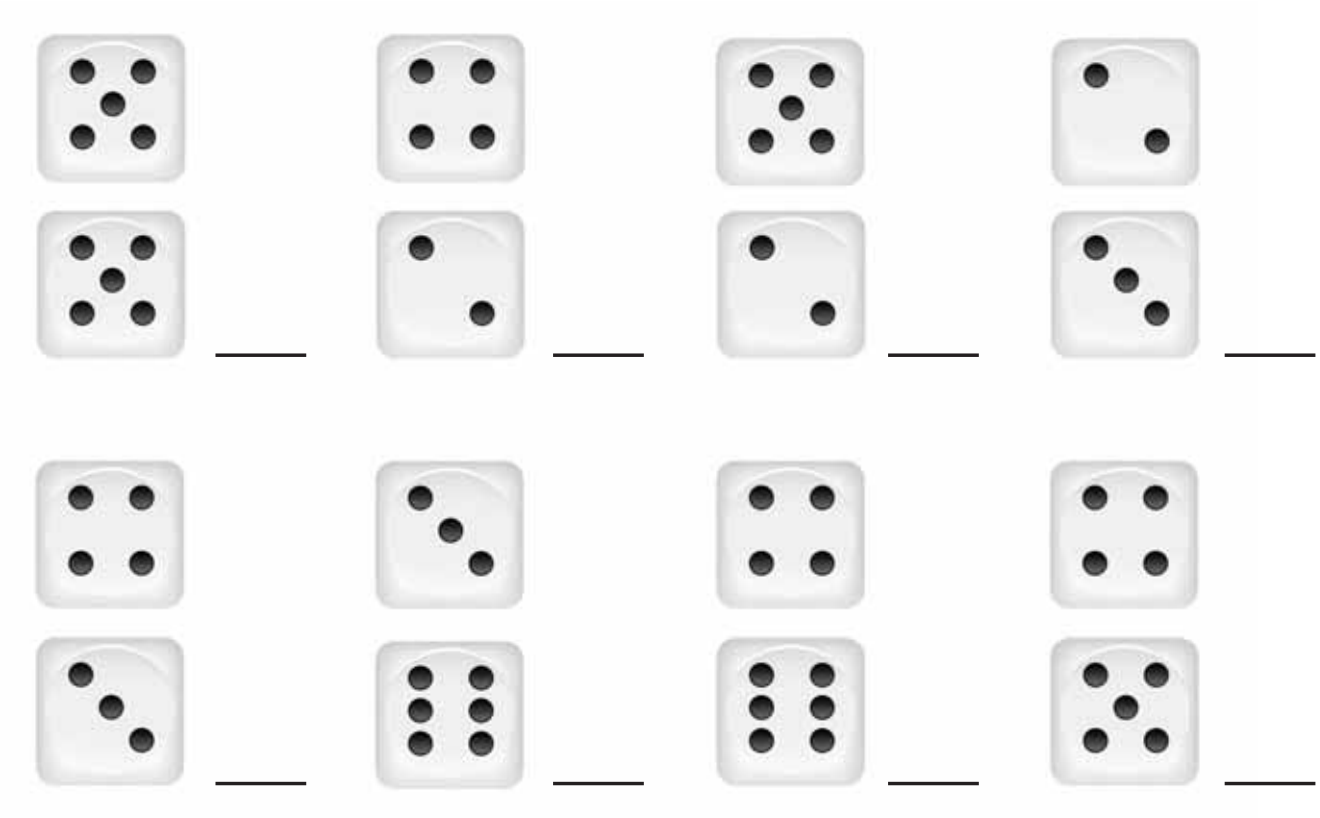

Hvussu nógv vísa báðir terningarnir til samans?

2

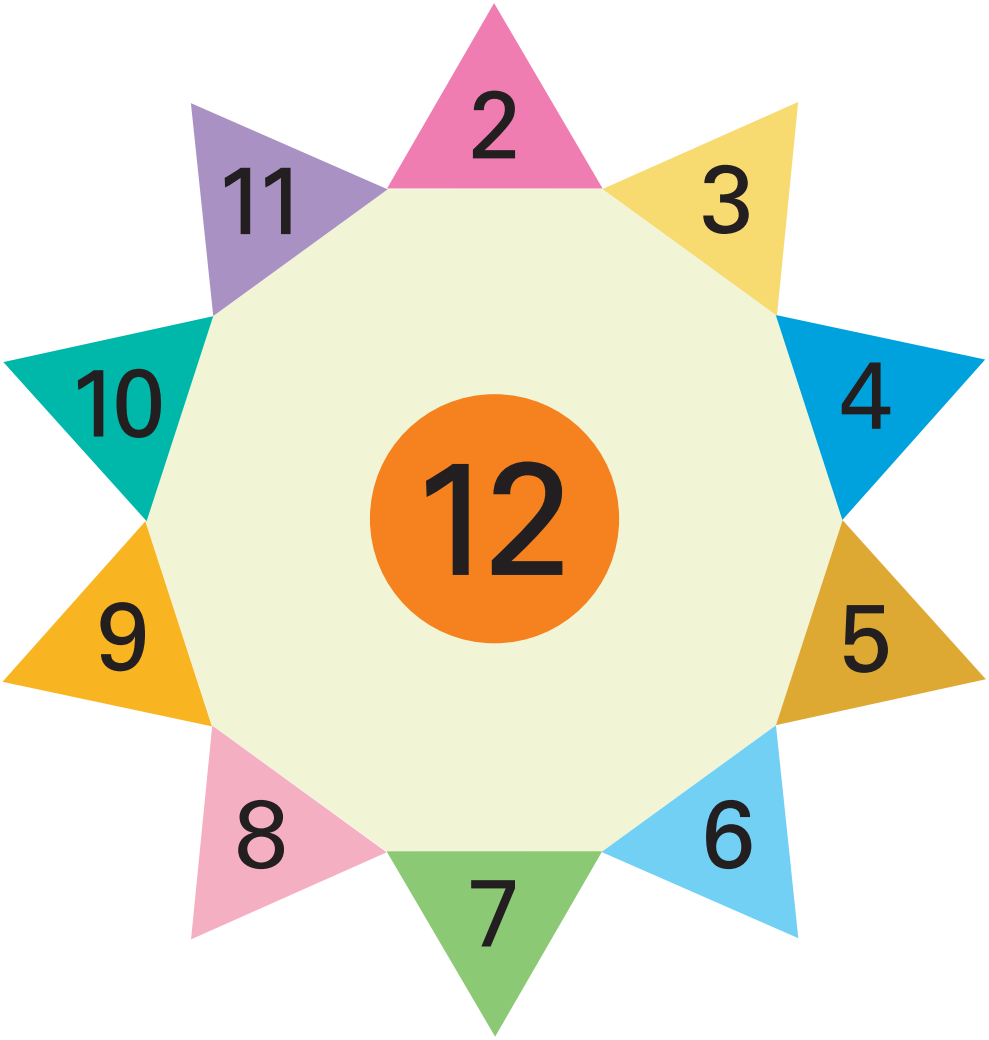

Stjørnuspælið.

1

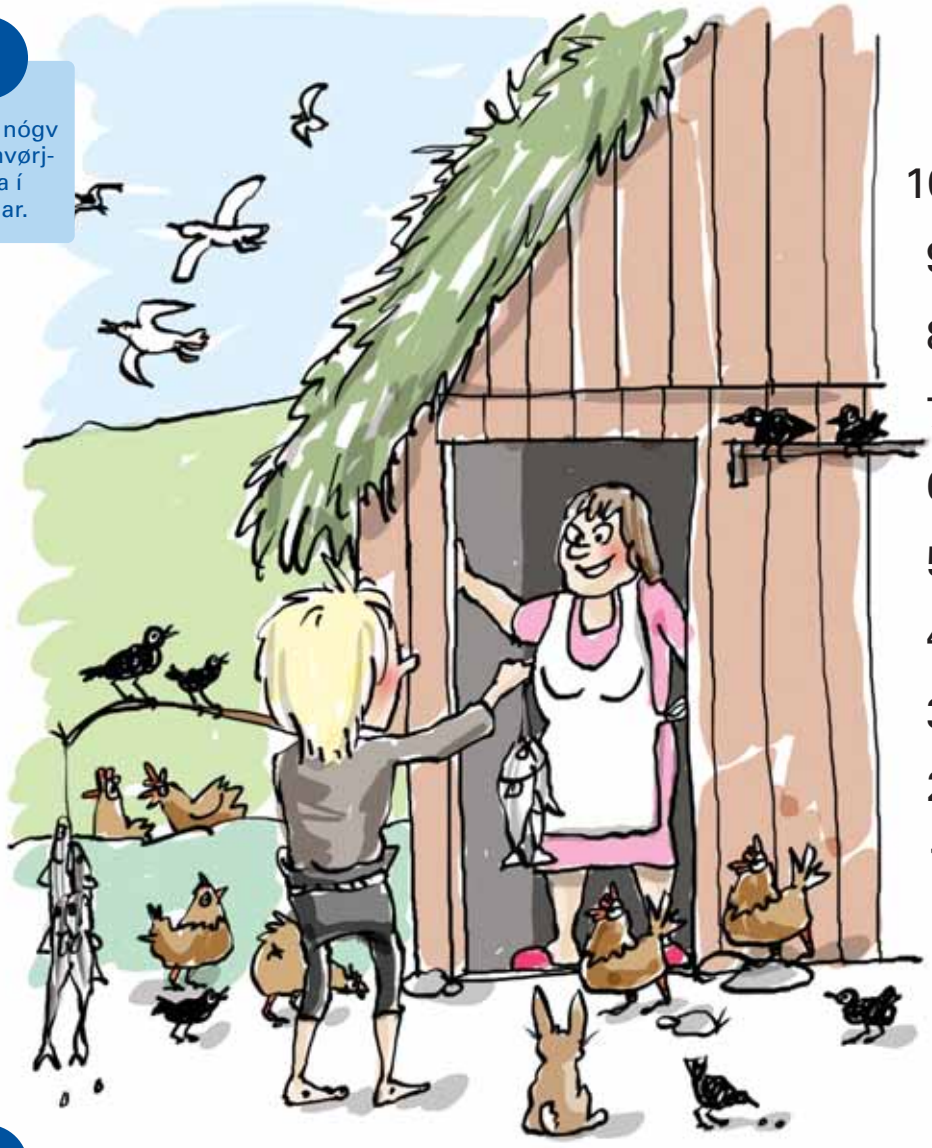

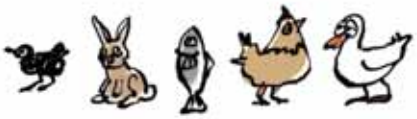

Hvussu nógv eru av hvørjum? Lita í puntarnar.

10					
9					
8					
7					
6					
5					
4					
3					
2					
1					

2

Hvussu nógvar seiðir hevur Flóvin fingið?

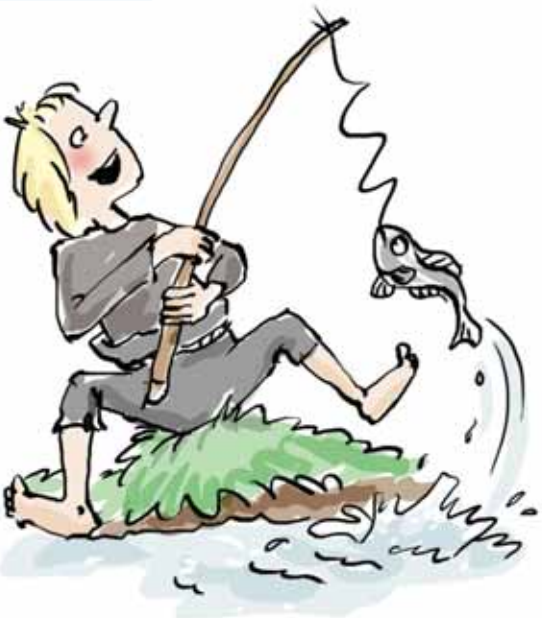

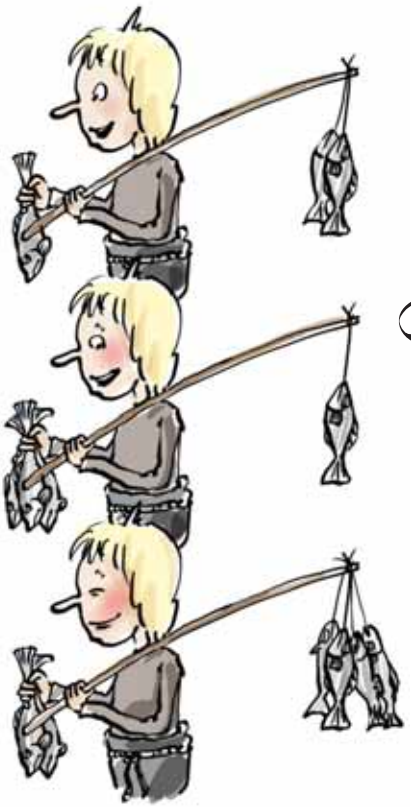

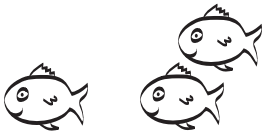

1 + 2 = ___

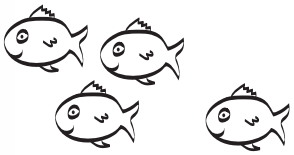

3 + 1 = ___

___ + ___ = ___

1

Set speglið á linjuna. Tekna so spegils-myndina hinumegin linjuna.

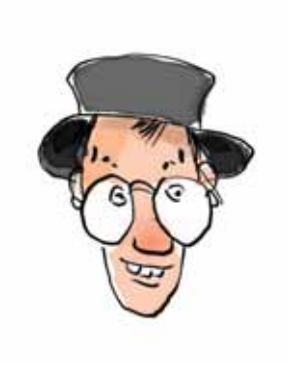

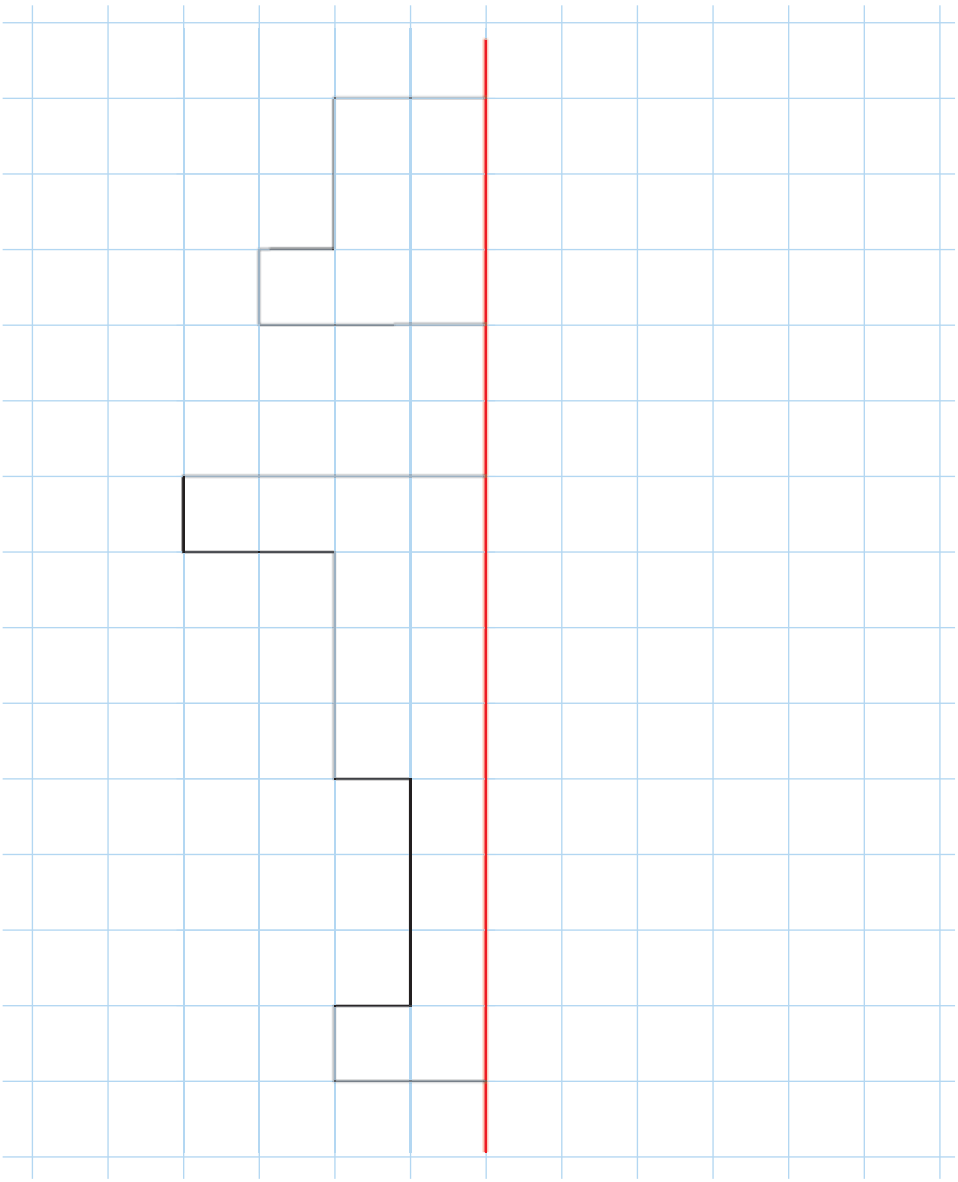

2

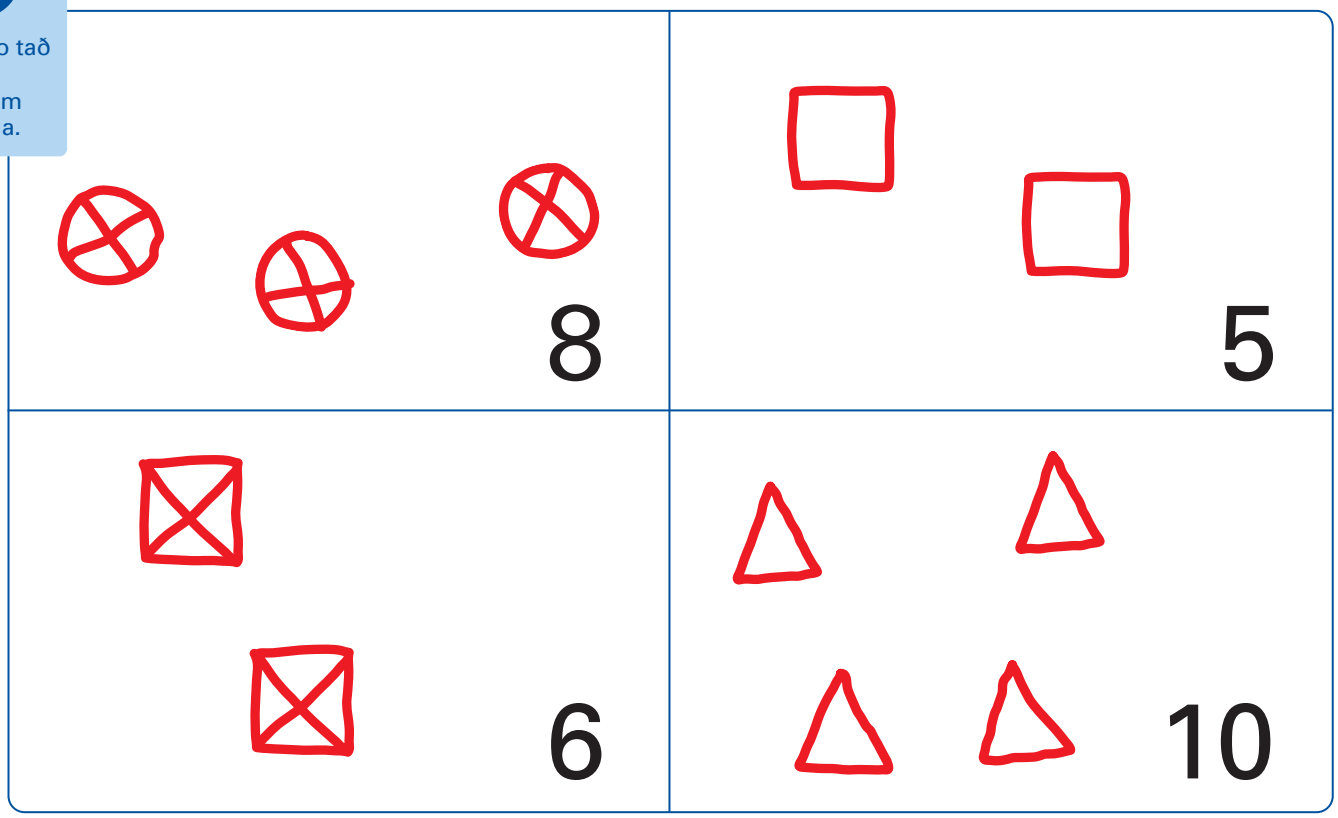

Tekna, so tað eru eins nógv, sum tølini siga.

1

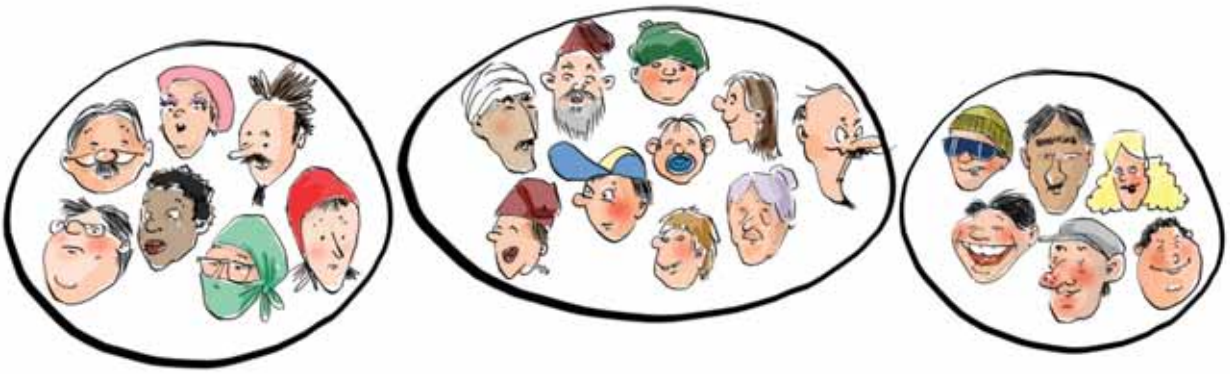

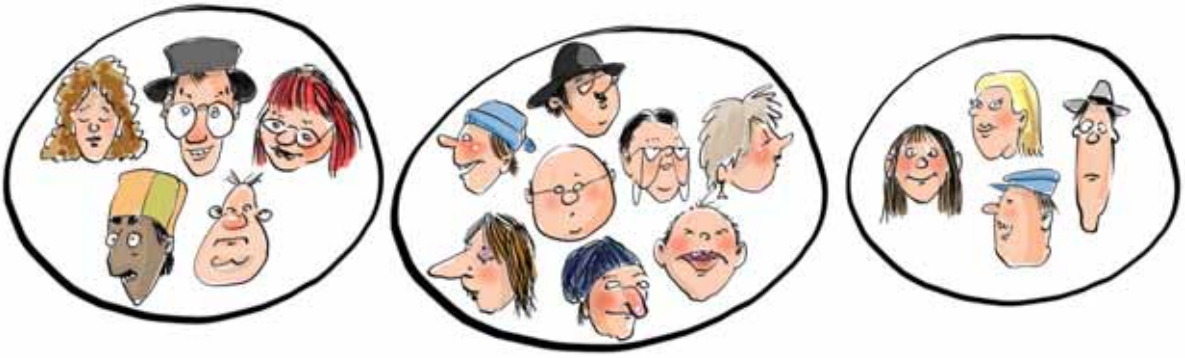

Tekna strikur til tey røttu tølini.

0	1	2	3	4	5

6	7	8	9	10

2

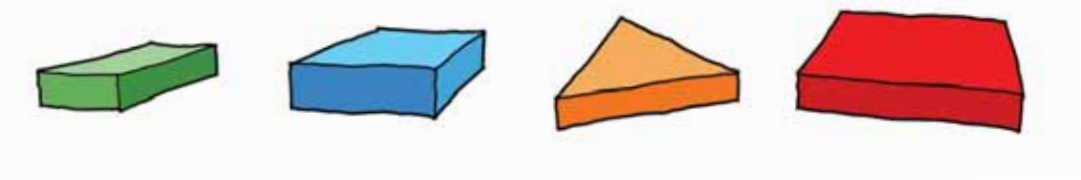

Hvat skap er øðrvísi?

3

Tekna skap, so tað eru eins nógv, sum tølini siga.

5

0

9

7

1

Skriva grannatølini.

0 1 2 3 4 5 6 7 8 9 10

___ 4 ___	___ 6 ___	___ 9 ___
___ 7 ___	___ 3 ___	___ 5 ___

2

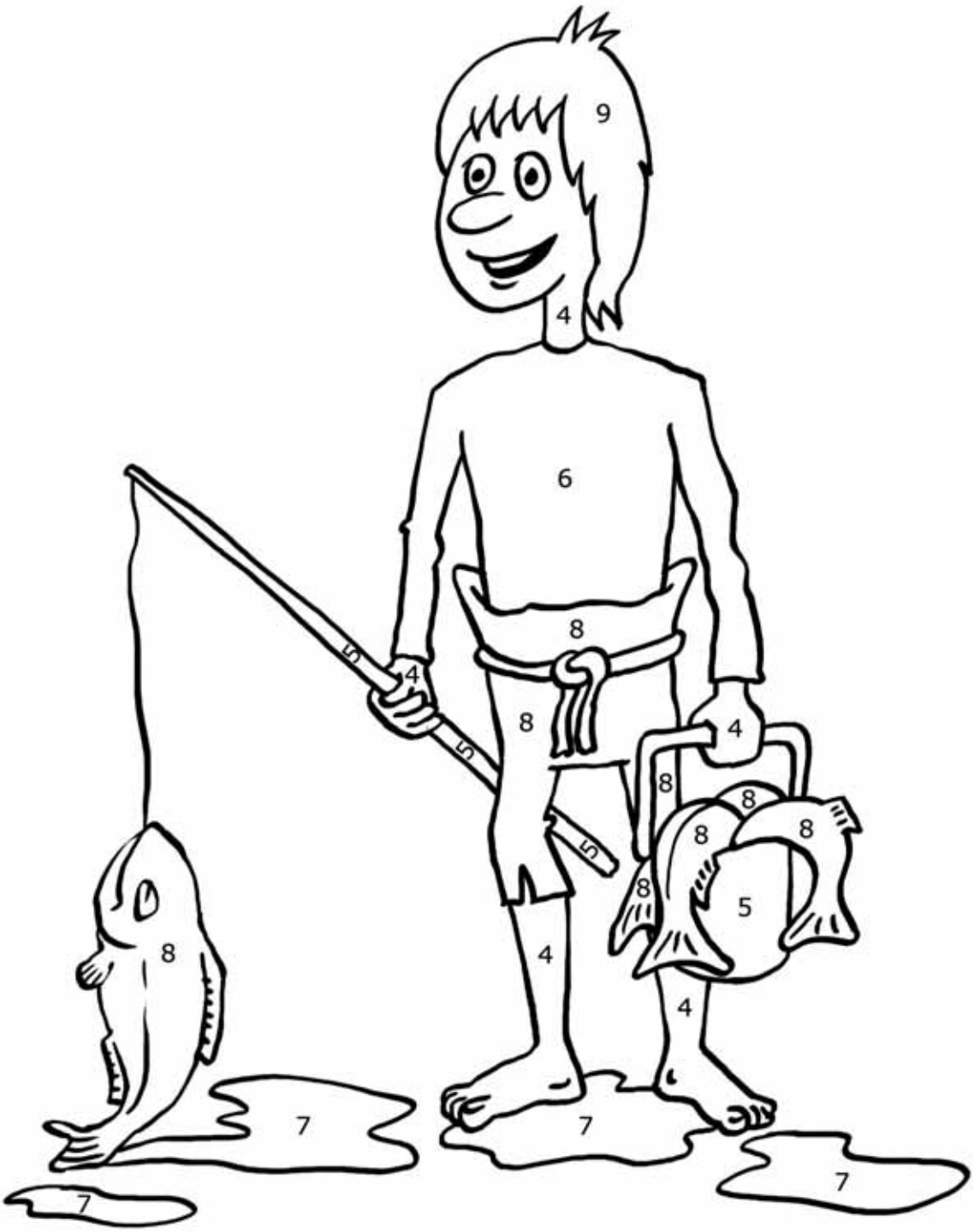

Lita við teimum røttu litunum.

1

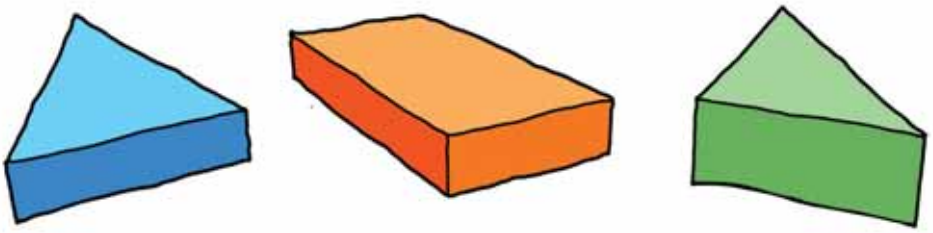

Hvat skap er øðrvísi?

2

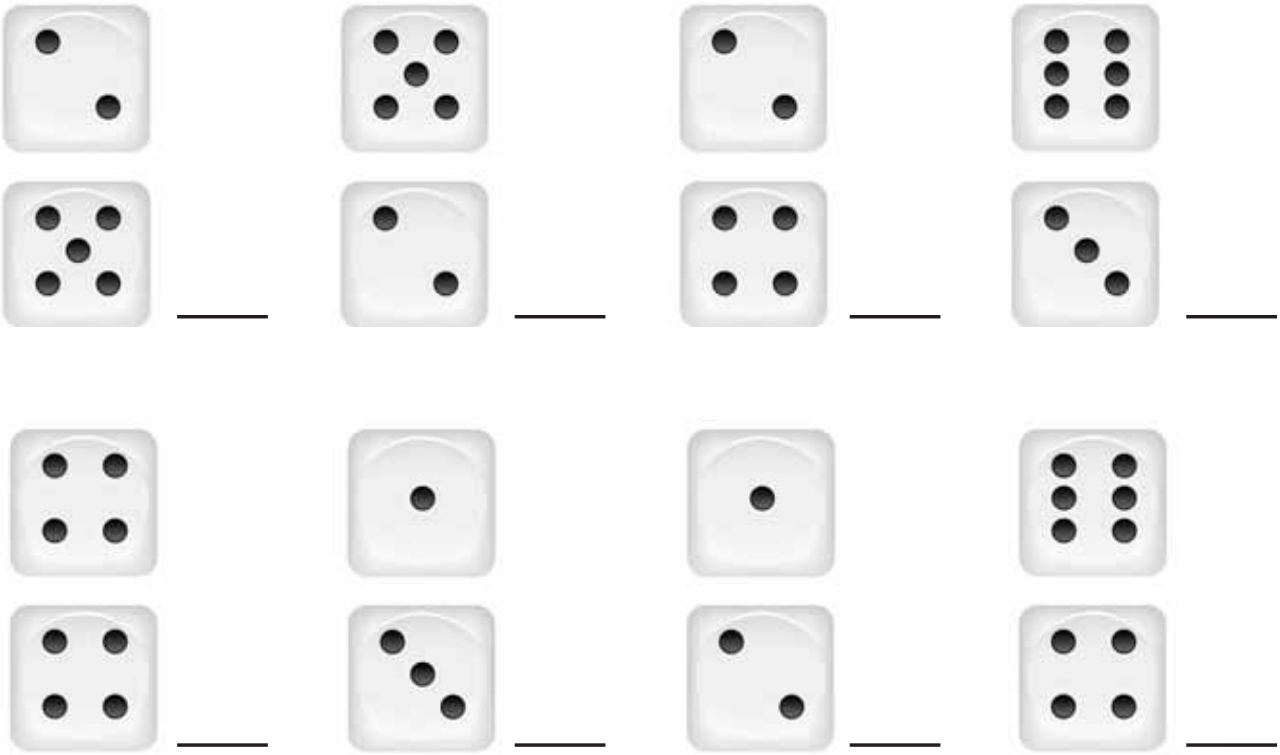

Hvussu nógv vísa báðir terningarnir til samans?

3

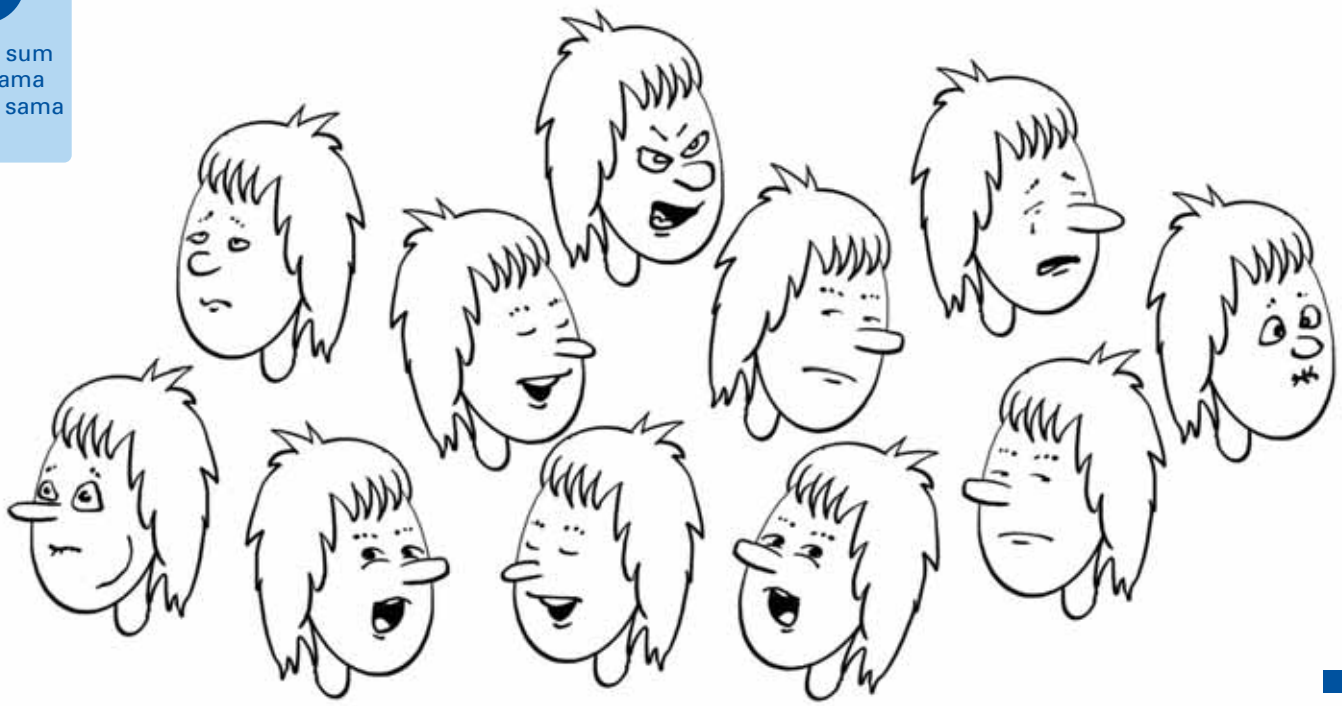

Lita teir, sum venda sama veg, við sama liti.

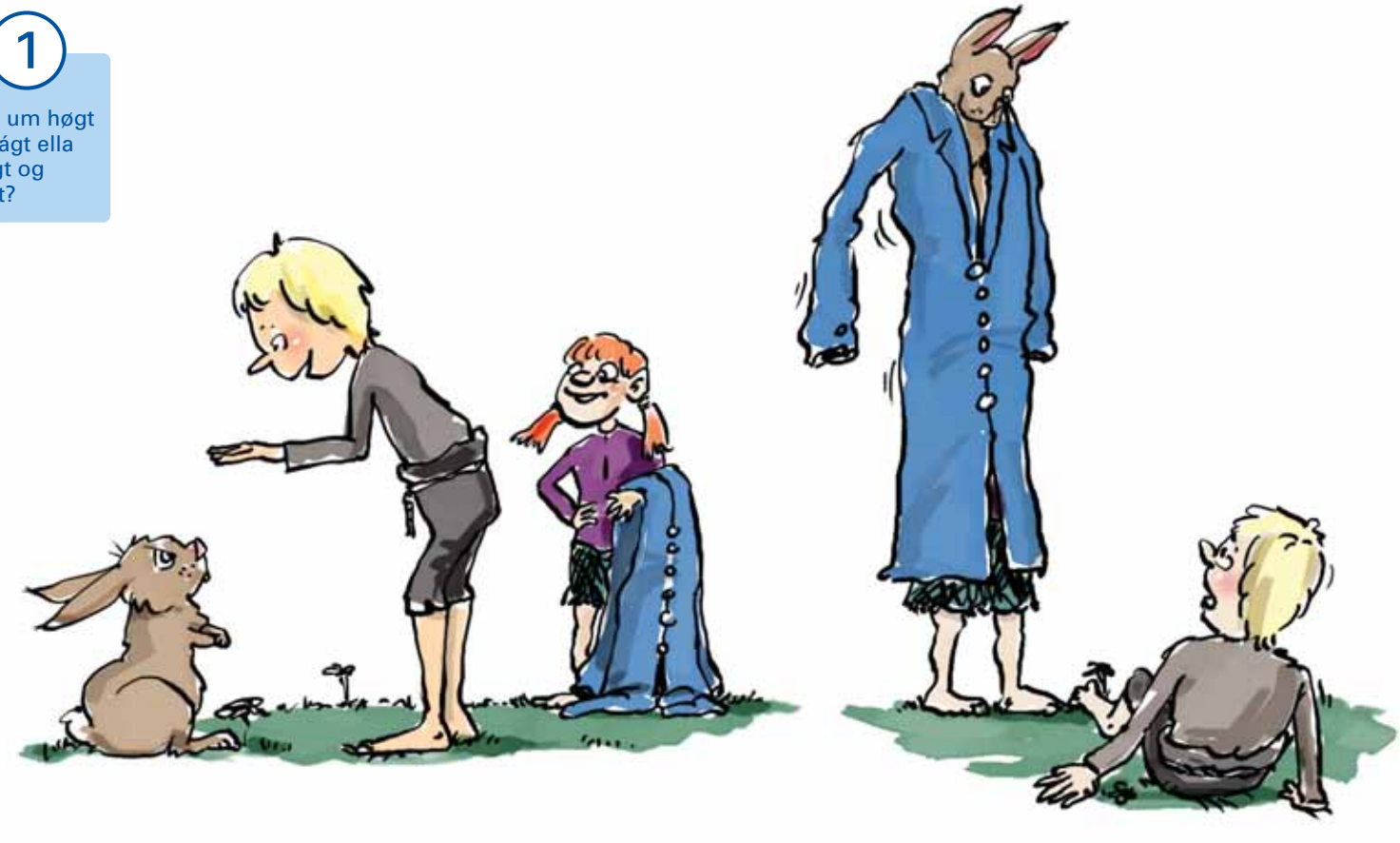

1

Prát um høgt og lágt ella langt og stutt?

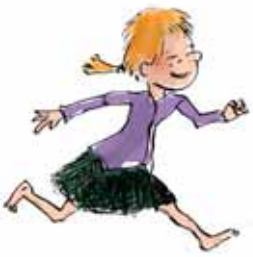

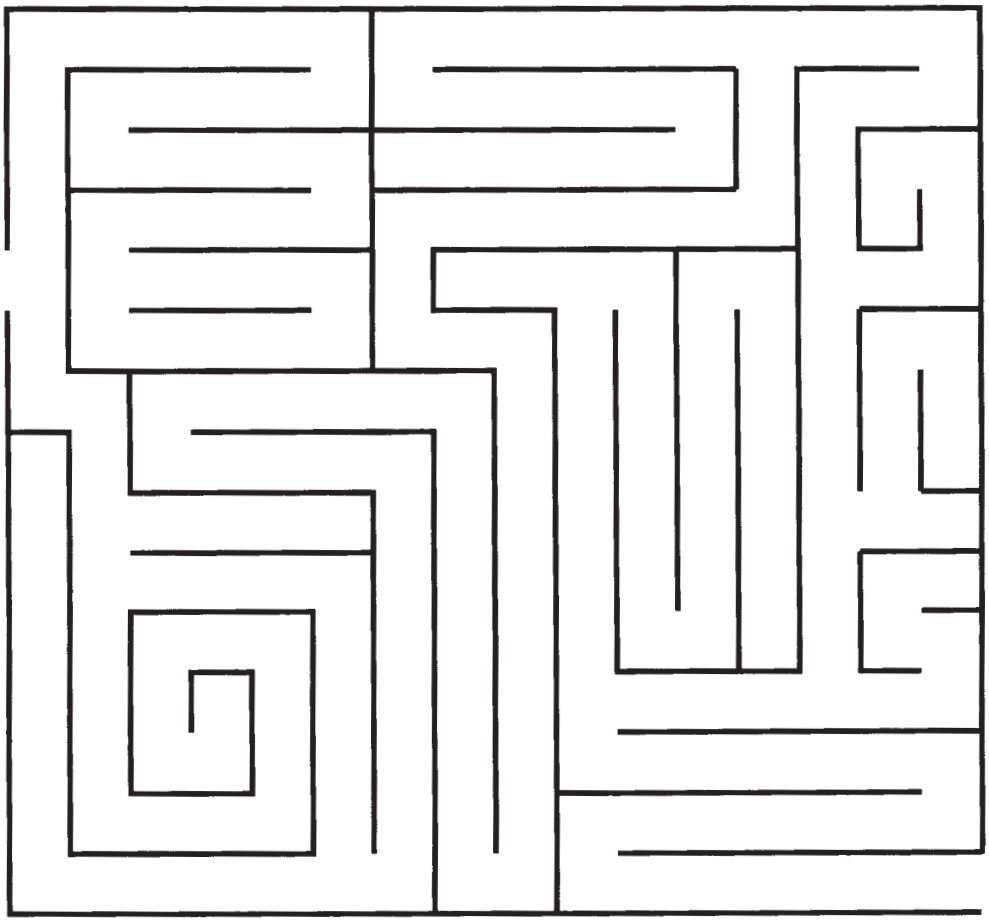

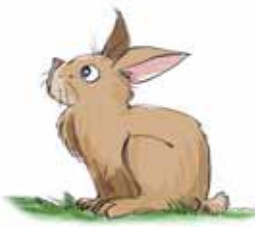

2

Hjálp Fríðu at finna Kaninu.

1

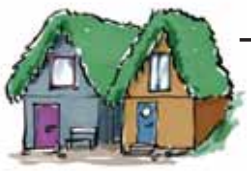

Skriva grannatølini.

___	8	___	___	6	___	___	1	___
___	7	___	___	2	___	___	5	___

2

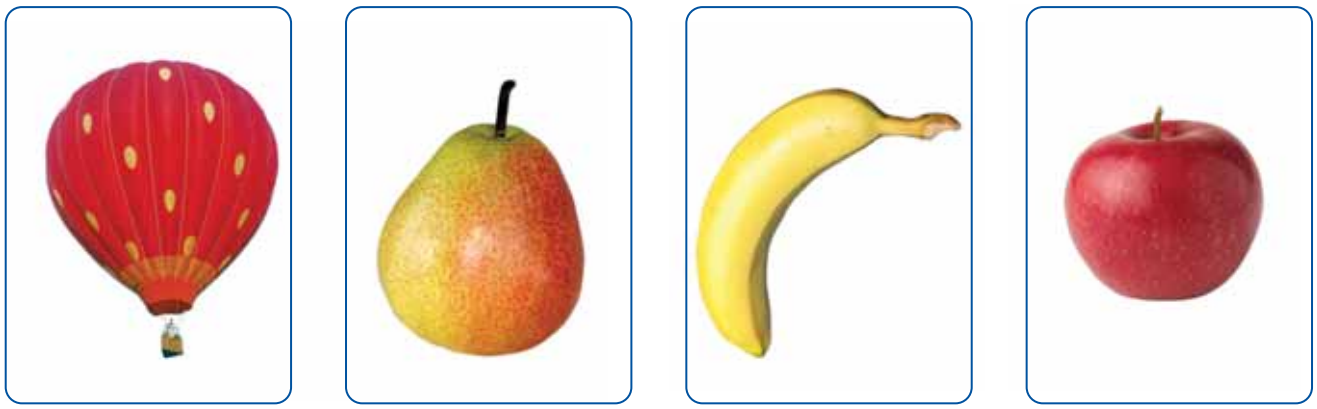

Set kross á tað skapið, sum er øðrvísi.

3

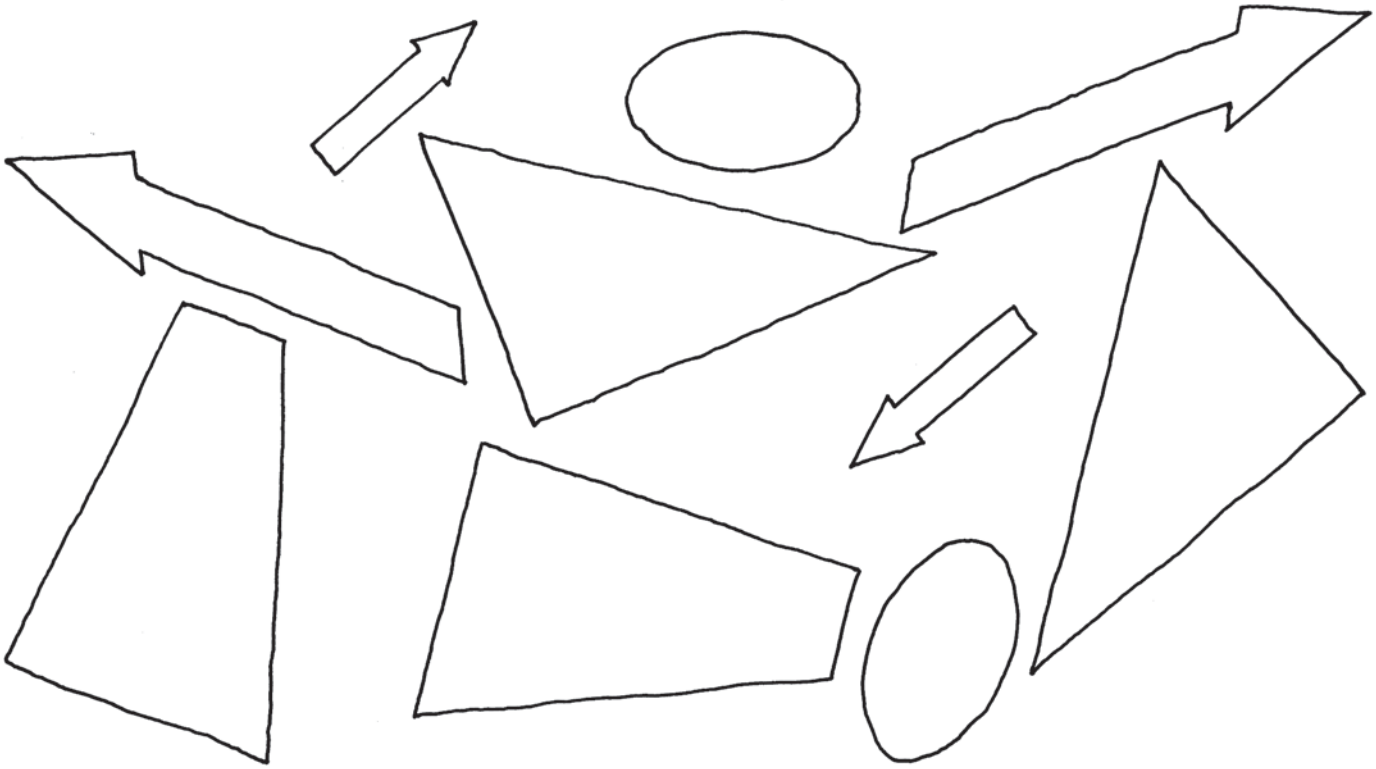

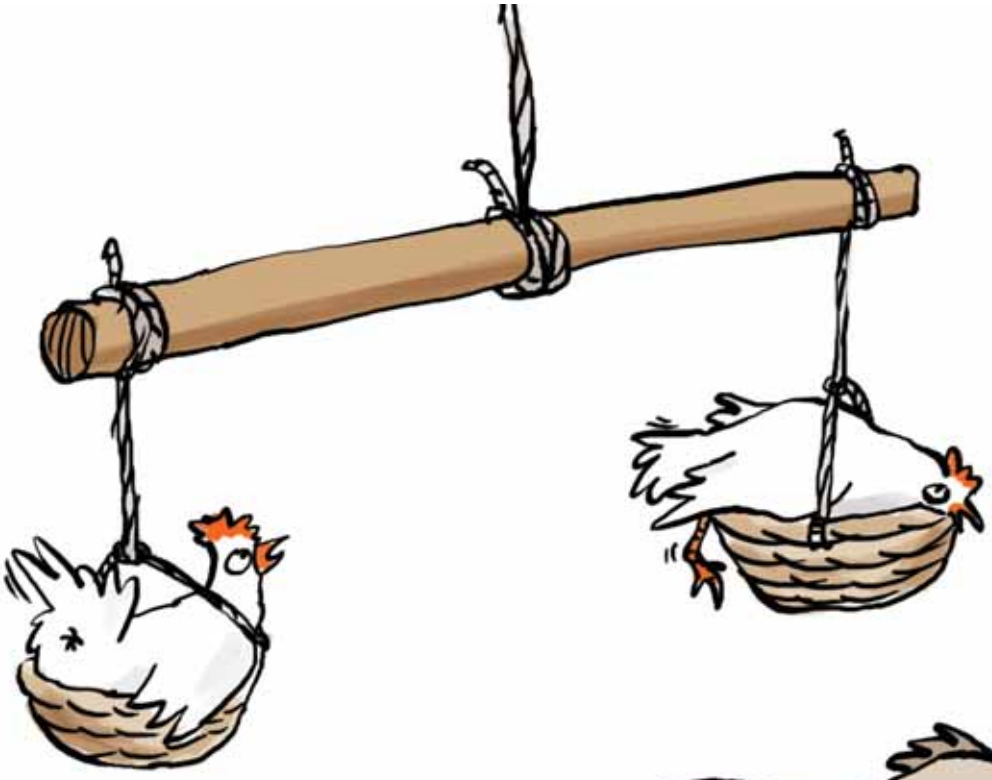

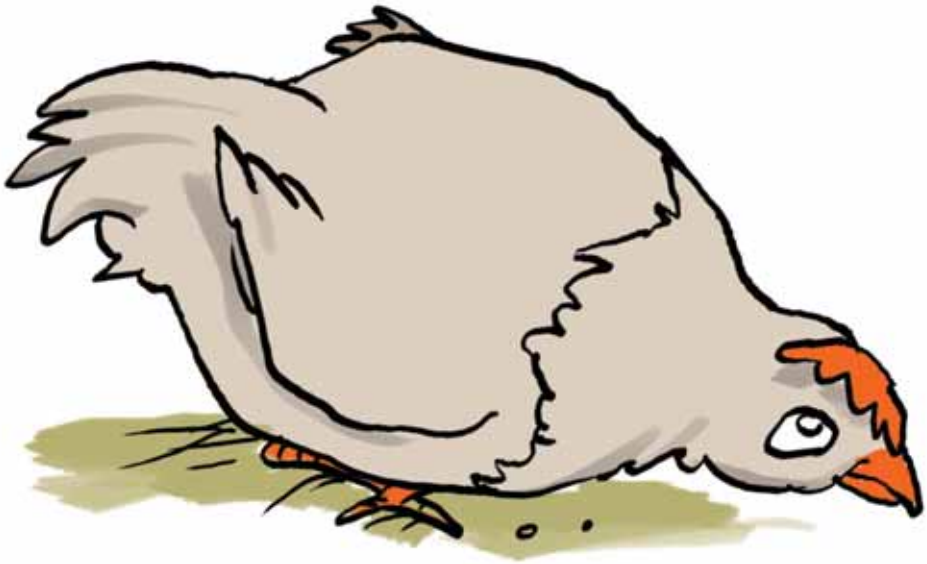

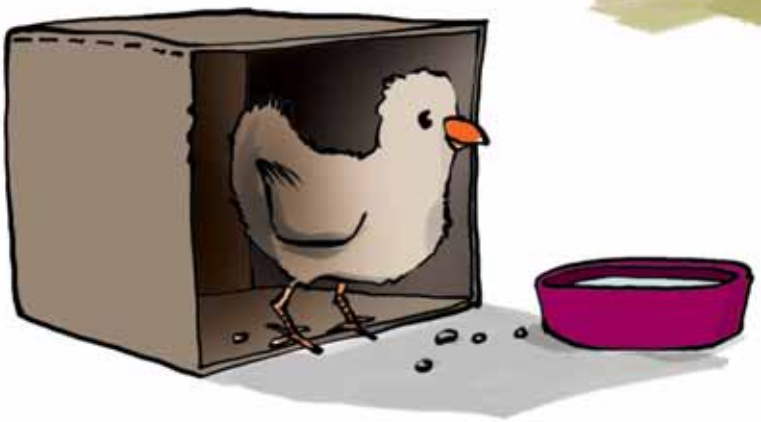

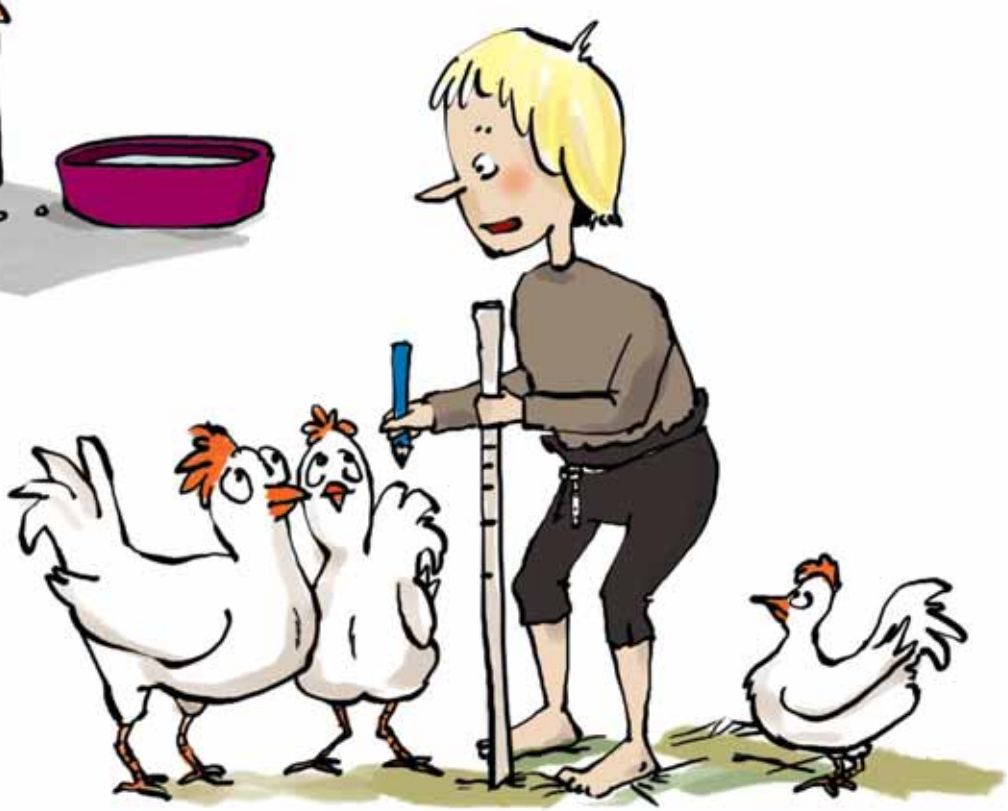

Lita somu skap við sama liti.

1

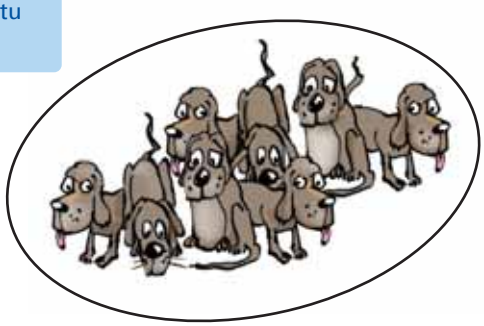

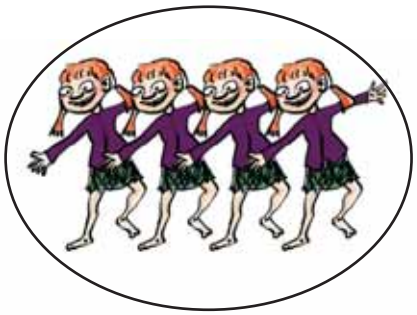

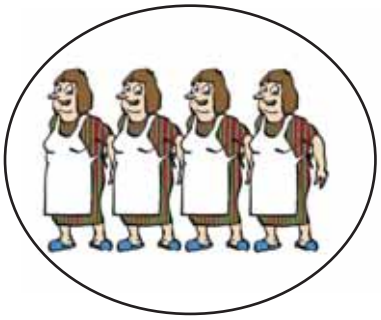

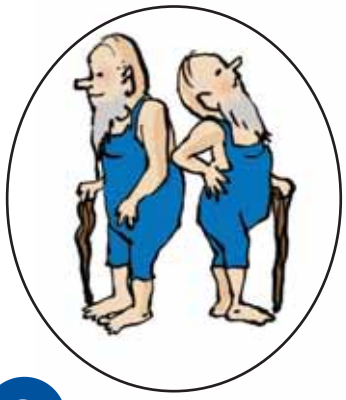

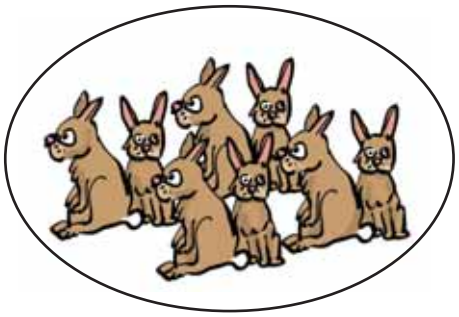

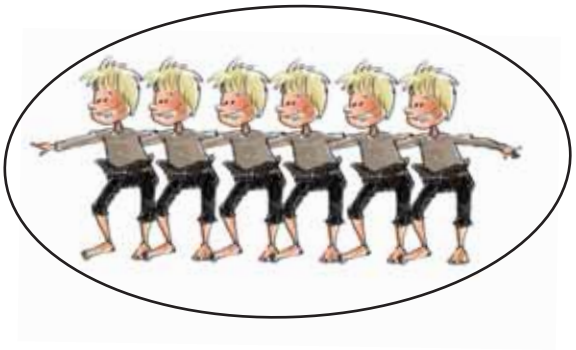

Tekna strikur til tey røttu tølini.

0	1	2	3	4	5	6	7	8	9	10

2

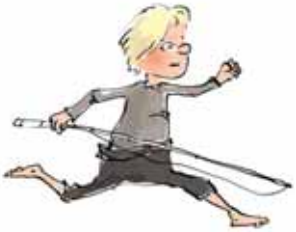

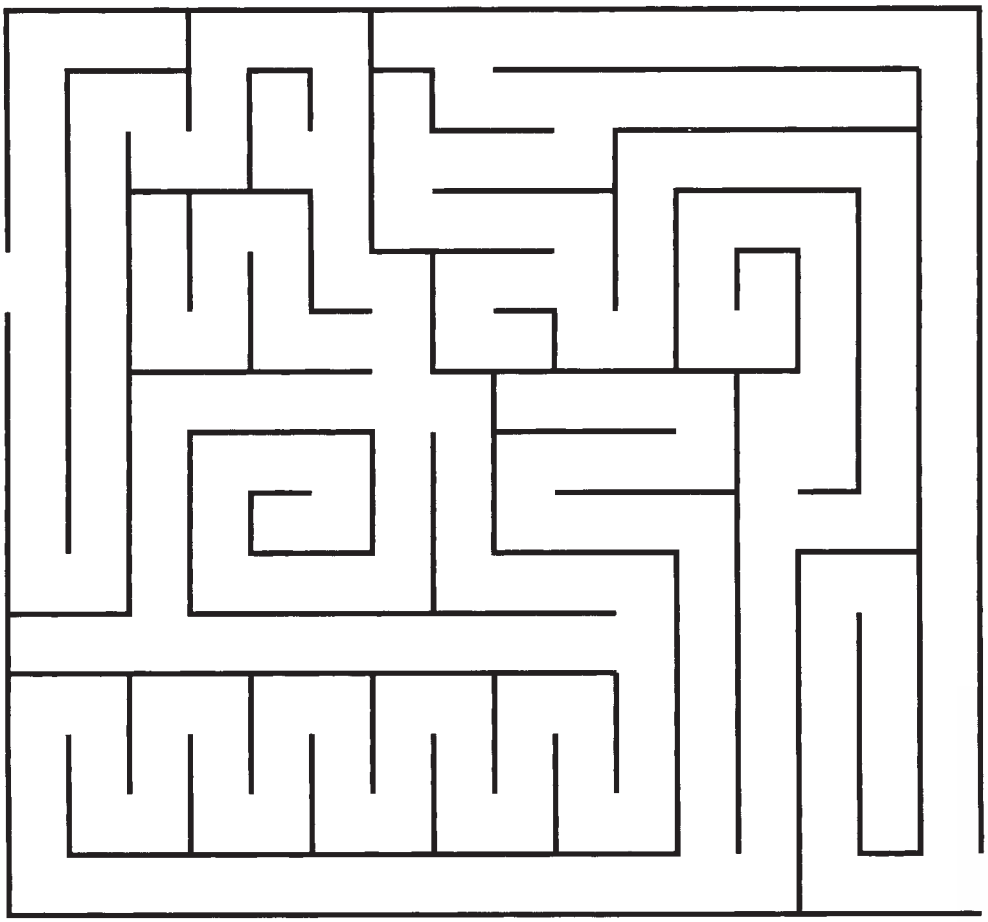

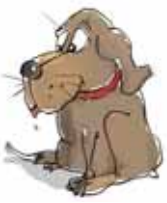

Hjálp Flóvini at finna Snar.

1

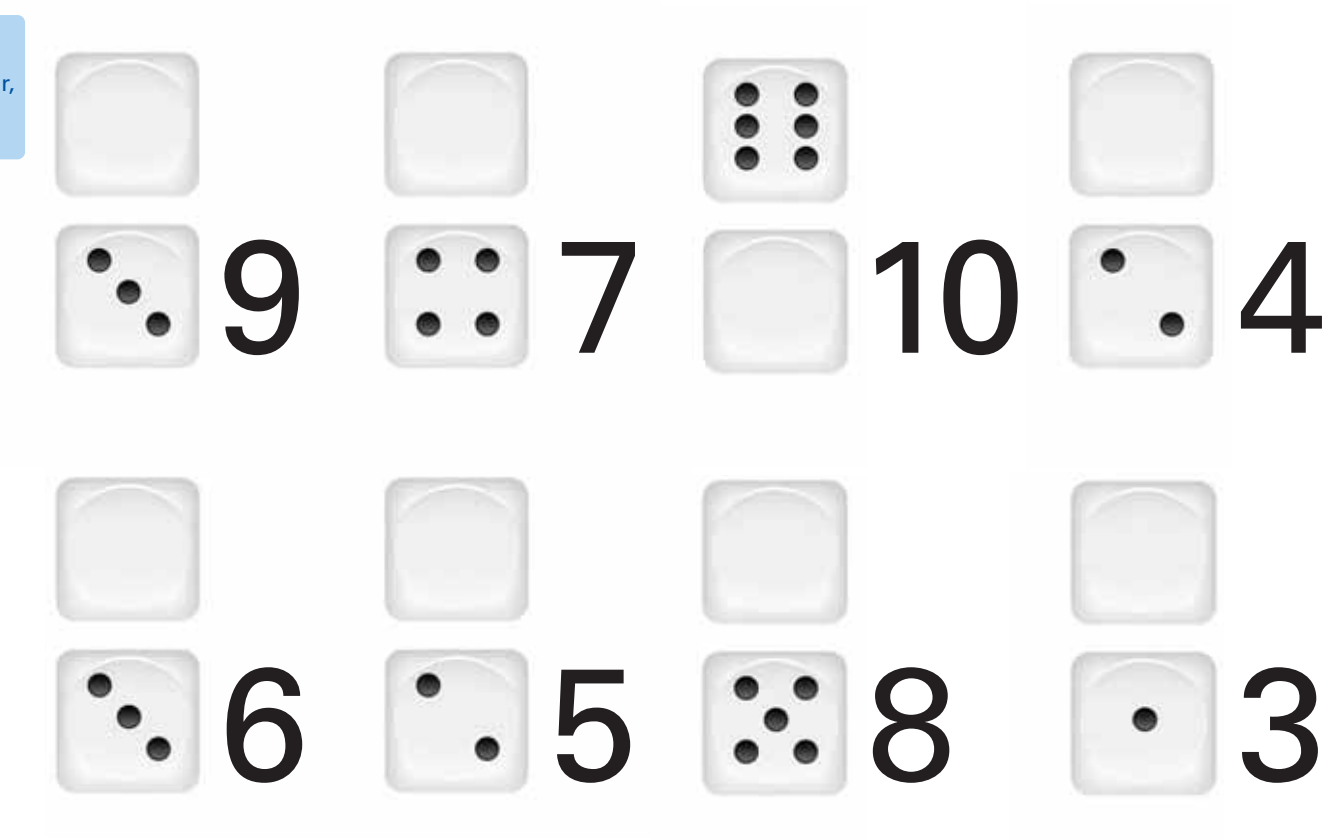

Tekna prikkar, so talið er rætt.

2

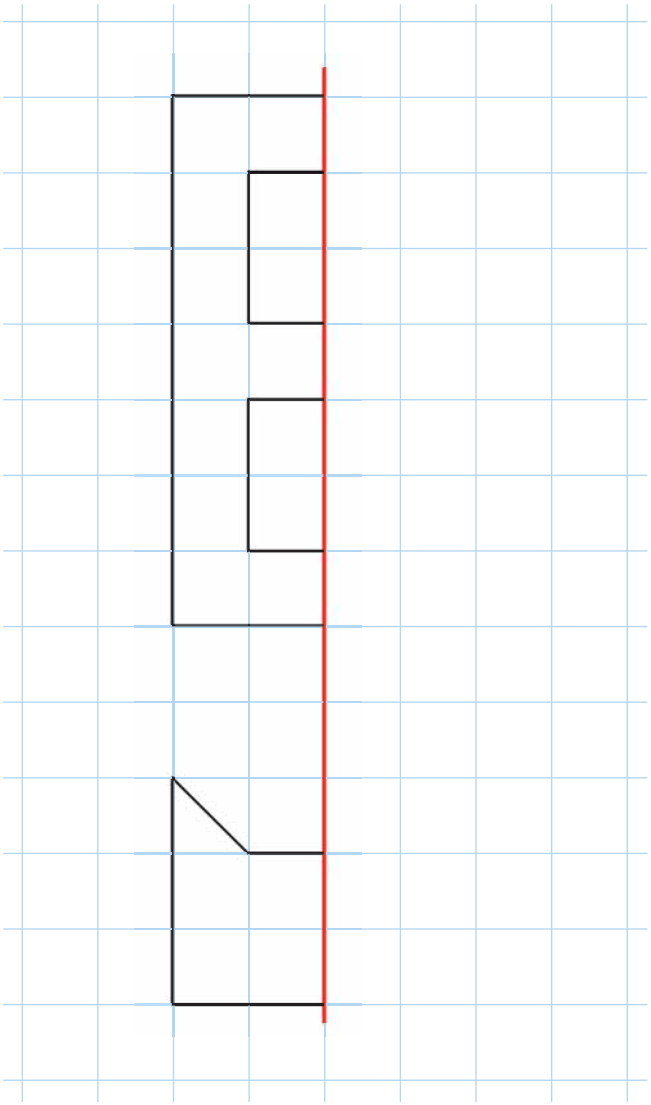

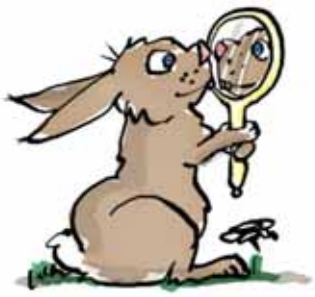

Set speglið á linjuna. Tekna so spegils-myndina hinumegin linjuna.

1

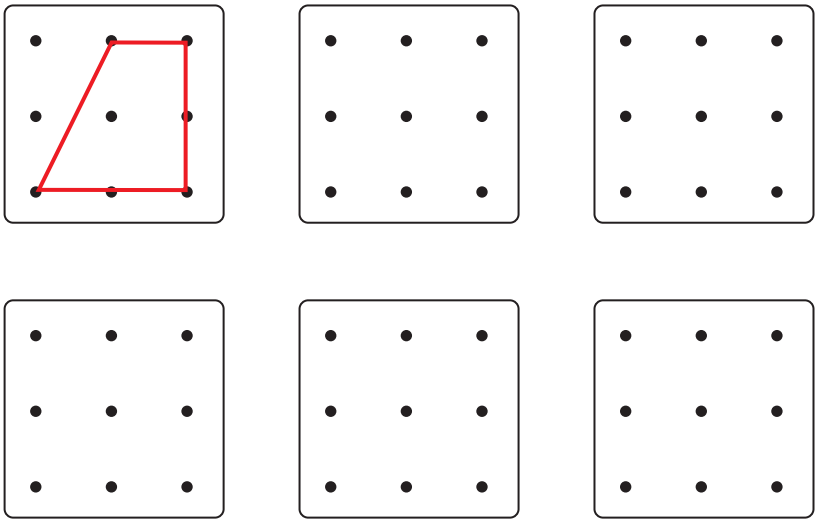

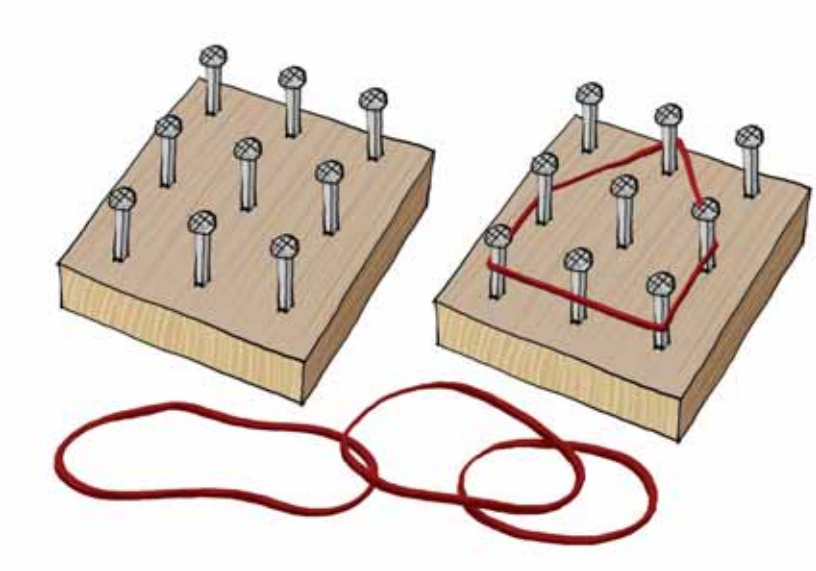

Ger ymiskar fýrkantar á eini seymfjøl - og tekna teir.

2

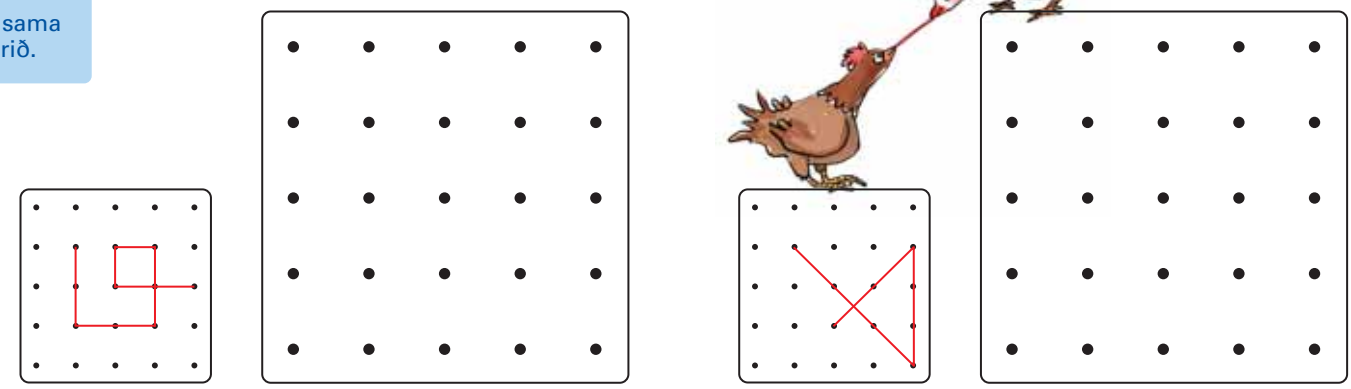

Tekna sama mynstrið.

Tjaldrið

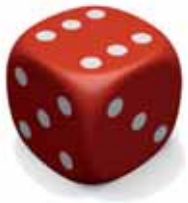

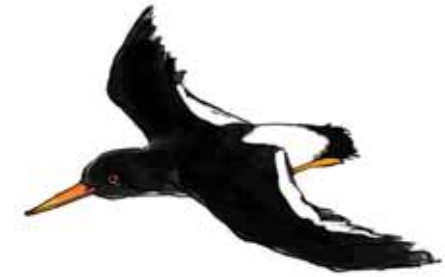

2 leikarar
1 terningur
2 blýantar

1 spæl

A

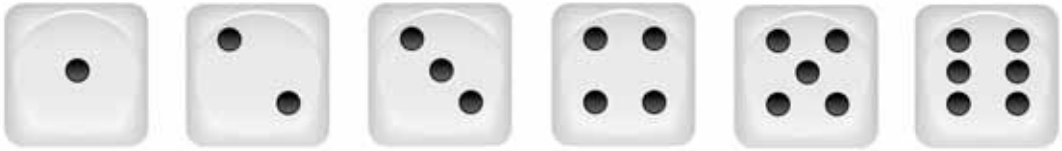

B

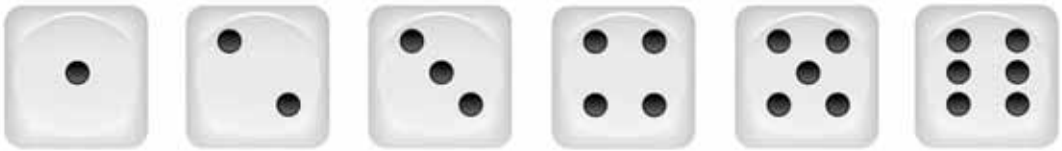

2 spæl

A

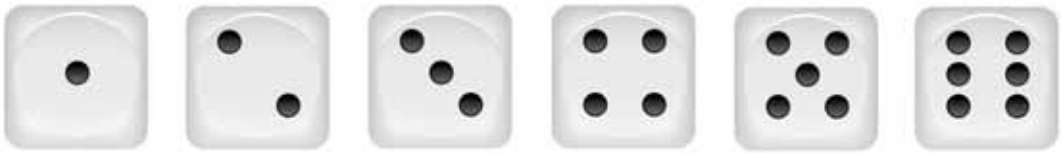

B

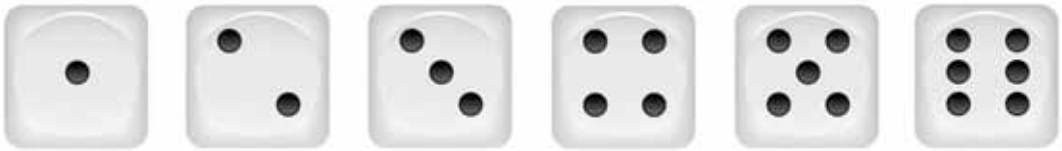

3 spæl

A

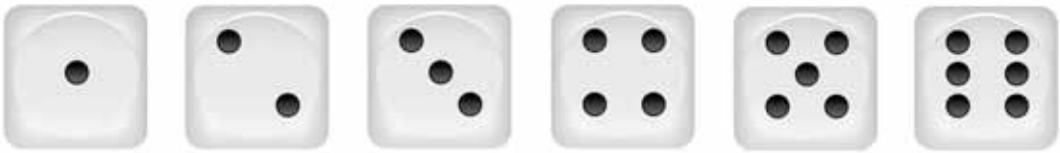

B

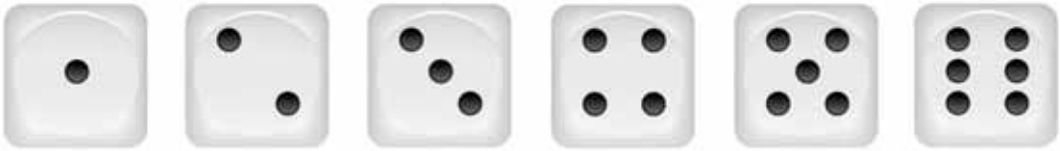

Súlan

2 leikarar
2 terningar
sentiterningar

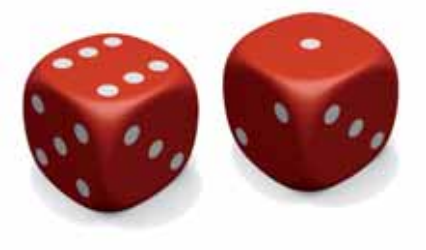

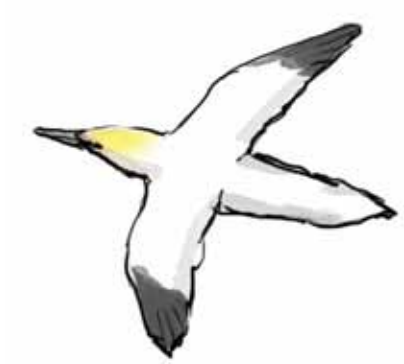

Dømi

A	1	2	**3**	4	**5**	6	7	8	9	10	11	12
B	1	2	3	4	5	6	7	**8**	9	10	11	12

1 spæl

A	1	2	3	4	5	6	7	8	9	10	11	12
B	1	2	3	4	5	6	7	8	9	10	11	12

2 spæl

A	1	2	3	4	5	6	7	8	9	10	11	12
B	1	2	3	4	5	6	7	8	9	10	11	12

3 spæl

A	1	2	3	4	5	6	7	8	9	10	11	12
B	1	2	3	4	5	6	7	8	9	10	11	12

1 Hygg, hvussu nógv eygu terningarnir vísa, og skriva roknistykkið.

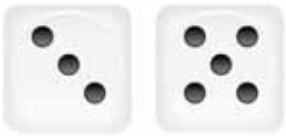

3 + 5 = ___

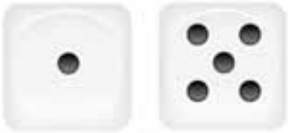

___ + ___ = ___

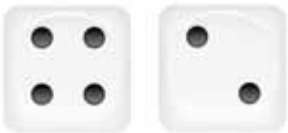

___ + ___ = ___

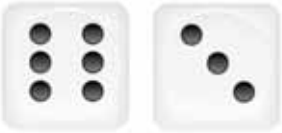

___ + ___ = ___

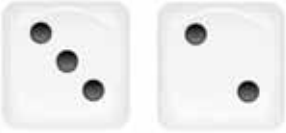

___ + ___ = ___

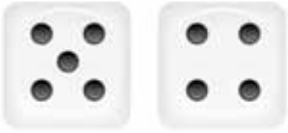

___ + ___ = ___

2

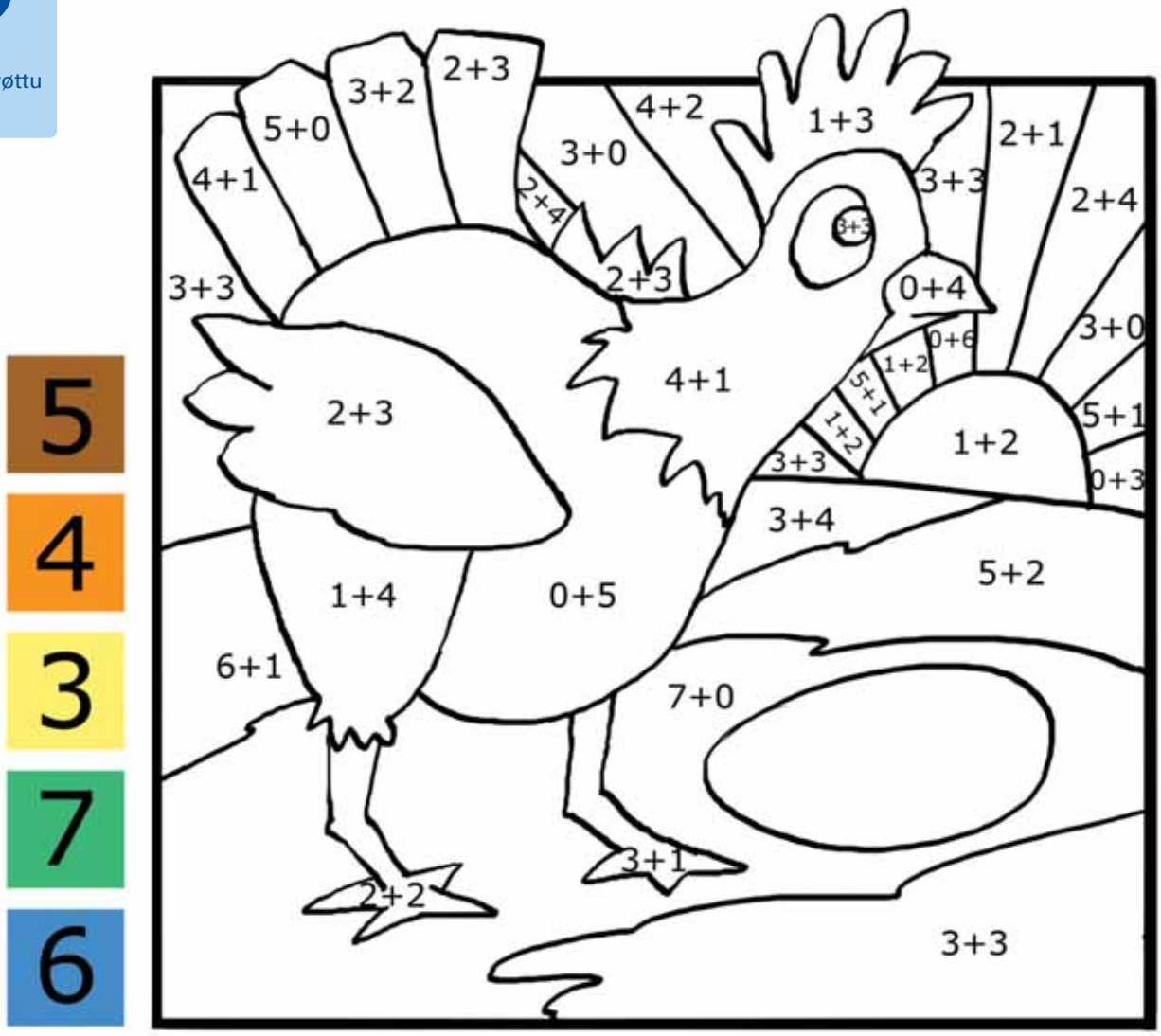

Lita við teimum røttu litunum.

1

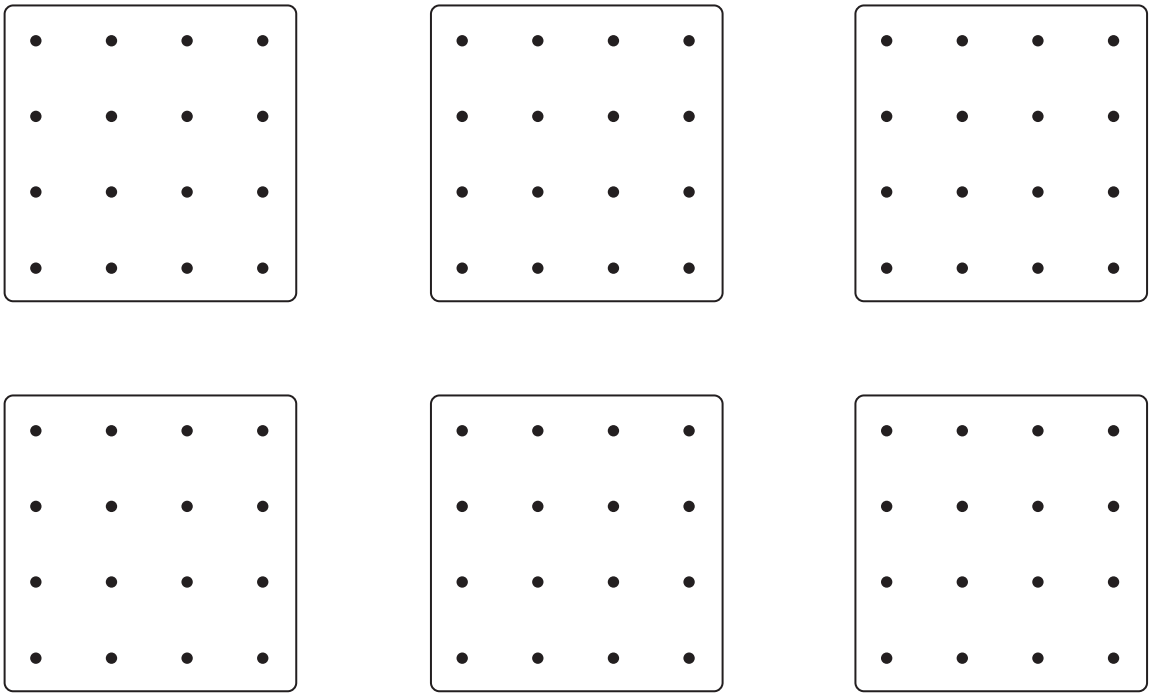

Ger ymisk kvadrat á eini seymfjøl – og tekna tey.

2

Bygg hesi skapini og tel, hvussu nógvar senti-terningar tú brúkar til hvørt skapið.

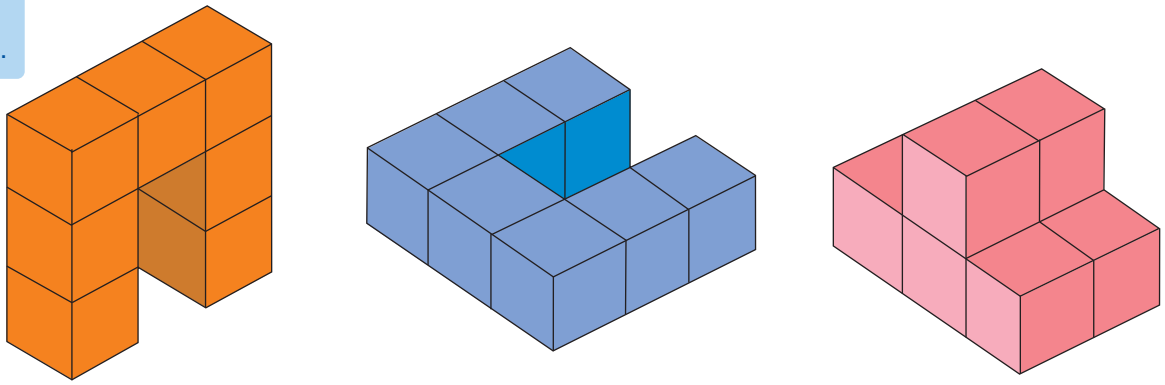

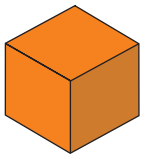

_____

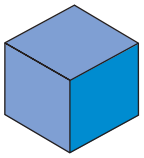

_____

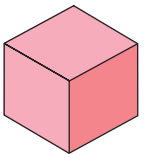

_____

3

Hygg, hvussu nógv eygu terningarnir vísa, og skriva roknistykkið.

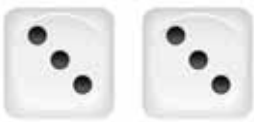

___ + ___ = ___

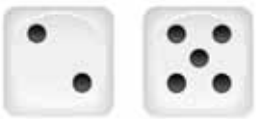

___ + ___ = ___

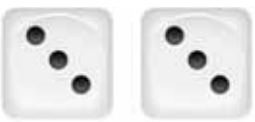

___ + ___ = ___

1

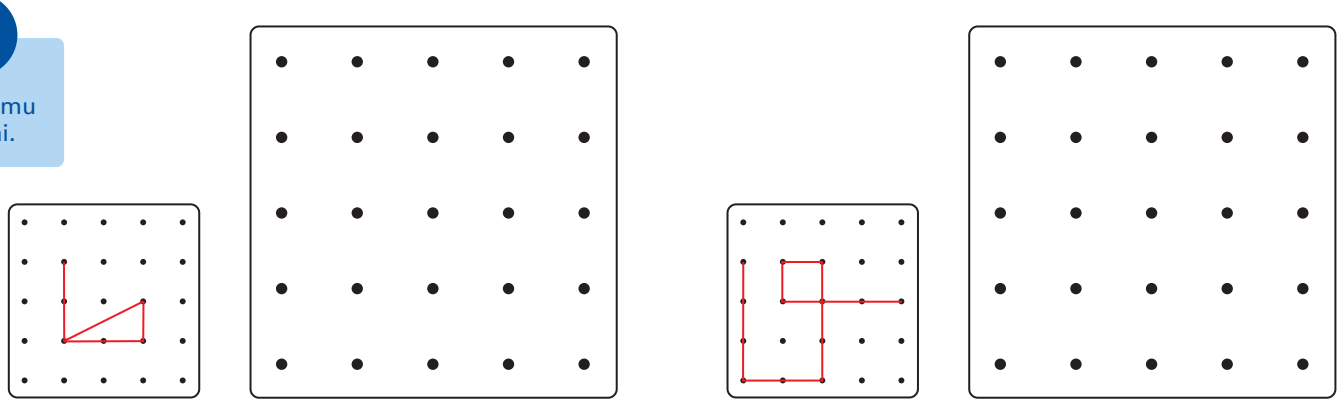

Tekna somu mynstrini.

2

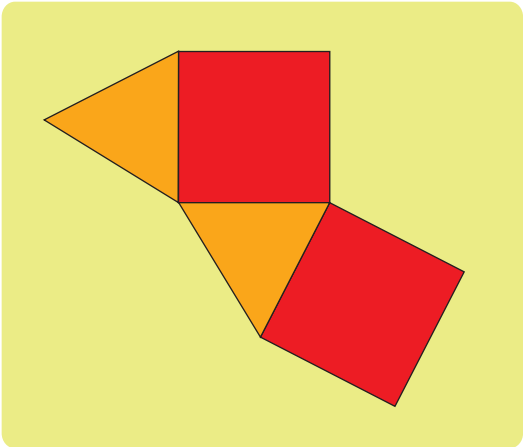

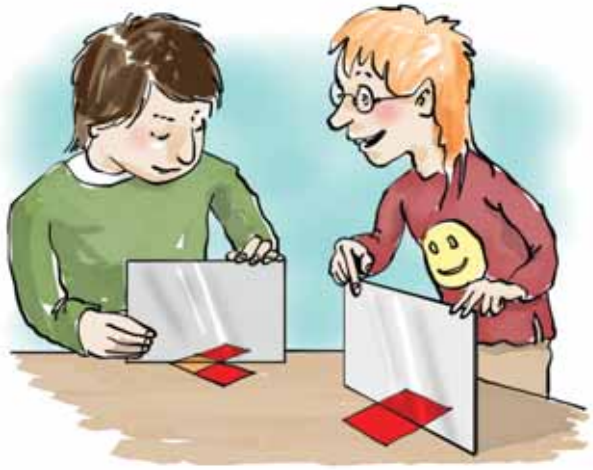

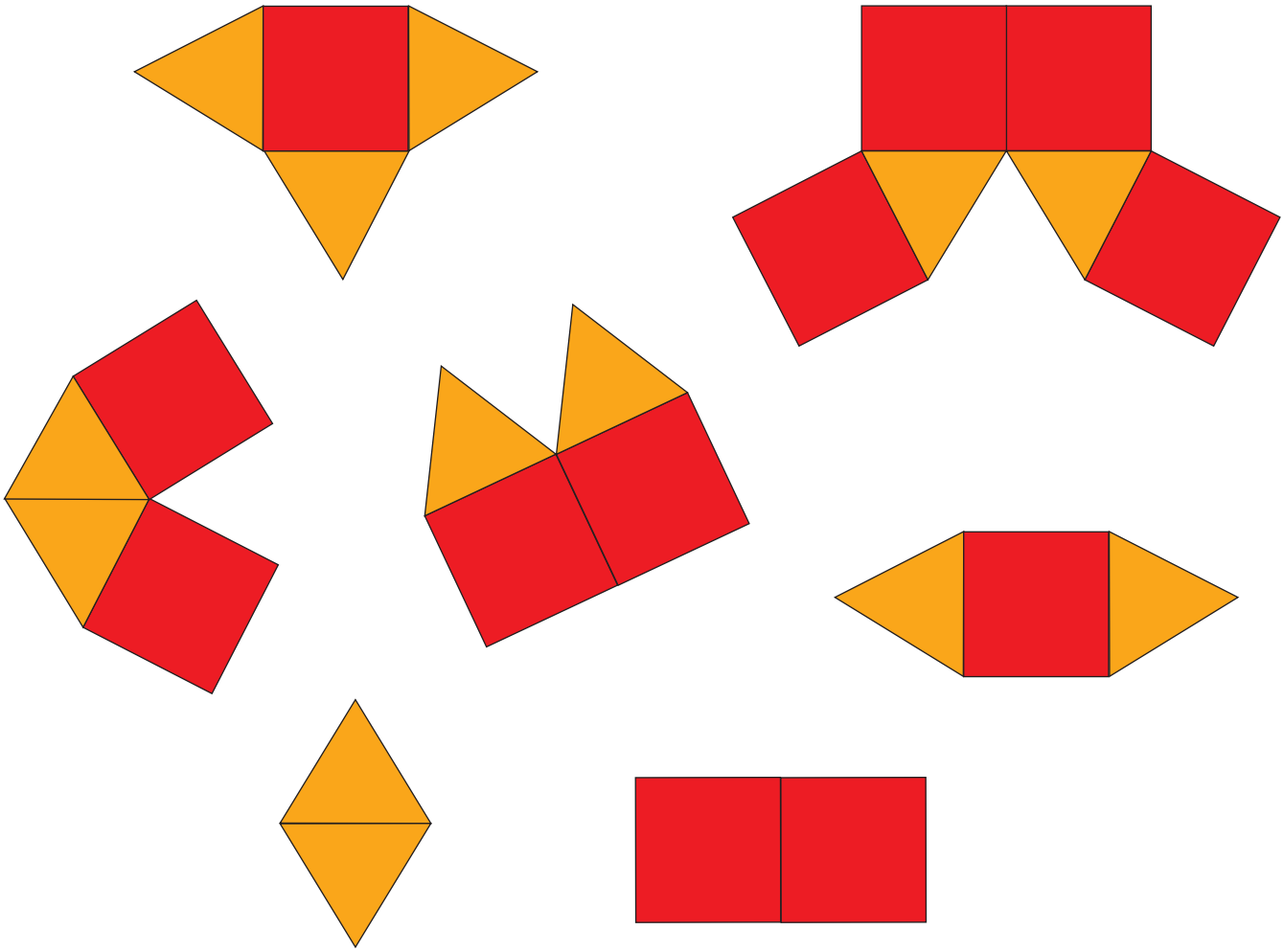

Set speglið á skapið. Hvørjar tekningar niðanfyri ber til at síggja. Set ring um tær tekningar, sum ikki bera til.

1

Hvussu kunnu vit býta blómurnar?

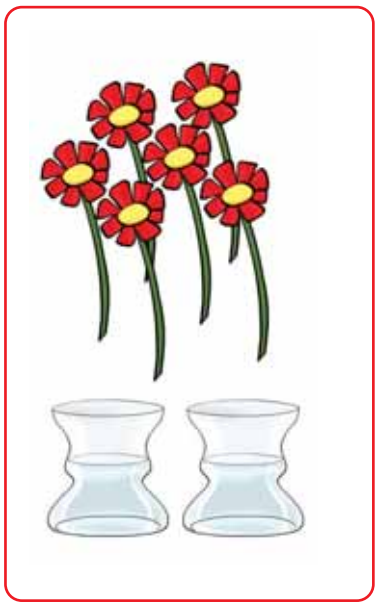

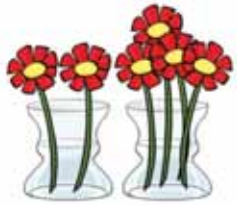

2 + 4 = 6

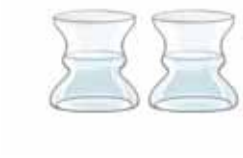

___ + ___ = 6

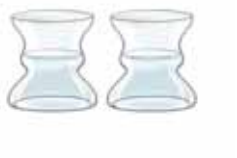

___ + ___ = 6

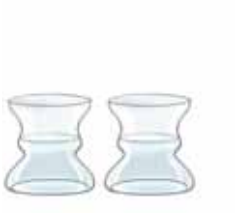

___ + ___ = 6

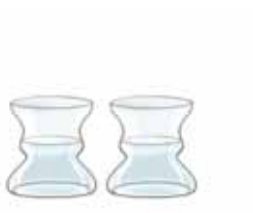

___ + ___ = 6

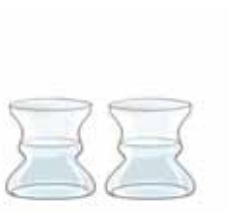

___ + ___ = 6

2

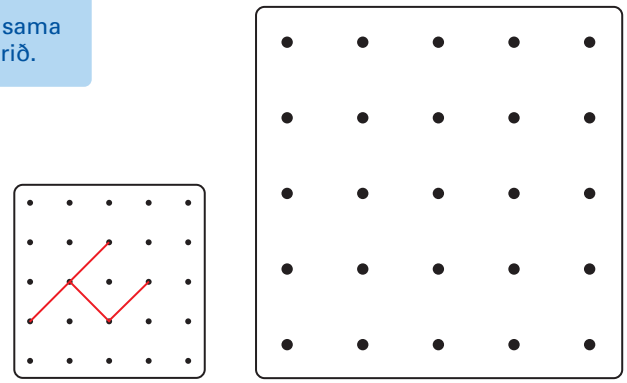

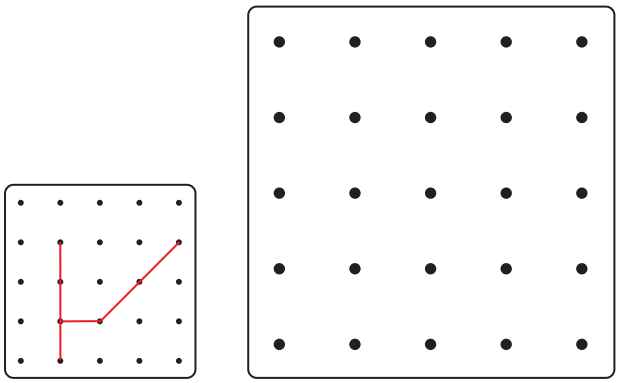

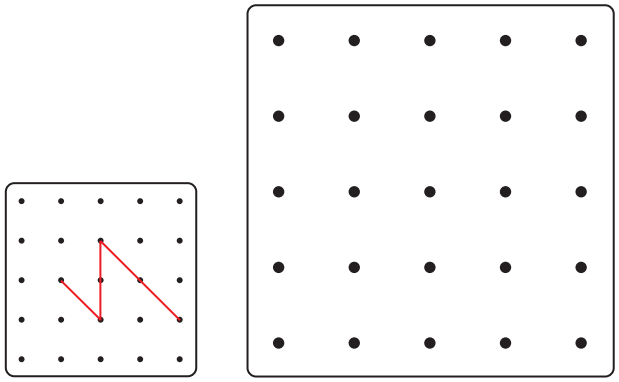

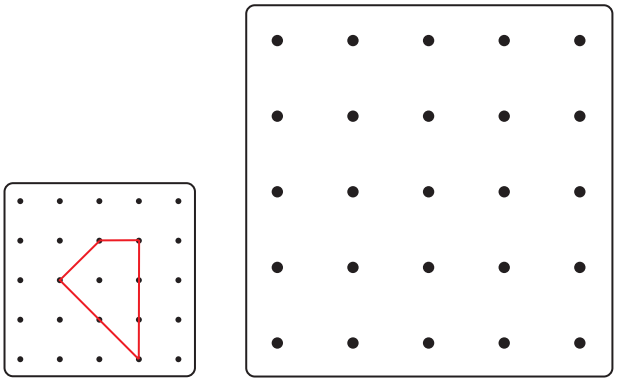

Tekna sama mynstrið.

1

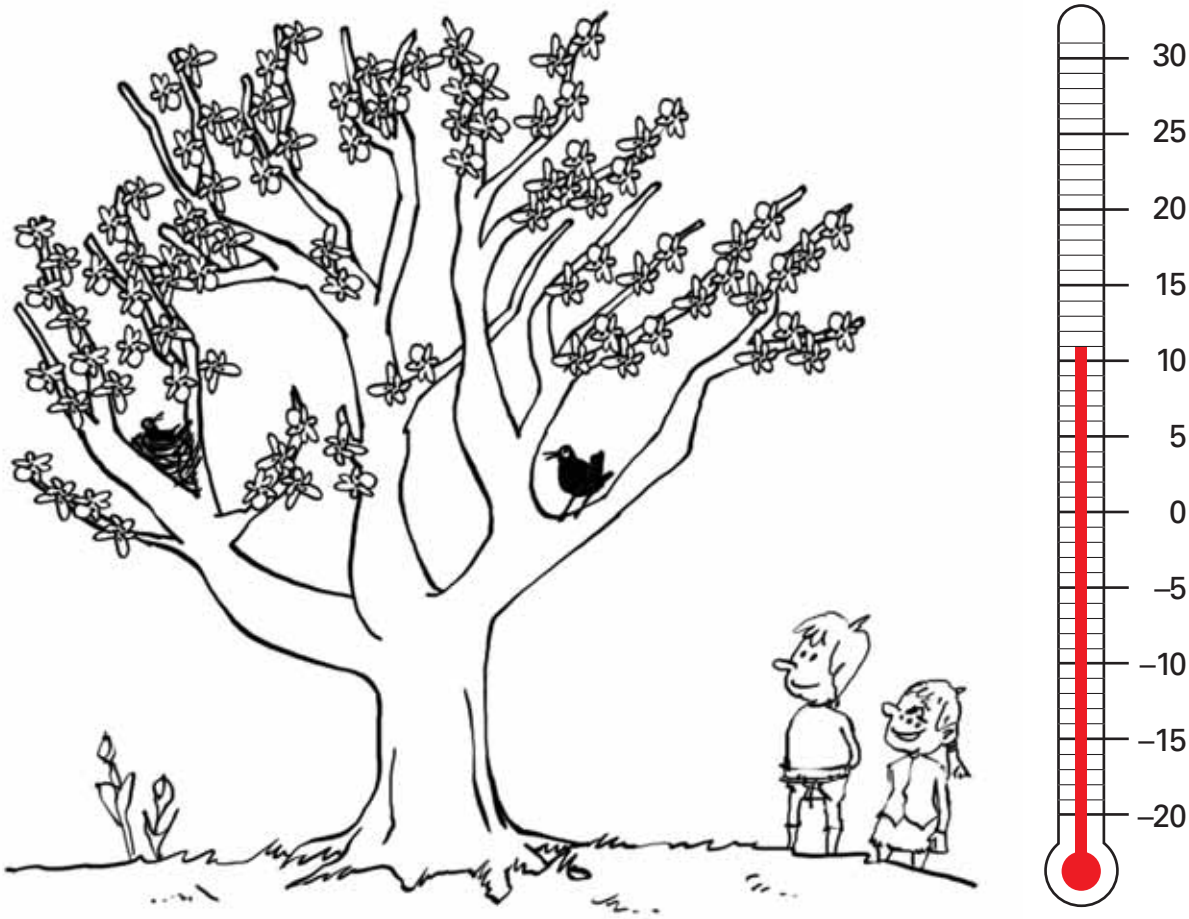

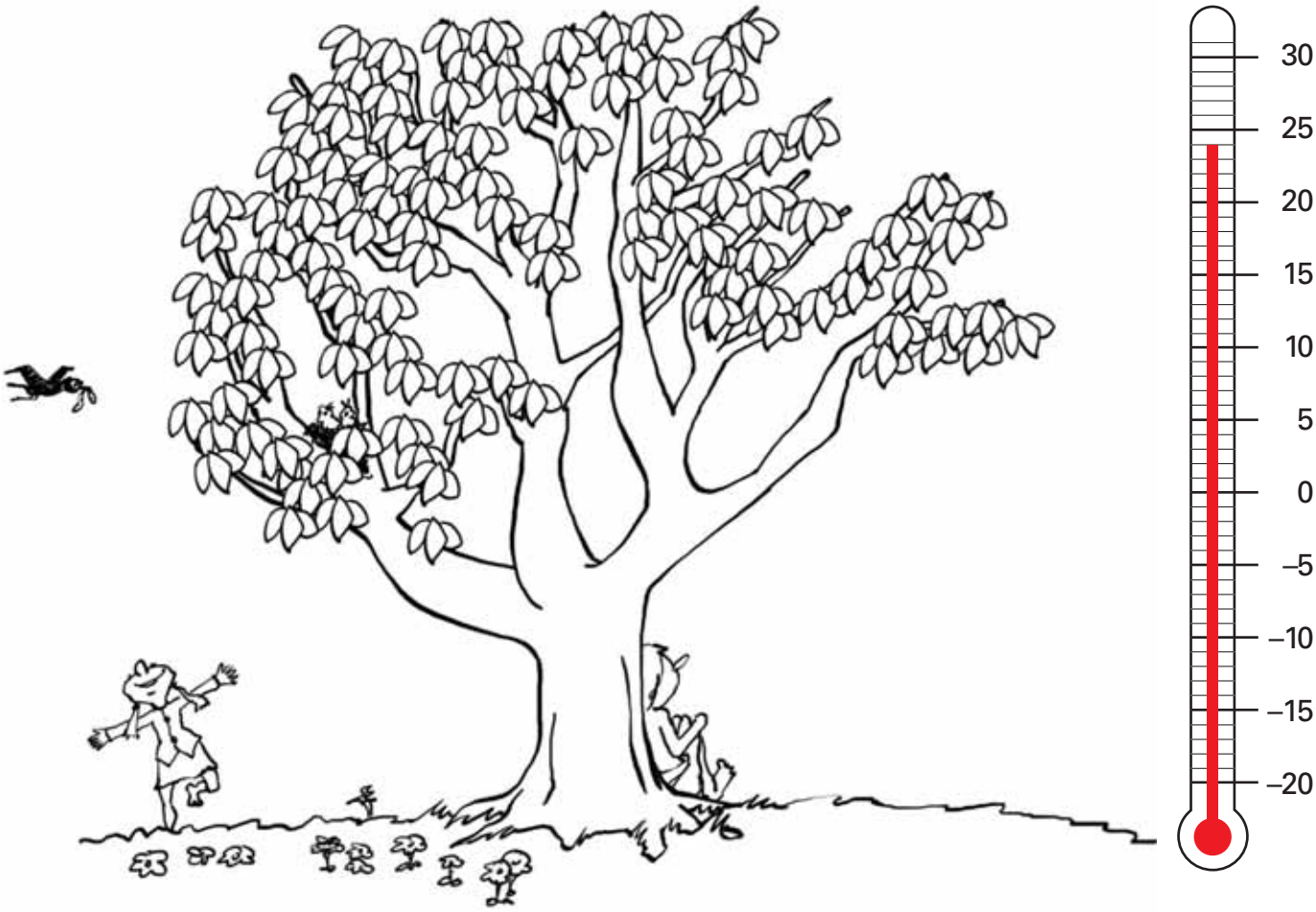

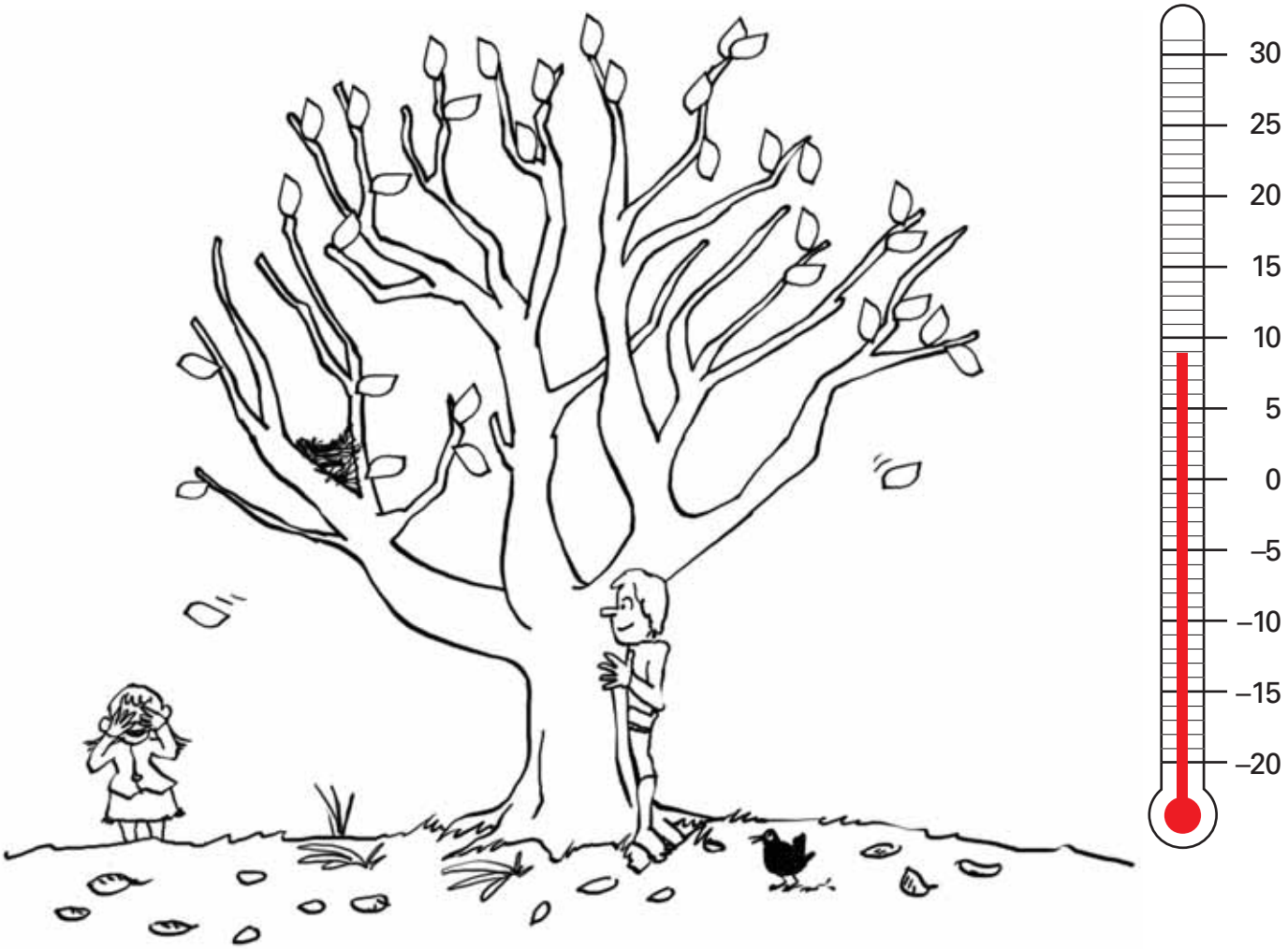

Hvørjar árstíðir vísa tekningarnar? Lita tekningarnar við litum, sum hóska til árstíðirnar.

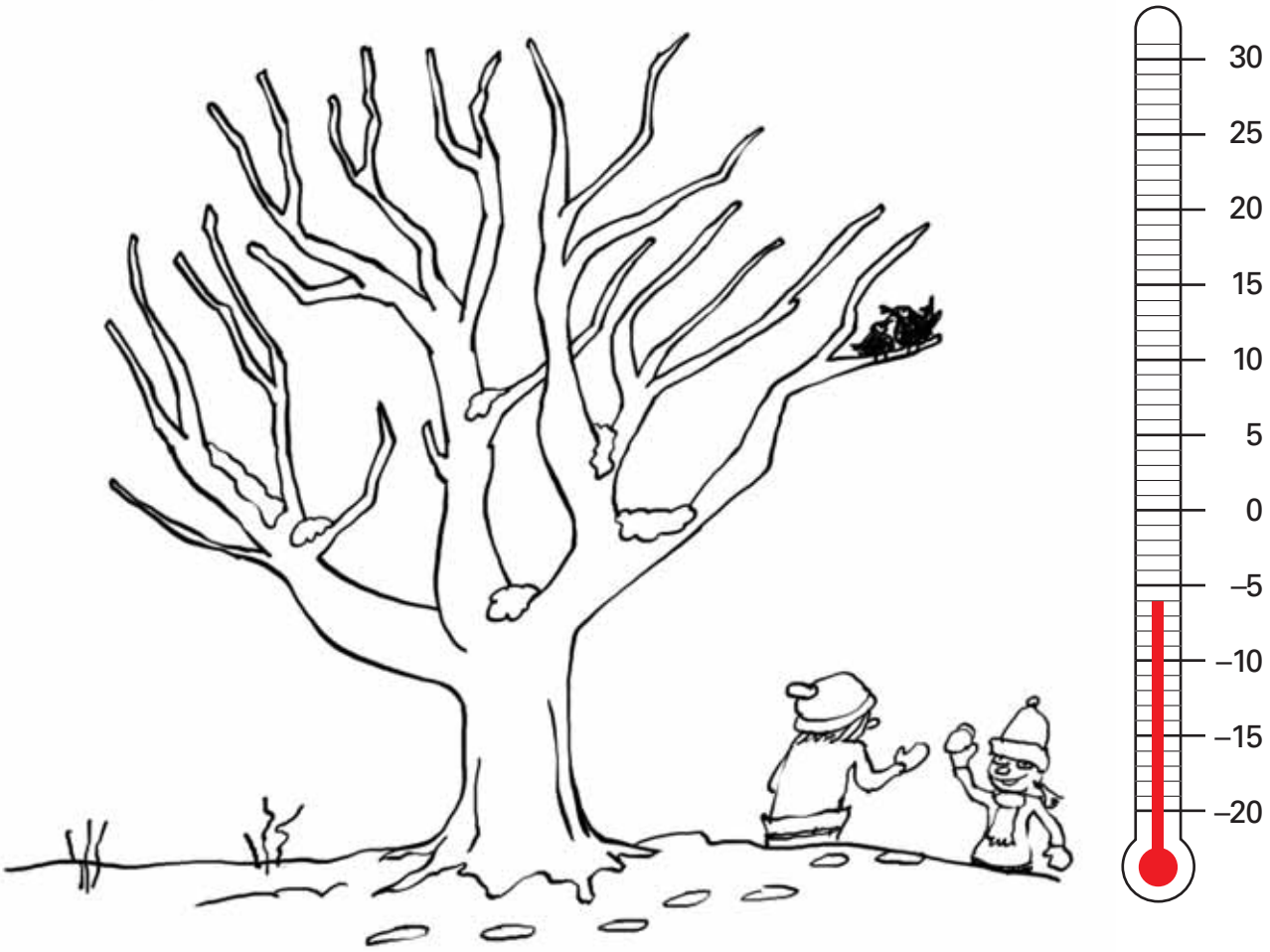

30
25
20
15
10
5
0
–5
–10
–15
–20

30
25
20
15
10
5
0
–5
–10
–15
–20

1

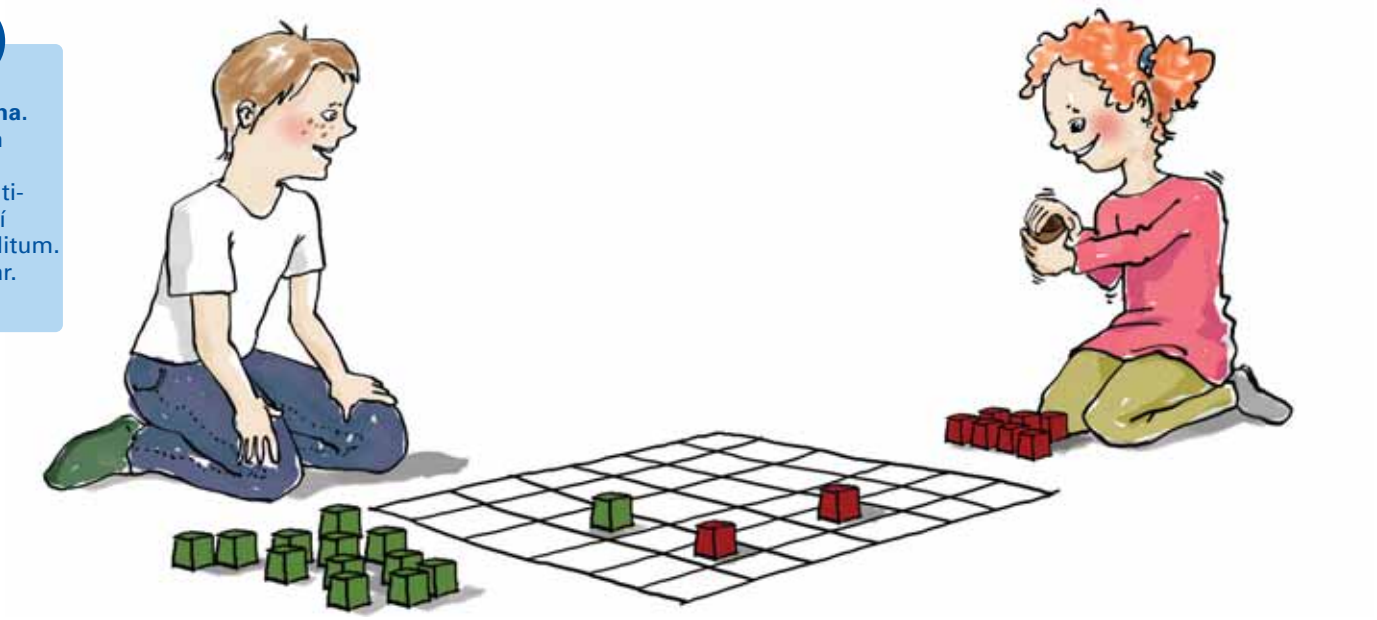

Fyll plátuna.
Tvey børn spæla.
2 x 25 senti-terningar í tveimum litum.
2 terningar.

2	3	4	5	6	7
3	4	5	6	7	8
4	5	6	7	8	9
5	6	7	8	9	10
6	7	8	9	10	11
7	8	9	10	11	12